Müziğin ABC'si

MÜZİK SERÜVENİ®

1. Bölüm

Yayın ve Dağıtım

Porte Müzik Eğitim Malzemeleri Pazarlama Limited Şirketi
Şeyhli Mah. Vadi Sk. No:6A İç Kapı No: 28 Pendik / İSTANBUL

Sipariş No: PMEM8300

ISBN No: 978-605-5992-42-2

Bu kitap Porte Müzik Eğitim Malzemeleri Pazarlama Limited Şirketi tarafından
2025 yılında Türkiye'de bastırılmıştır.

Ultra Grafik Matbaa
Cumhuriyet Mah. Volkan 1 Sok. No:1/C Bağımsız Bölüm 2/3 Büyükçekmece / İstanbul
Tel: 0212 629 34 34 / info@ultramatbaa.com / Sertifika No: 48464

Porte Müzik bu kitabın Türkiye'de tek yetkili yayıncı ve dağıtımcısıdır.
Bu kitabın tamamının veya herhangi bir bölümünün
dijital, fotokopi ve başka yollardan kopyalanması yasaktır.

Yazanlar: Vuslat Çiftdal, Övünç Yaman
Editör: Vuslat Çiftdal, Övünç Yaman, Hümeyra Koçak
Grafik-Tasarım: Serkan Ulukut
İllüstratör: Sedef Kermen

İletişim

Tel: (216) 445 24 70-71
Faks: (216) 445 24 72
E-mail:portemem@portemem.com.tr
Web: www.portemem.com.tr

Öğretmen ve Ailelere Notlar

Müzik Serüveni Serisi'nin Müziğin ABC'si adlı bu kitabı çocuklara müziğin temelini oluşturan nota değerleri, notalar, porte, ölçü, ölçü çizgisi, ölçü sayısı ve anahtar kavramlarını boyamalar, çıkartmalar ve birbirinden zevkli oyunlarla öğrenci katılımını teşvik ederek eğlenceli bir şekilde anlatmaktadır. Bu sayede öğrenci, uygulamalı eğitimle temel müzik bilgilerini kolaylıkla öğrenecektir.

Vuslat Çiftdal Övünç Yaman

Özgeçmiş

Vuslat Çiftdal

1993 yılında İstanbul Teknik Üniversitesi Türk Musikisi Devlet Konservatuvarı'nın Temel Bilimler Bölümü'nden mezun olduktan sonra Sosyal Bilimler Enstitüsü'nde Yüksek Lisans eğitimini 1996 yılında tamamlamıştır. Keman, piyano ve mandolin çalmaktadır.

Ayangil Türk Müziği Orkestra ve Korosu'nun, konser ve stüdyo çalışmalarında keman çalarak hizmet vermiştir. TRT İstanbul Radyosu'nda uzun seneler akitli keman sanatçısı olarak çalışmıştır. 2004 yılından beri Kopuz Oda Orkestrası'nda keman sanatçısı olarak çalışmalarını sürdürmektedir.

İlköğretim ve okul öncesi müzik eğitimi veren birçok okulda müzik öğretmenliği yapmıştır ve halen aktif olarak eğitmenlik görevini sürdürmektedir. Ayrıca özel keman ve piyano dersleri de vermektedir.

Uzun senelerin bilgi birikimi, Müzik Serüveni adlı serinin yazılmasına büyük katkı sağlamıştır. Yazarlık hayatına bir geçiş olarak kabul edilen bu serinin oluşumunda besteci ve söz yazarı nitelikleri de önem kazanmıştır.

Övünç Yaman

1998 yılında Avustralya'da Edith Cowan Üniversitesi' nin "Jazz Performance" Bölümü'nden mezun olduktan sonra 2000 yılında "Metropolitan College of Perth" Okulu'nun Pazarlama ve Yöneticilik Bölümü'nü tamamlamıştır. Gitar çalmaktadır.

Türkiye'ye dönüşünde elektronik müzik, beste yapımı ve improvizasyon konularında serbest olarak çalışmalar yapmıştır.

2006 yılında Türkiye'de müzik eğitimi veren kurumların ve eğitmenlerin ihtiyaç duydukları eğitim kaynakları eksikliğini fark ederek Portemem adını taşıyan yayınevini kurmuştur. Dünya'da büyük tercih gören birçok kitabın lisansını alarak yayınlamıştır. Halen müzik kültürünün gelişmesi için birbirinden farklı birçok kitap yayınlamaktadır.

Yayıncılık ve çalgı eğitimi konusunda bilgi birikimleri Müzik Serüveni adlı serinin yazılmasına büyük katkı sağlamıştır. Söz ve besteleri de bu kitabın içerik olarak zenginleşmesine yardımcı olmuştur.

İÇİNDEKİLER

Sayfa

Nota Değerleri ( ) 4
Noktalı İkilik ( ) 10
Sus İşaretleri (Es) ( ) 15
Porte ( ) 19
Notalar (Do, Re, Mi) 22
Notalar (Fa, Sol) 26
Notalar (La, Si, Do) 30
Do Majör Gam (Do, Re, Mi, Fa, Sol, La, Si, Do) 32
Nota Saplarının Yönü ( ) 34
Ölçü / Ölçü Çizgisi / Ölçü Sayısı ($\frac{4}{4}$ $\frac{3}{4}$ $\frac{2}{4}$) 38
Röpriz (Tekrar İşareti) ( ) 42
Vuruş Sayıları 43
Test 48

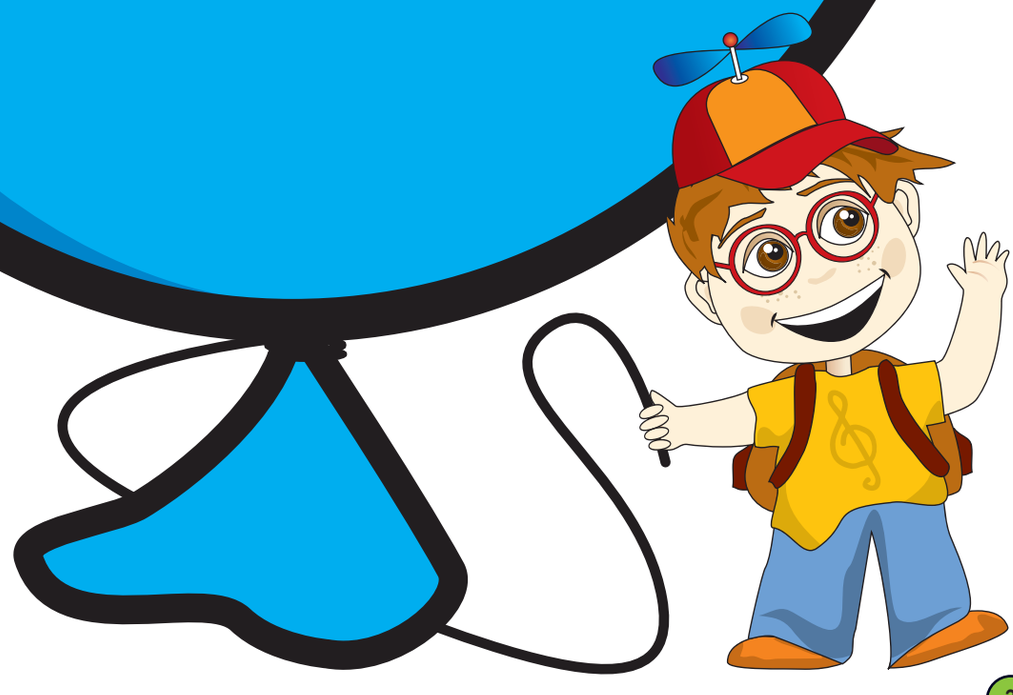

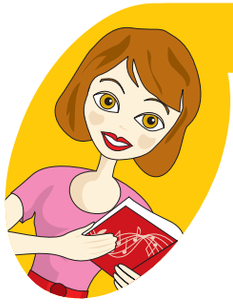

Nota Değerleri

♩	Dörtlük nota	1 vuruş
𝅗𝅥	İkilik nota	2 vuruş
𝅝	Birlik nota	4 vuruş

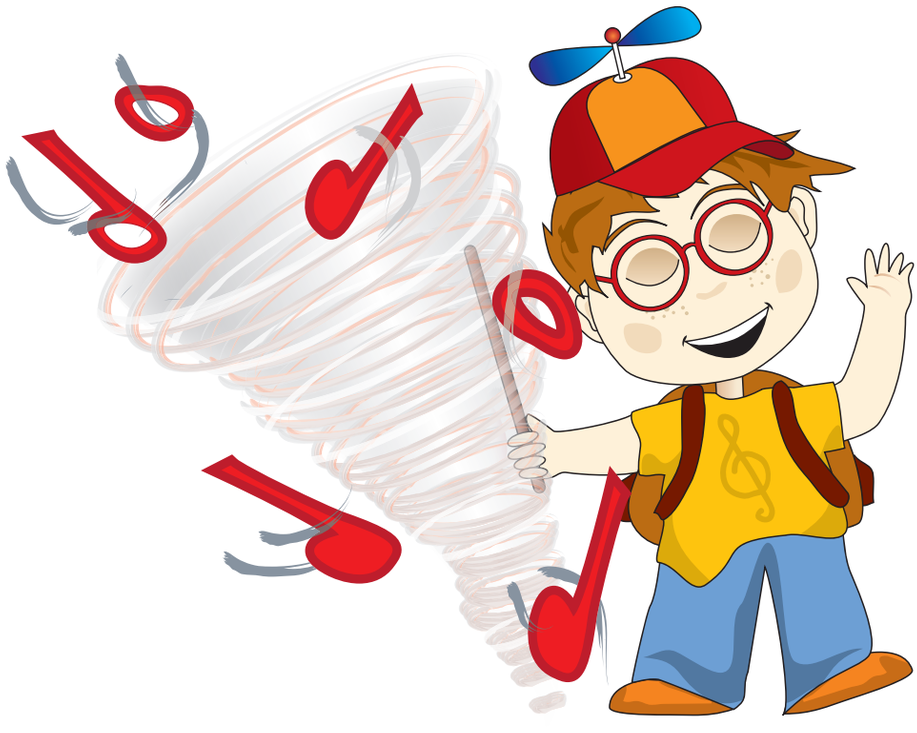

Aşağıdaki notaların altına nota değerini yazın.

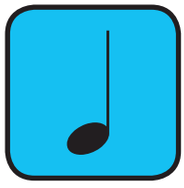

1

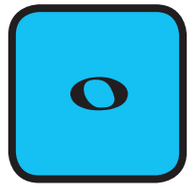

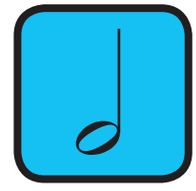

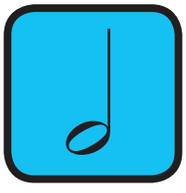

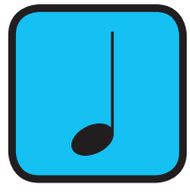

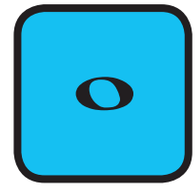

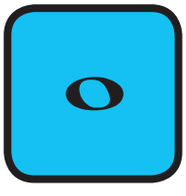

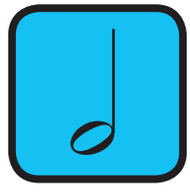

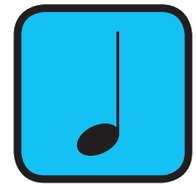

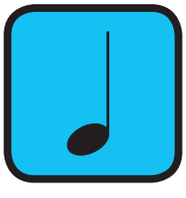

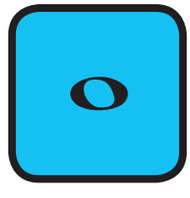

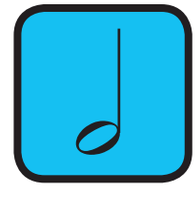

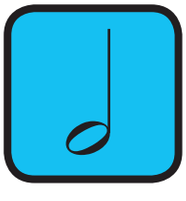

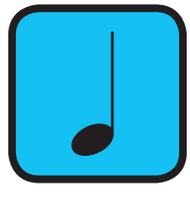

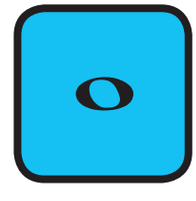

Her birinden kaç tane görüyorsunuz?

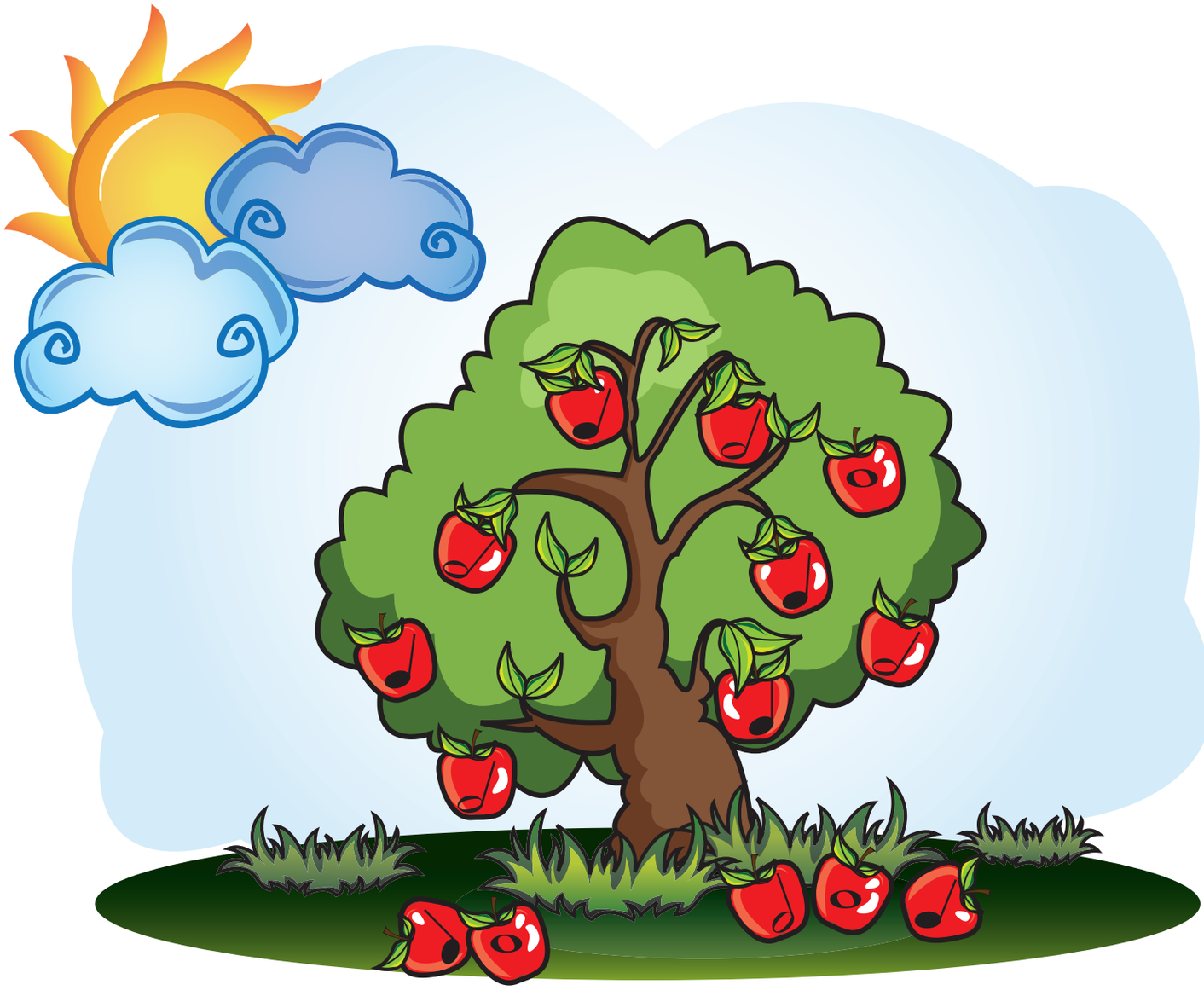

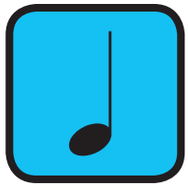

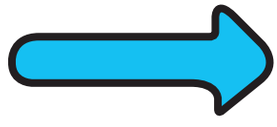

_____

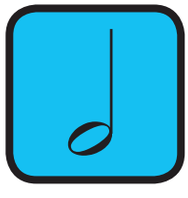

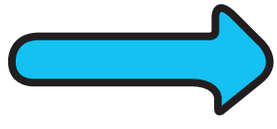

_____

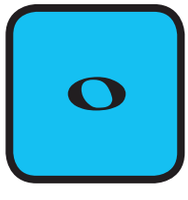

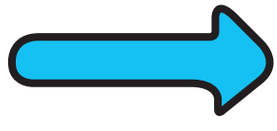

_____

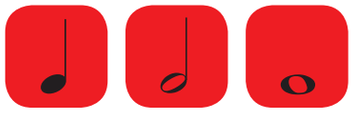

Nota değerleriyle eşleşen notaların çıkartmalarını kutulara yapıştırın.

İkilik nota 2 vuruş	
Dörtlük nota 1 vuruş	
Birlik nota 4 vuruş	
İkilik nota 2 vuruş	
Dörtlük nota 1 vuruş	
Birlik nota 4 vuruş	
İkilik nota 2 vuruş	
Dörtlük nota 1 vuruş	

Nota değerine göre topları istediğiniz renge boyayın.

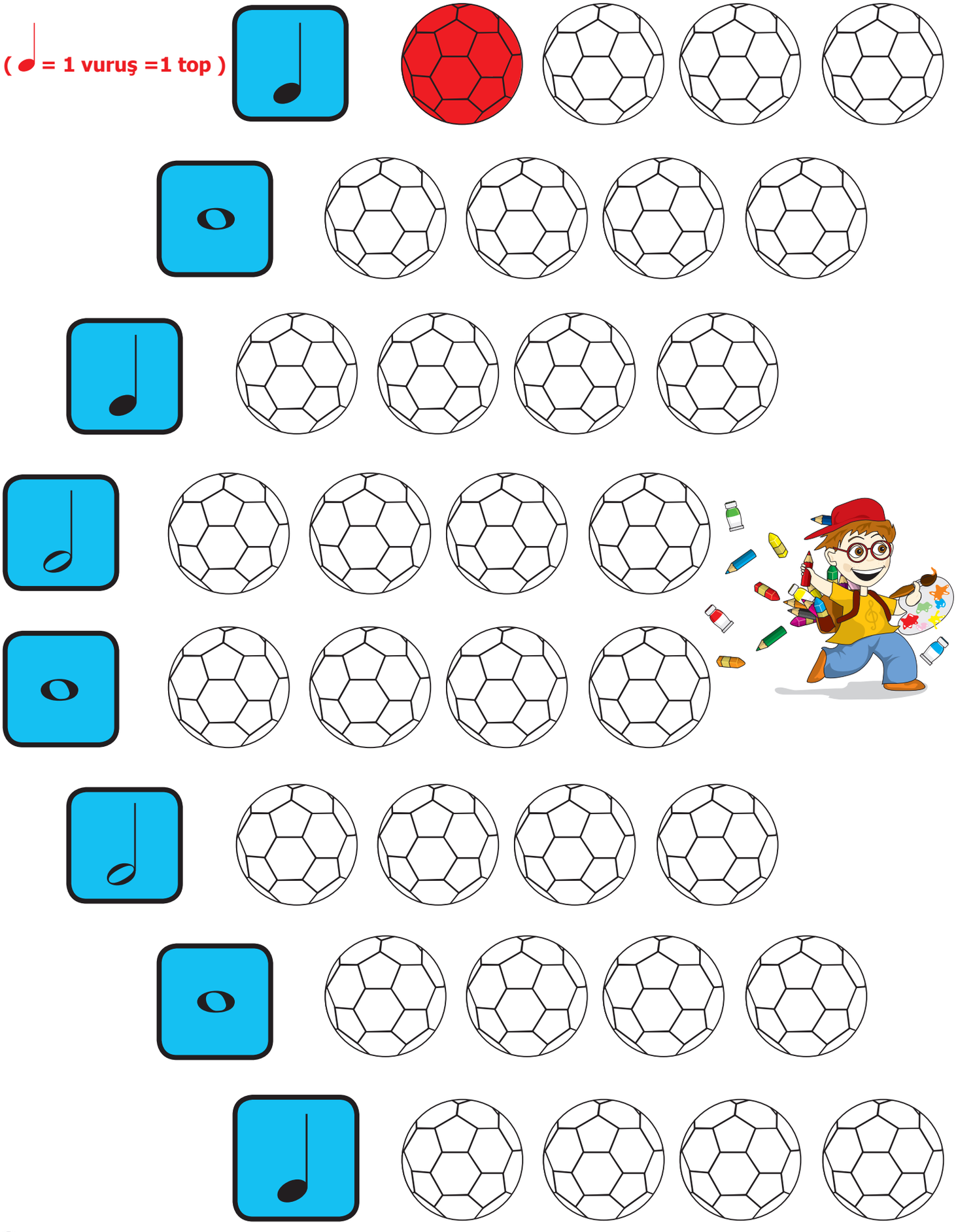

(= 1 vuruş =1 top)

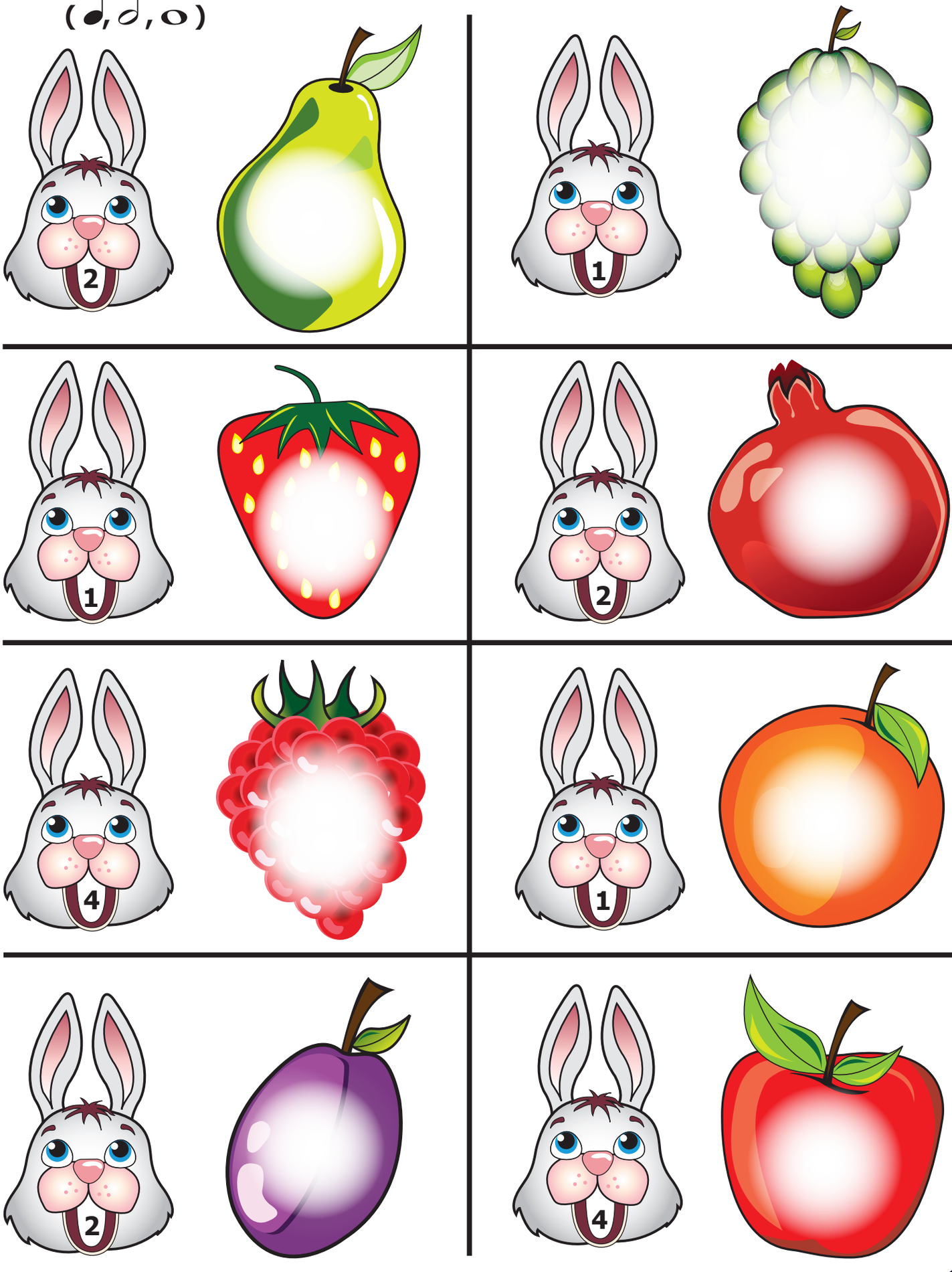

Meyvelerin içine değerlerine uygun olan notaları yazın.

(𝅘𝅥, 𝅗𝅥, 𝅝)

Noktalı İkilik

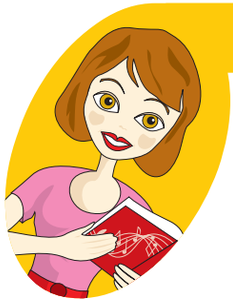

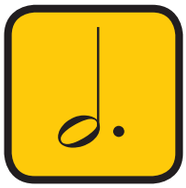

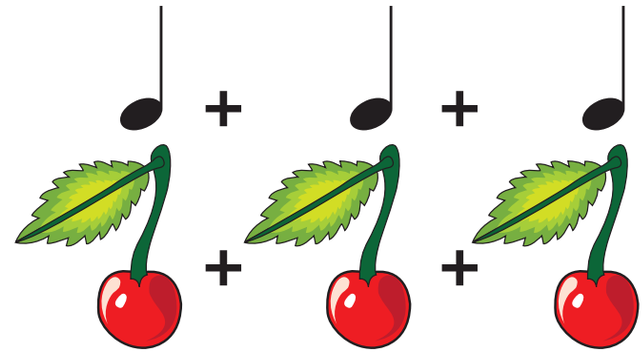

Noktalı ikilik nota

3 vuruş

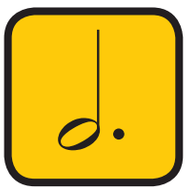

Noktalı ikilik nota

3 vuruş

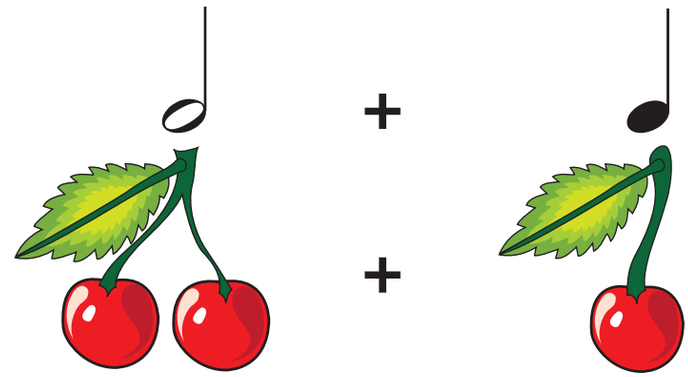

Aşağıdaki kutularda fazla olan nota değerini çıkartma ile kapatın.

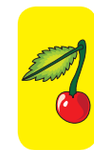

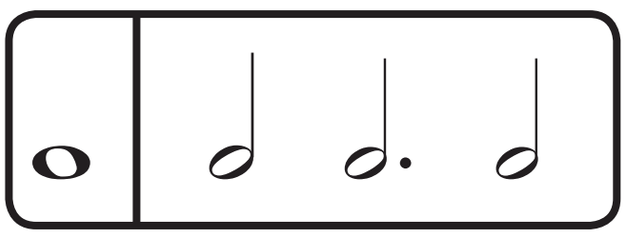

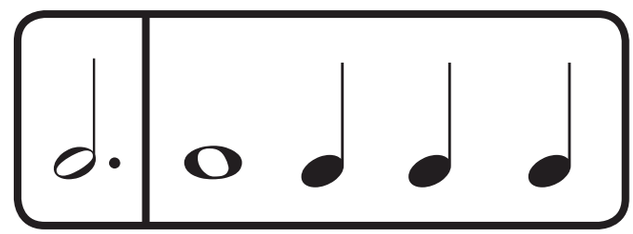

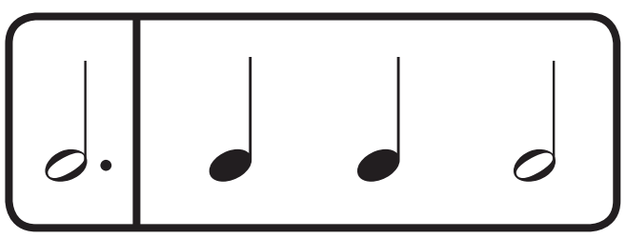

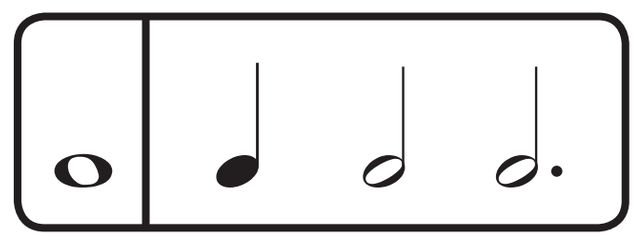

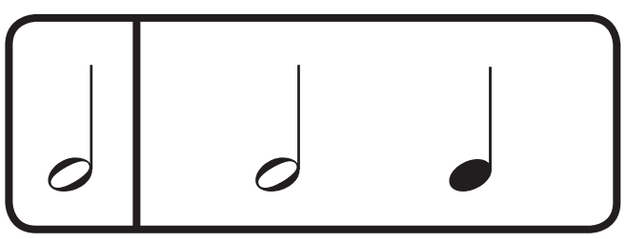

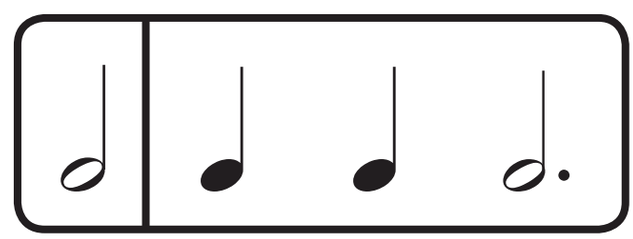

Eksik olan notaların çıkartmalarını aşağıdaki balonların içine yapıştırın.

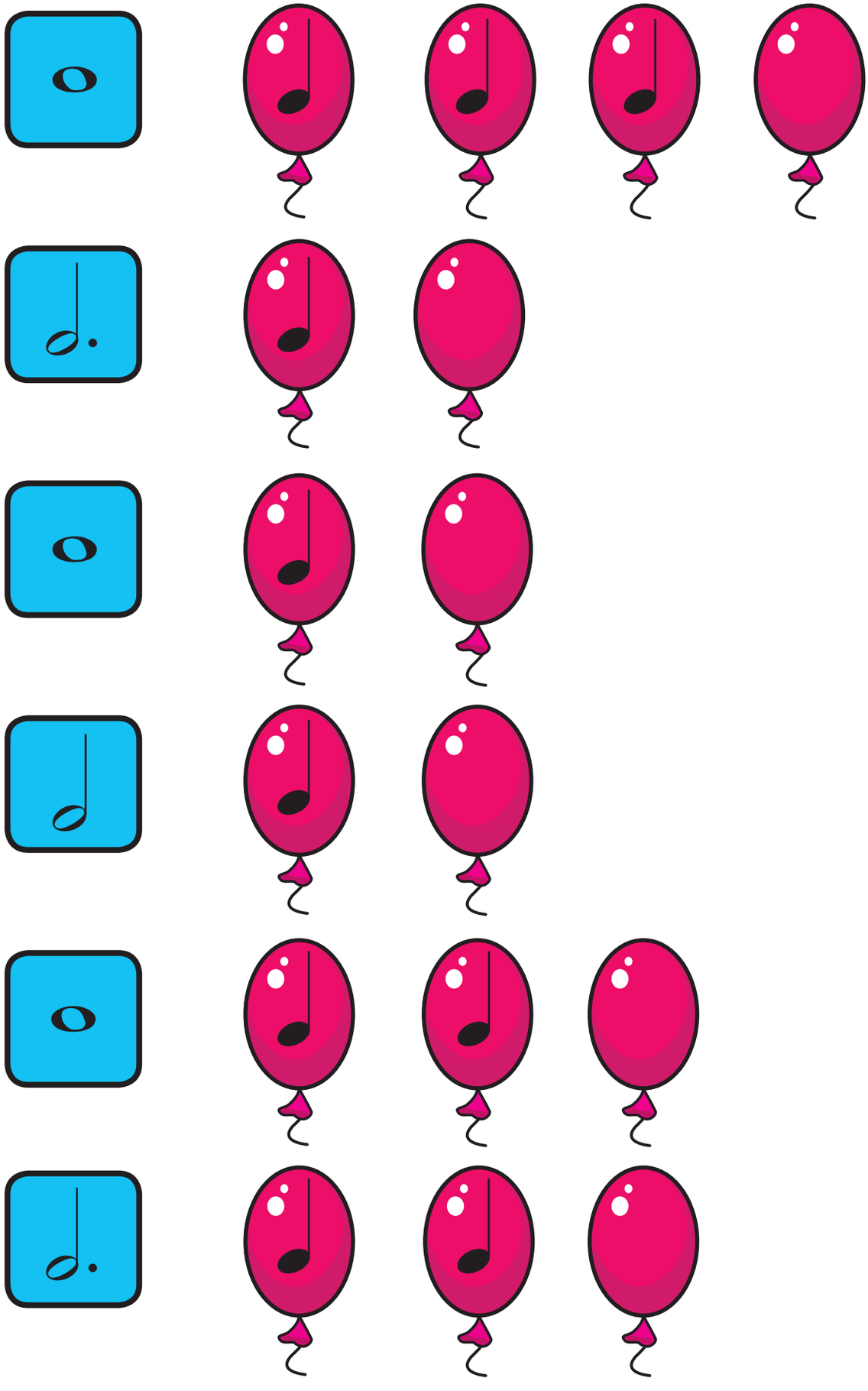

Aşağıdaki tabloda doğru olan cevaplar için (✓), yanlış olan cevaplar için (✗) işareti koyun.

𝅗𝅥. + 𝅗𝅥 = 4	
𝅝 + 𝅗𝅥 = 4	
♩ + ♩ + ♩ + ♩ = 4	
𝅗𝅥 + 𝅗𝅥 = 3	
♩ + 𝅗𝅥. + ♩ = 3	
𝅝 + 𝅗𝅥 = 2	
𝅗𝅥 + 𝅗𝅥 = 4	
𝅗𝅥. + ♩ + ♩ = 3	

Bulutların içine değerlerine uygun olan notaları yazın. (♩, 𝅗𝅥, 𝅗𝅥., 𝅝)

1 _____ 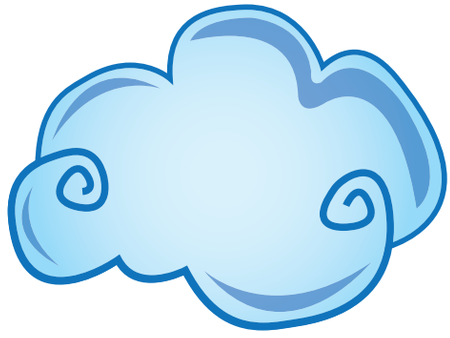

1 _____ 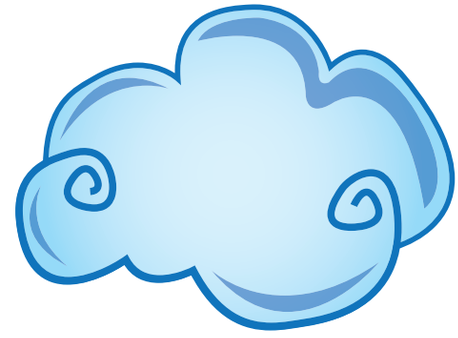

3 _____ 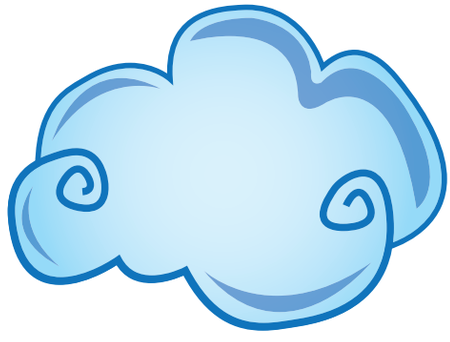

2 _____ 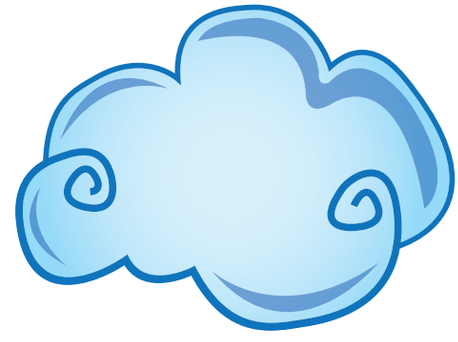

4 _____ 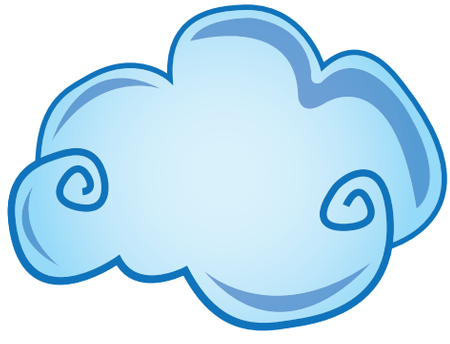

3 _____ 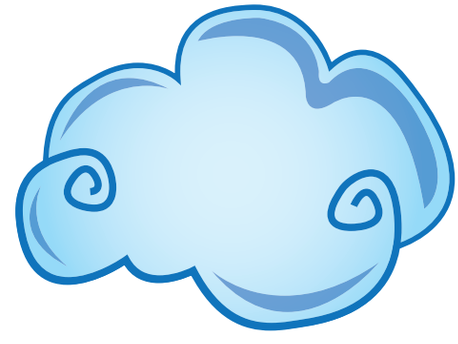

2 _____ 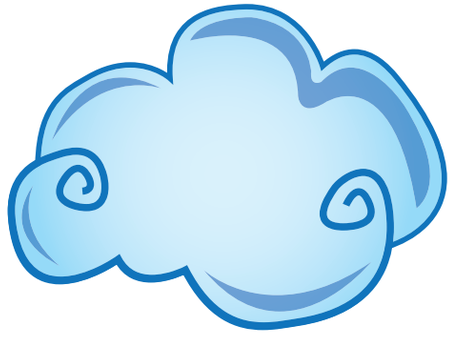

4 _____ 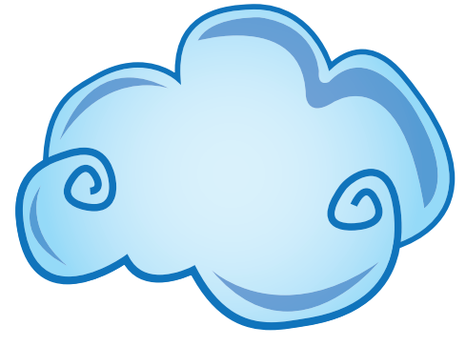

Aşağıdaki notaların altına nota değerini yazın.

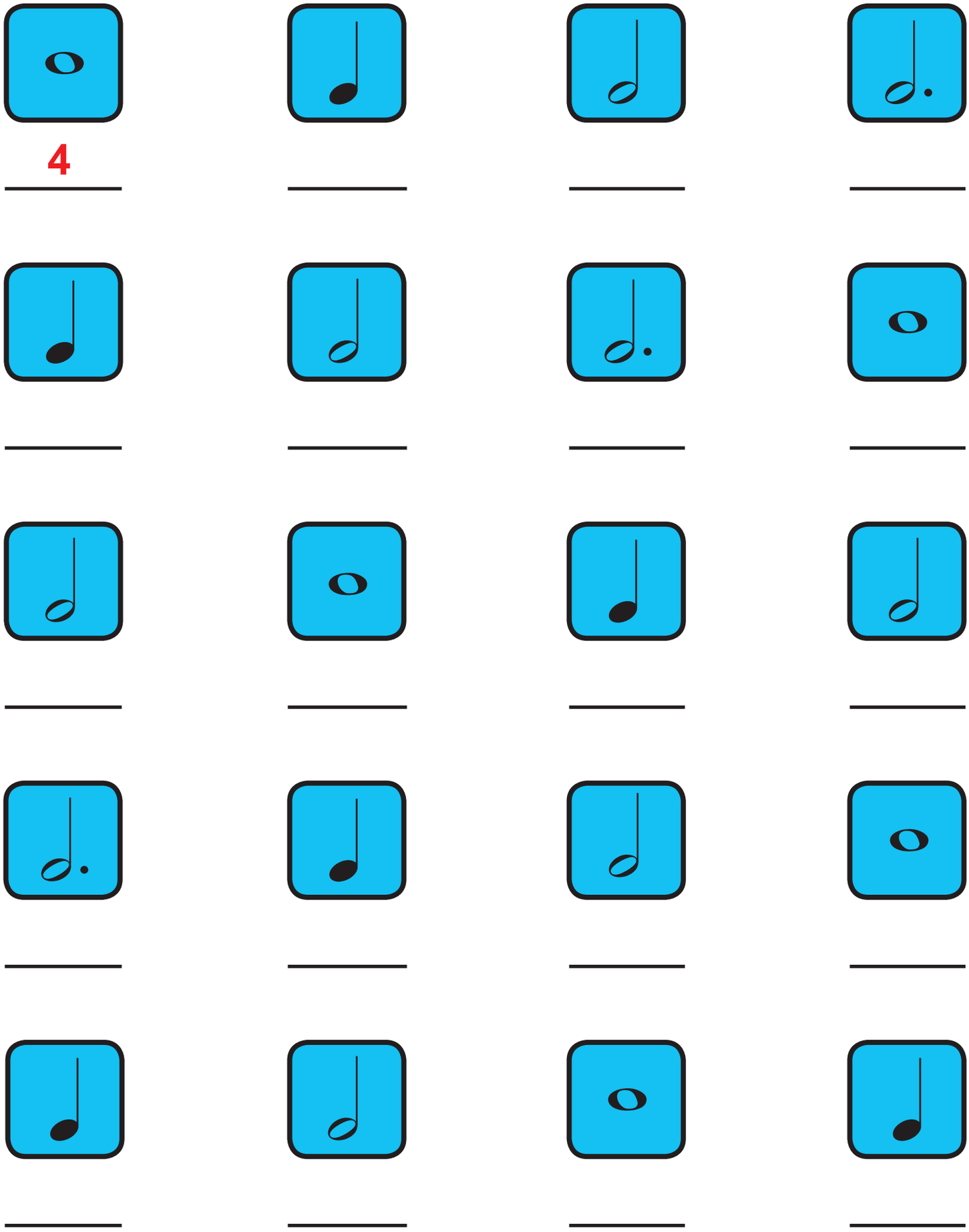

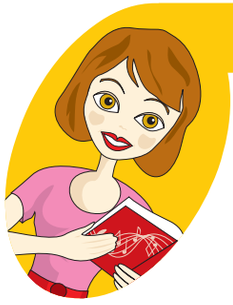

Sus İşaretleri (Es)

İSİM	NOTA	VURUŞ	SUS
Birlik	𝅝	4	𝄻
Noktalı İkilik	𝅗𝅥.	3	𝄼.
İkilik	𝅗𝅥	2	𝄼
Dörtlük	♩	1	𝄽

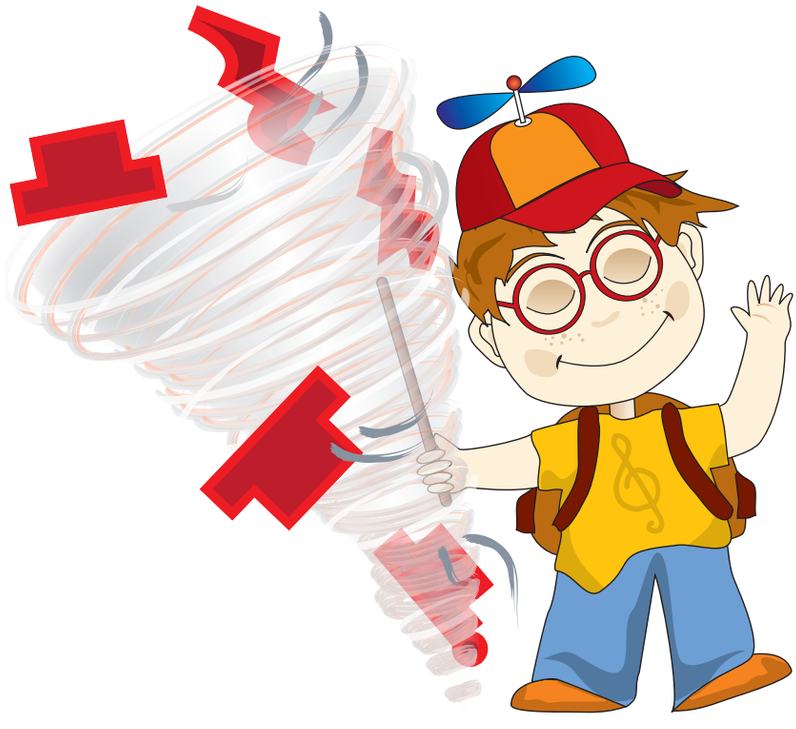

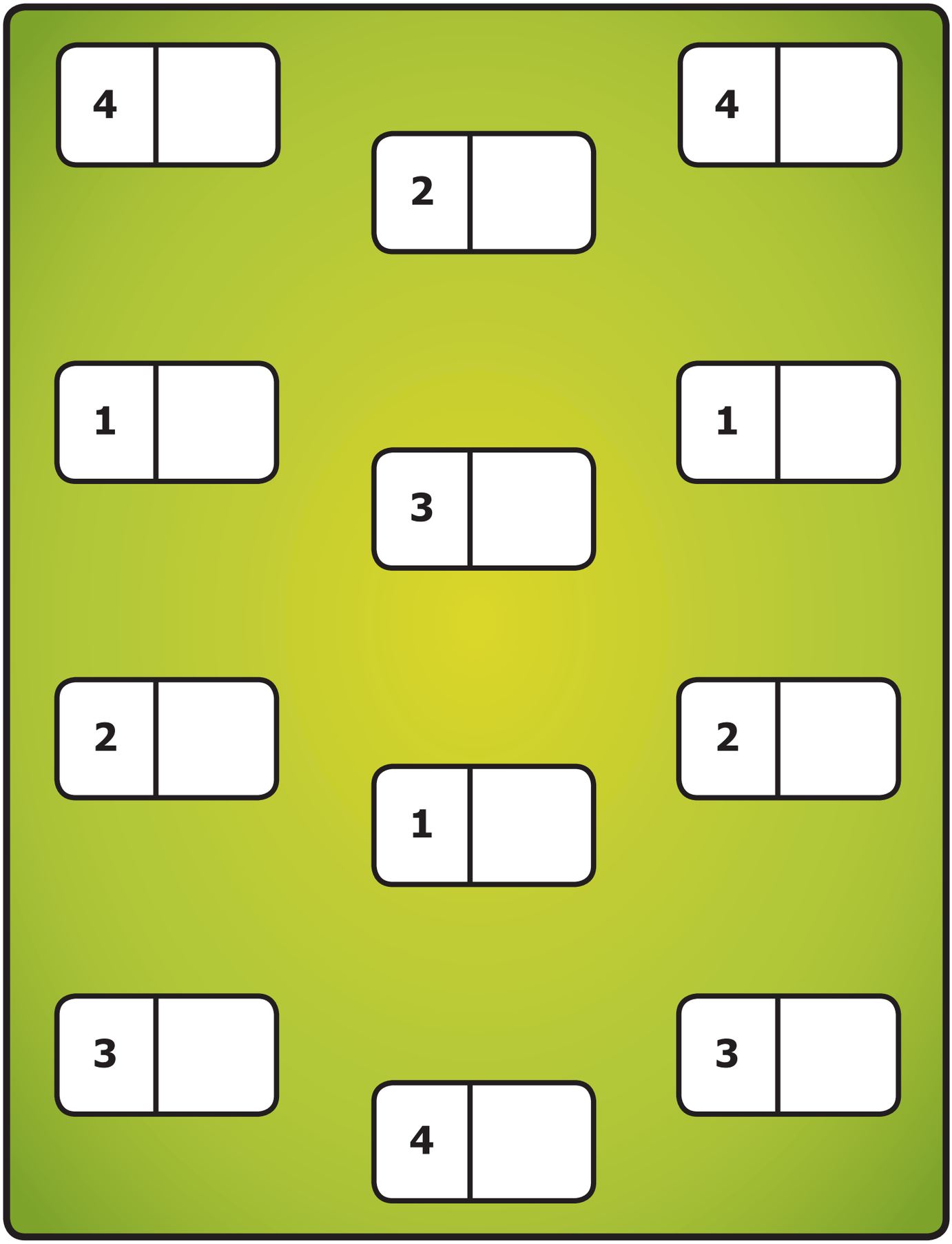

Aşağıdaki nota değerlerinin yanına nota değerine uygun olan sus işareti çıkartmasını yapıştırın.

Sus işaretlerinin değerine göre topları istediğiniz renge boyayın.

(= 1 vuruş = 1 top)

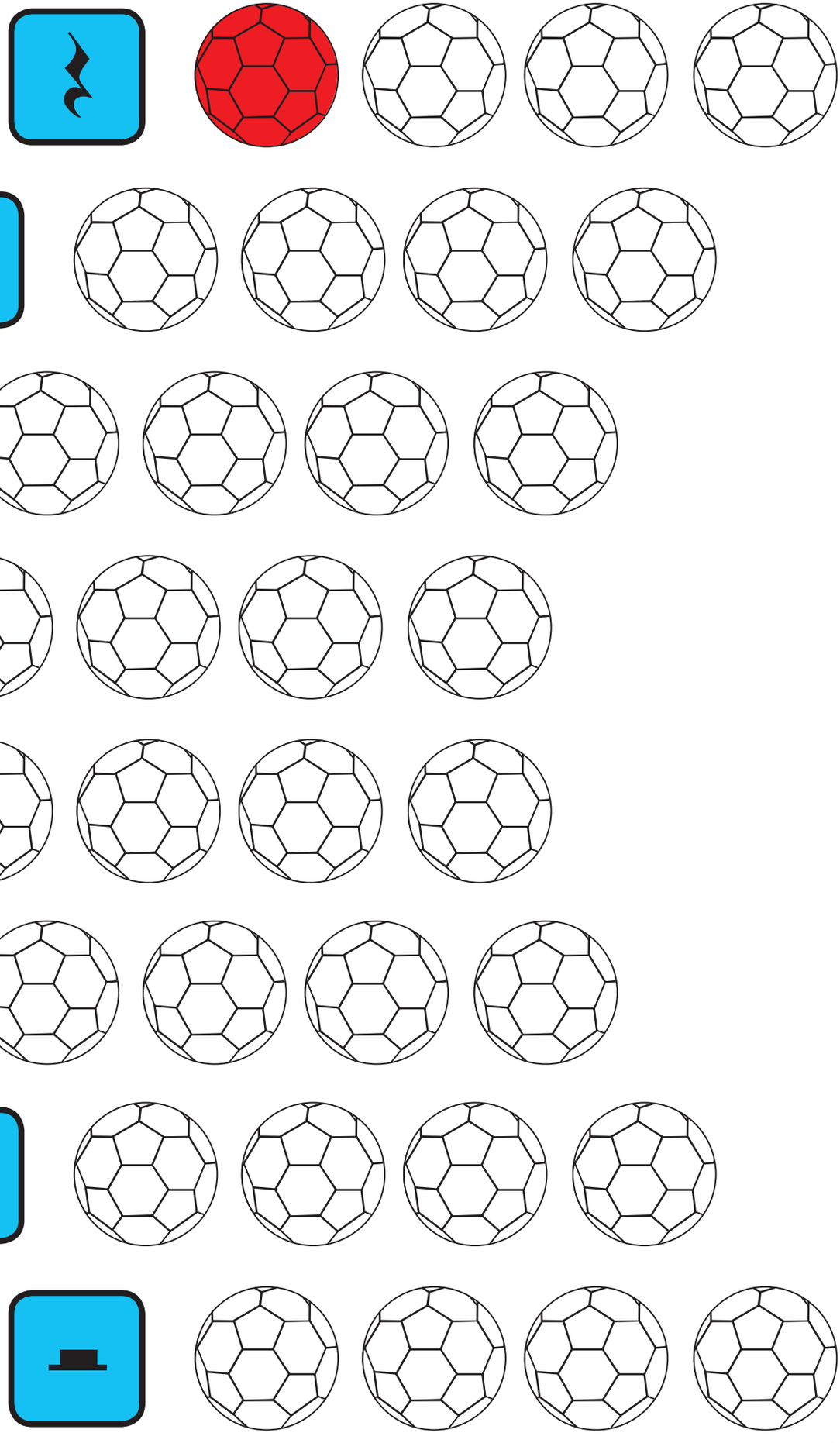

Aşağıdaki kutularda fazla olan nota ve sus işaretlerini yuvarlak içine alıp boyayın.

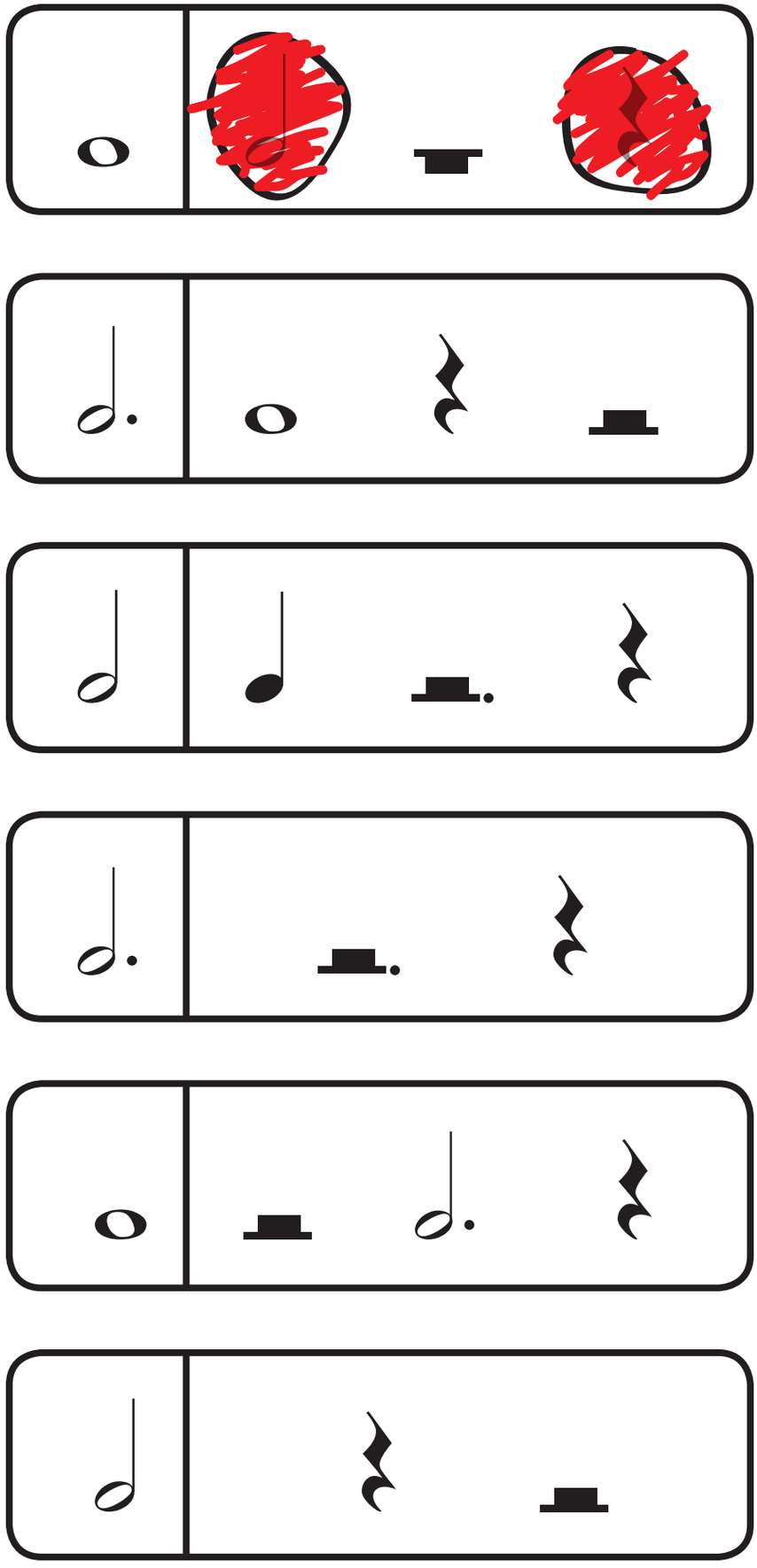

Porte

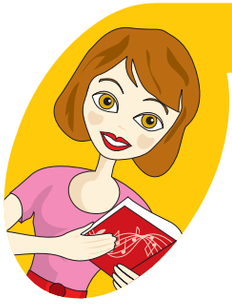

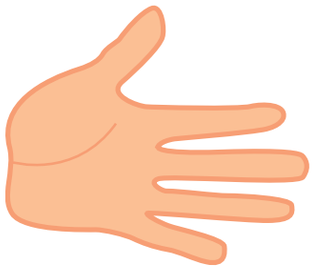

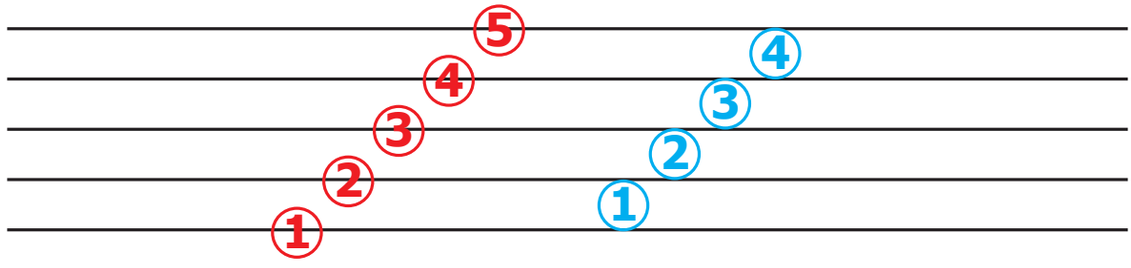

Porte 5 çizgi ve 4 aralıktan oluşur.

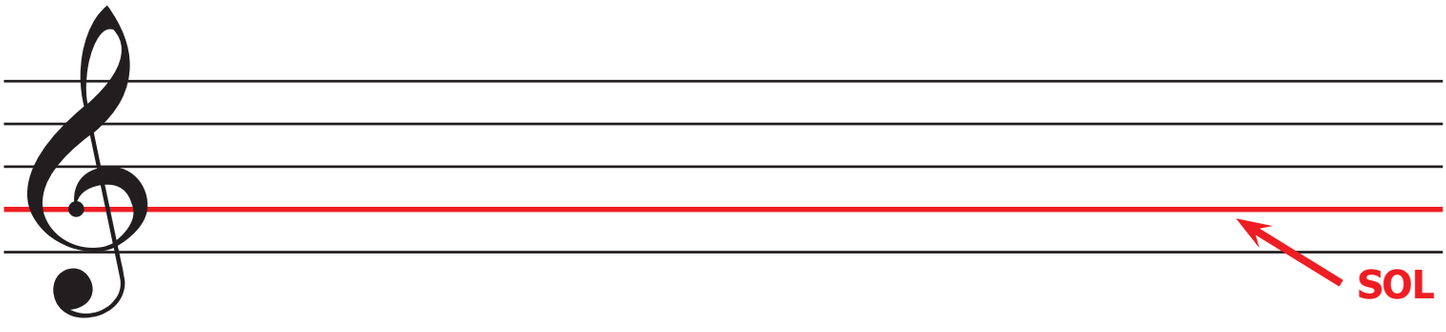

Sol anahtarı notalara isim vermemizi sağlar. Başladığı çizgiye adını verir.

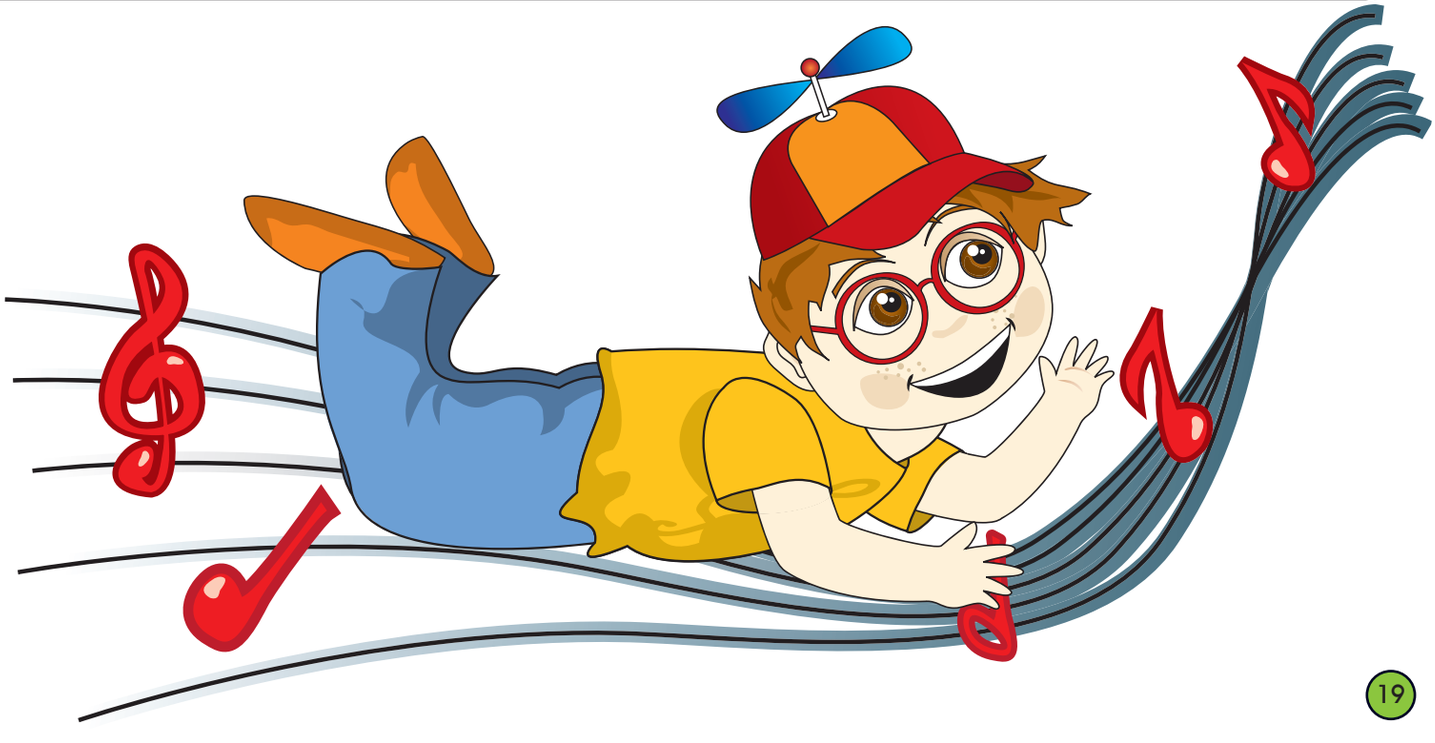

Aşağıdaki portelere Sol anahtarını çizin.

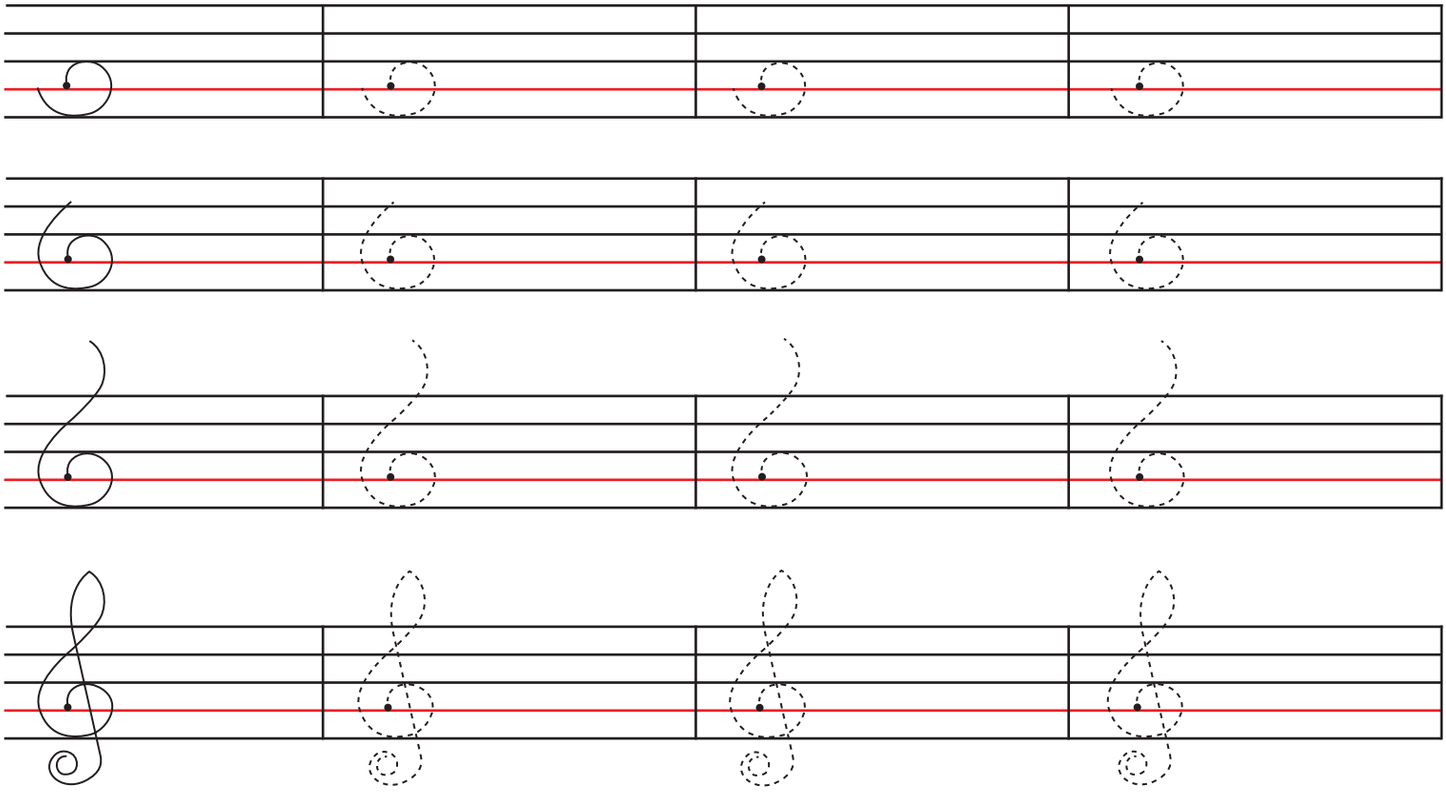

Aşağıdaki portelere Sol anahtarları çizerek elinizi alıştırın.

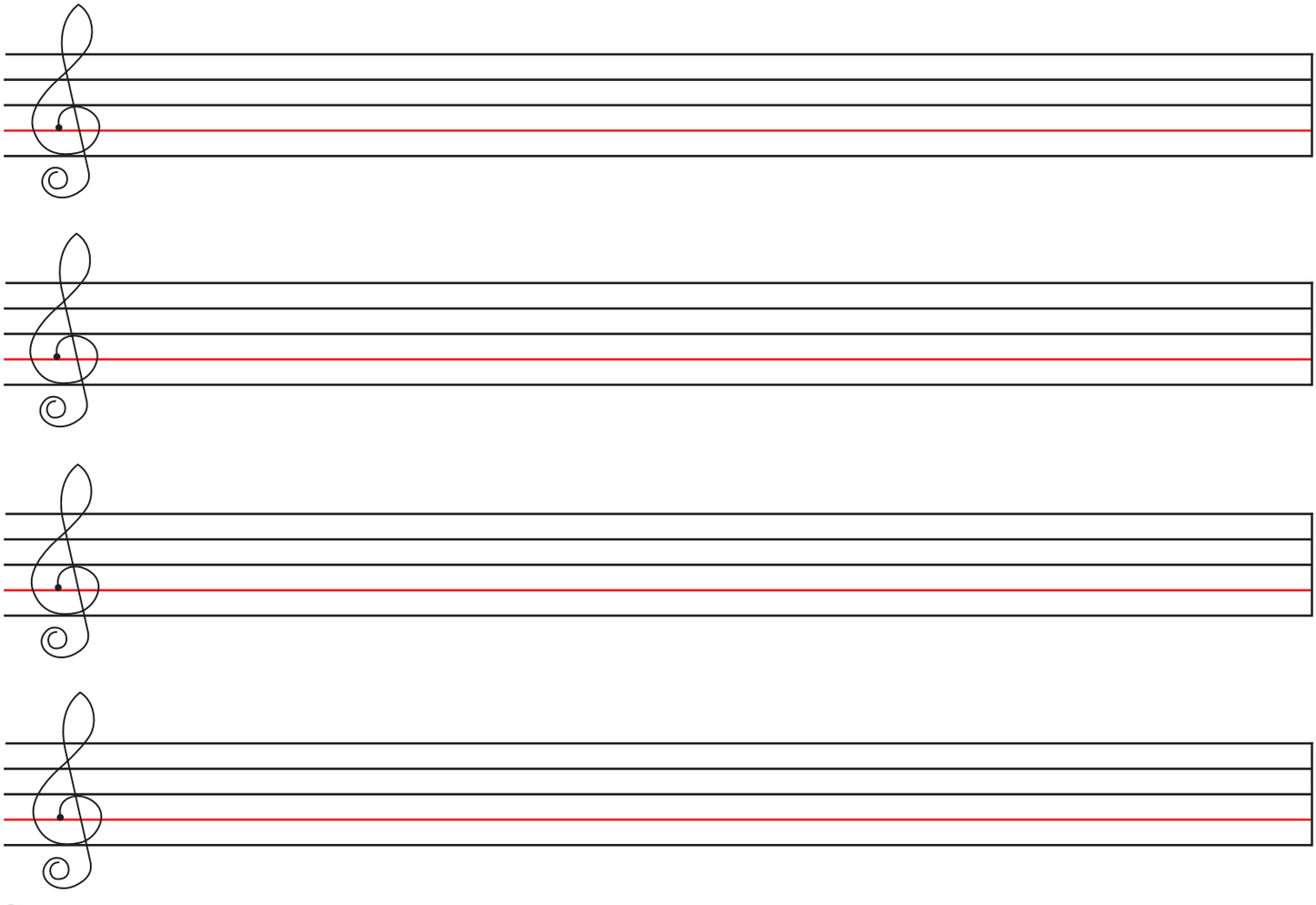

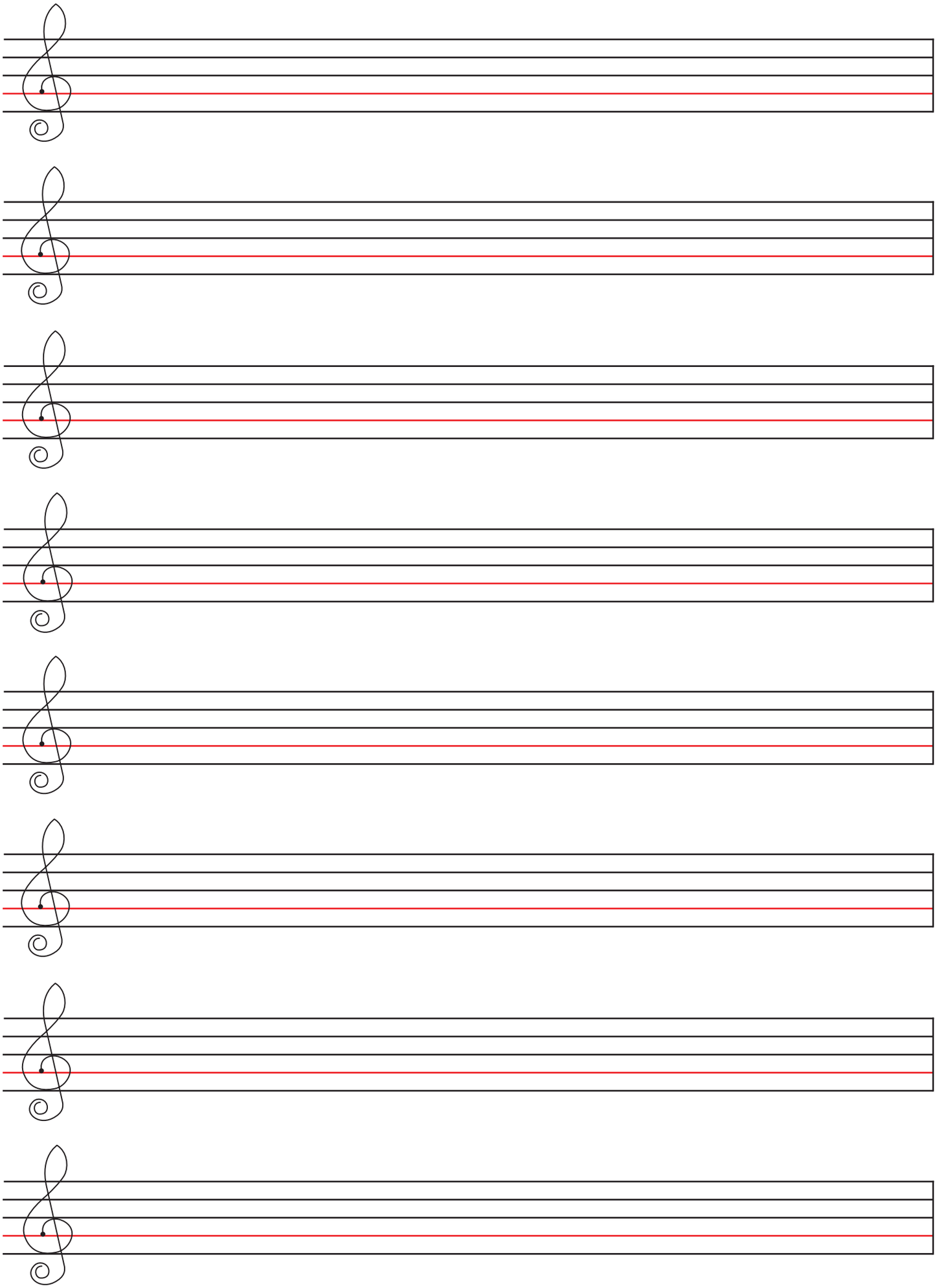

Notalar

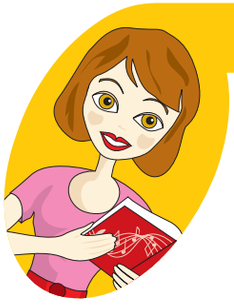

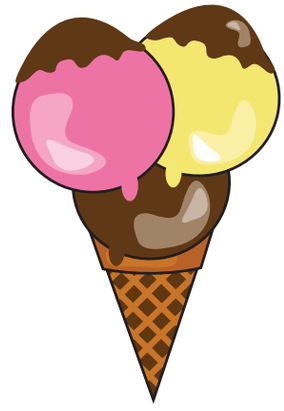

Do için **Dondurma**

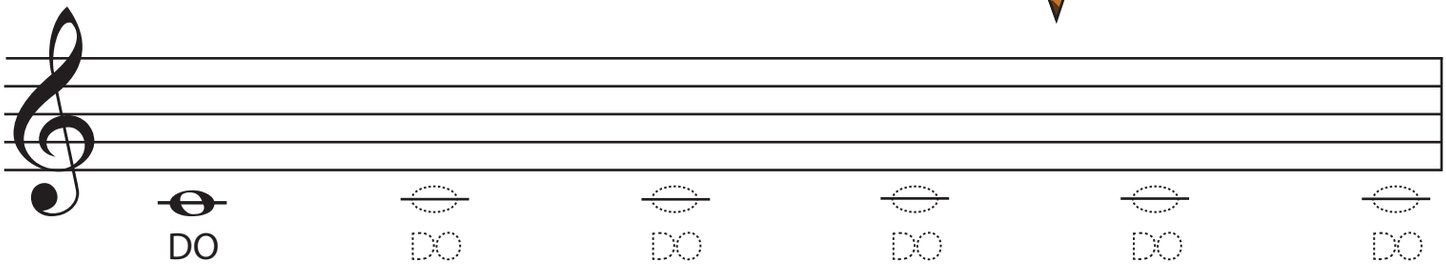

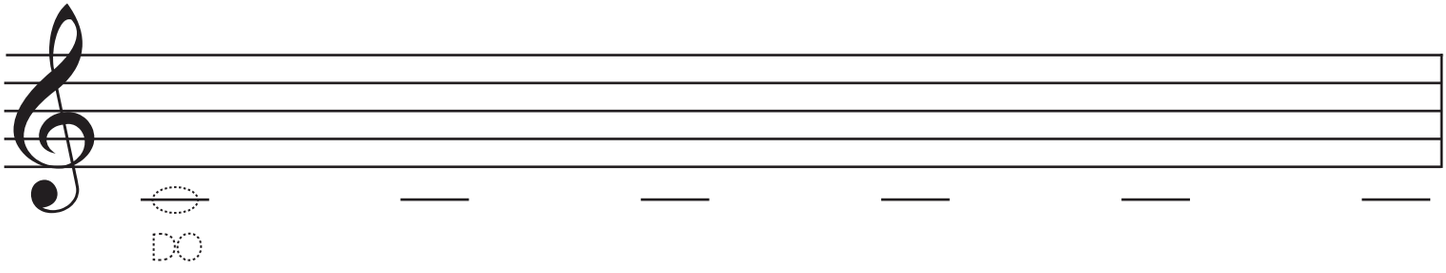

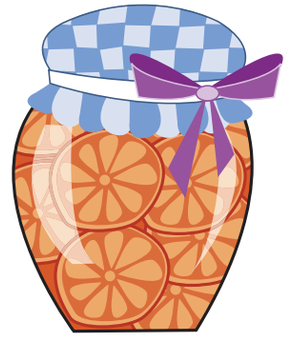

DO notalarını yazın.

Re için **Reçel**

RE notalarını yazın.

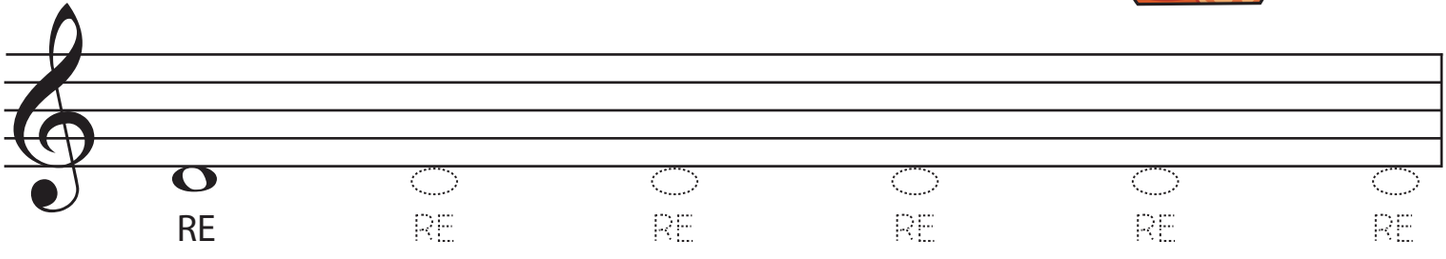

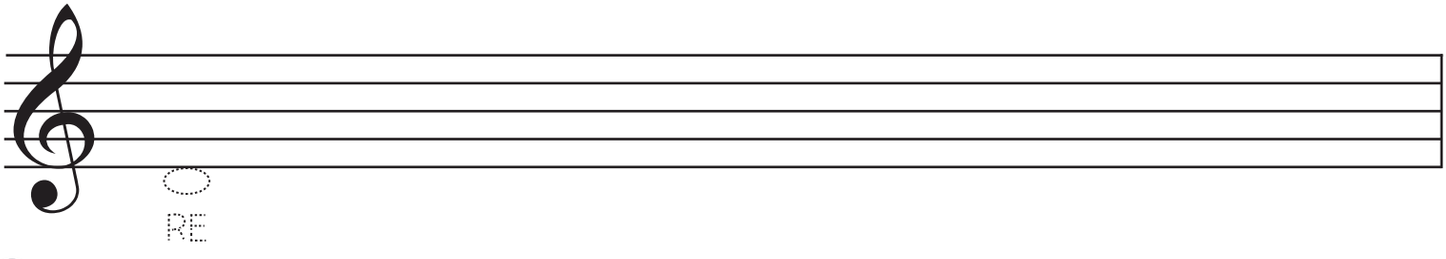

Mi için **Misket**

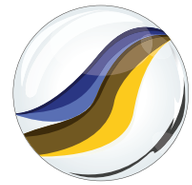

Mİ notalarını yazın.

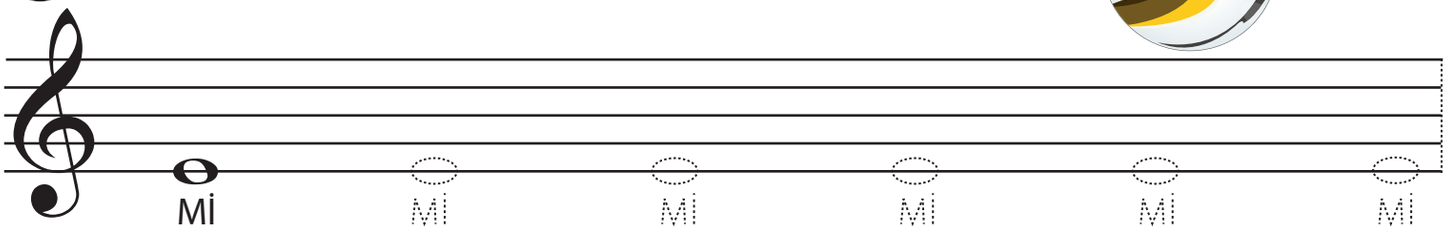

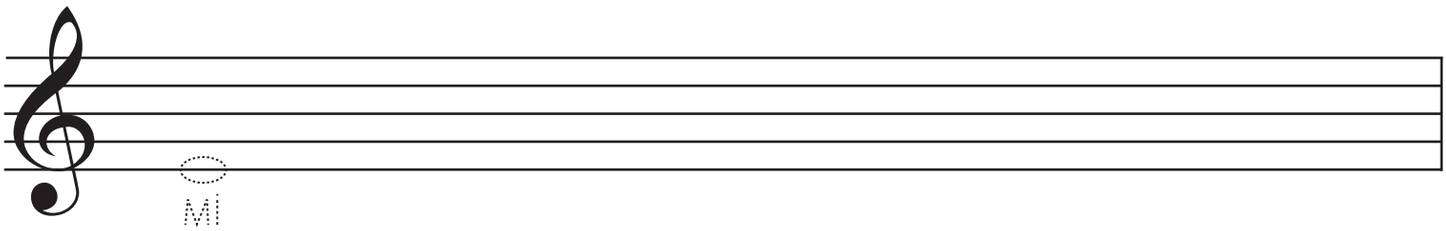

Aşağıdaki notaların altına isimlerini yazın.

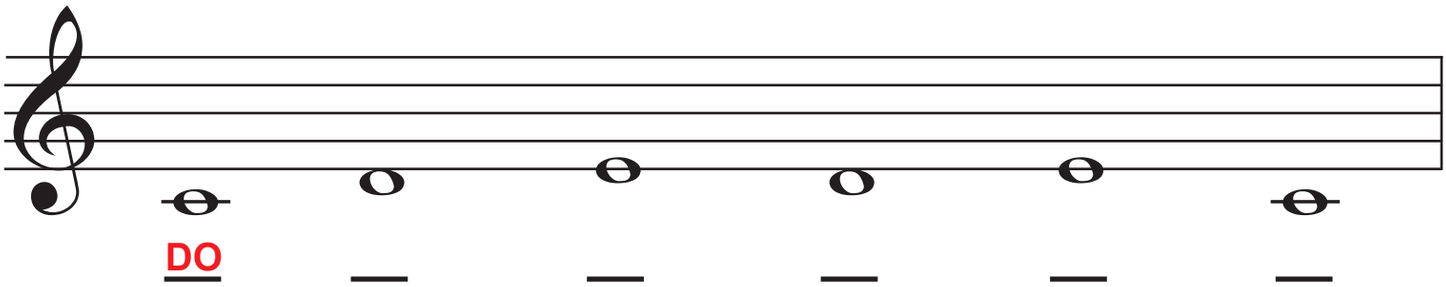

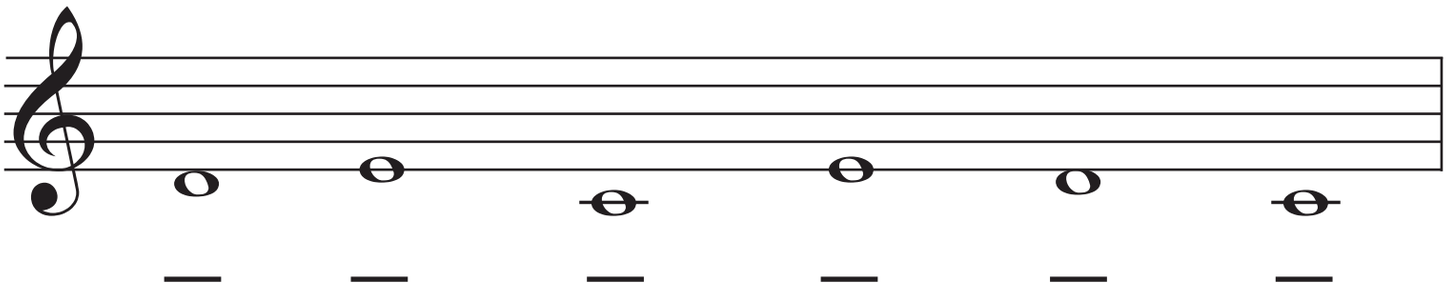

Notaları yazın.

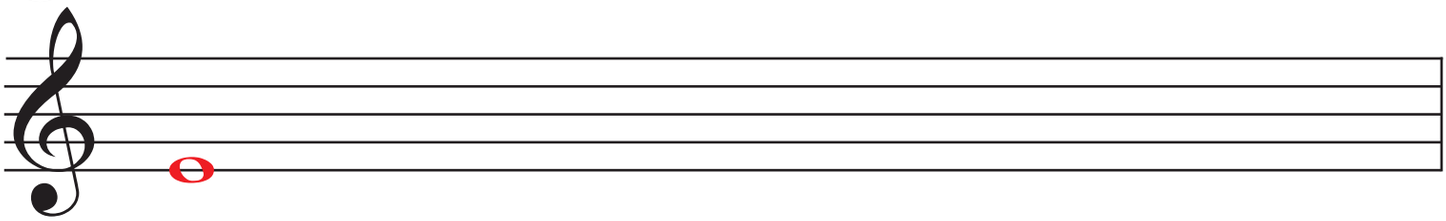

Mİ **RE** **DO** **RE** **Mİ** **DO**

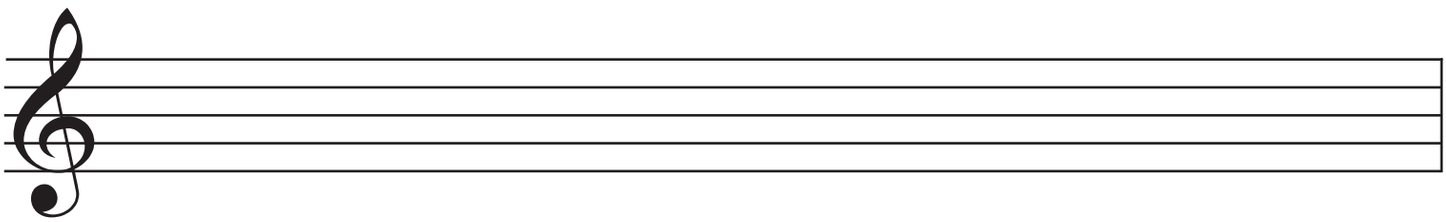

RE **Mİ** **DO** **Mİ** **RE** **DO**

Aşağıdaki notaların altına notanın ismini ve değerini yazın.

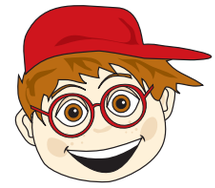

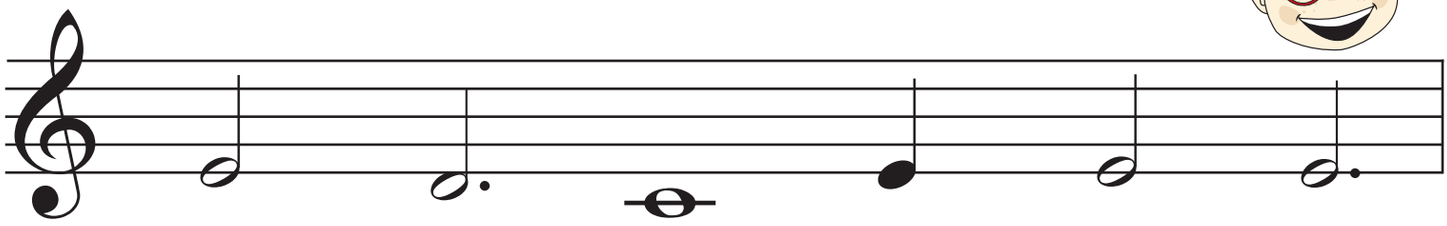

Mİ/2

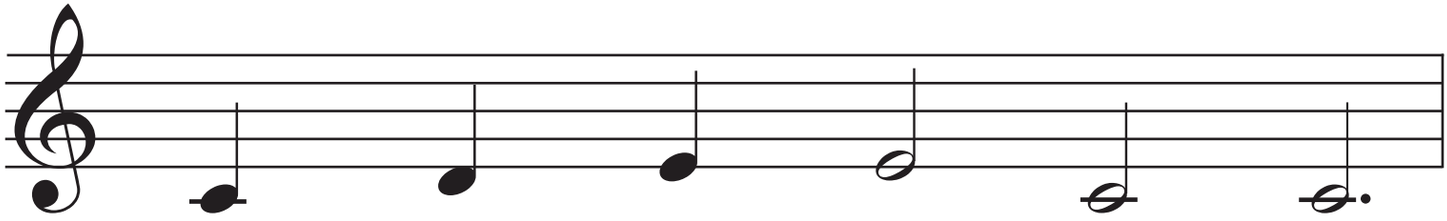

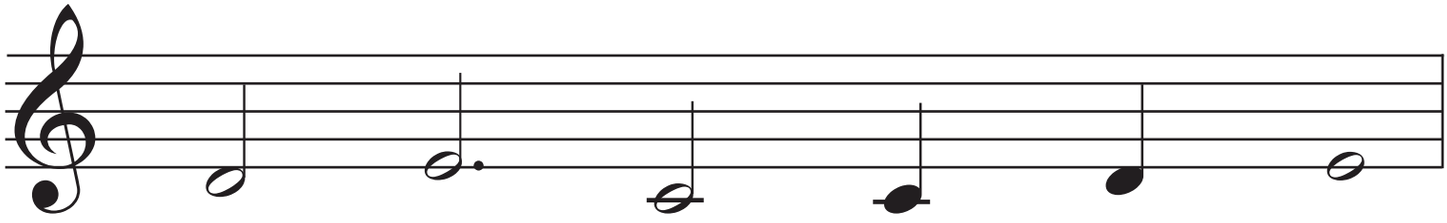

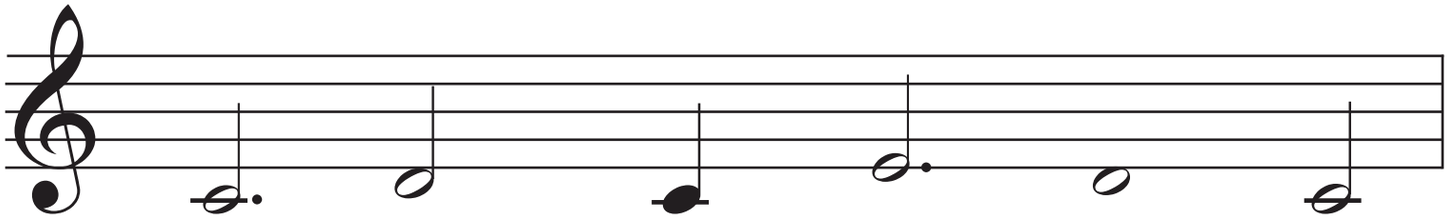

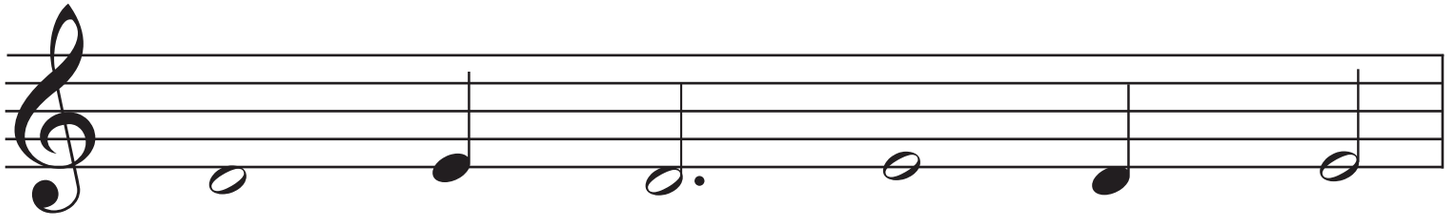

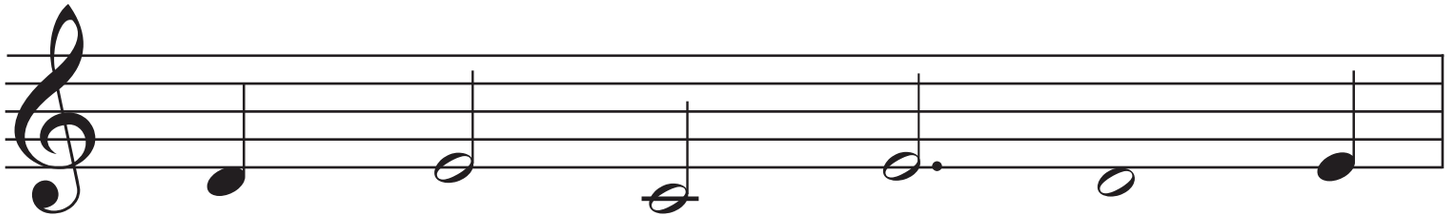

Aşağıdaki nota gruplarını isimleri ile eşleştirin.

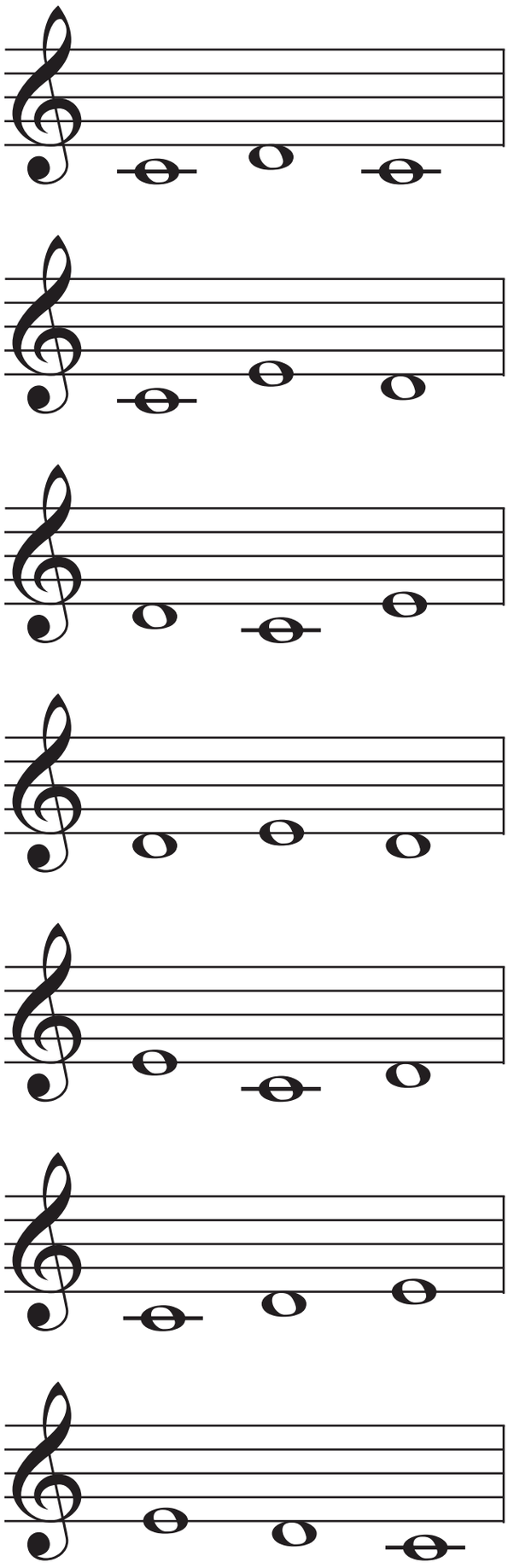

RE Mİ RE
Mİ DO RE
DO RE DO
Mİ RE DO
DO RE Mİ
DO Mİ RE
RE DO Mİ

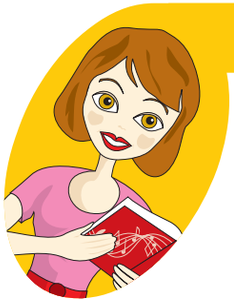

Notalar

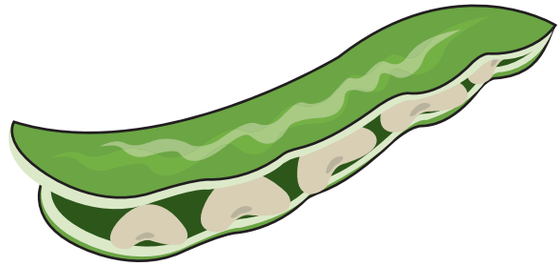

Fa için **Fasulye**

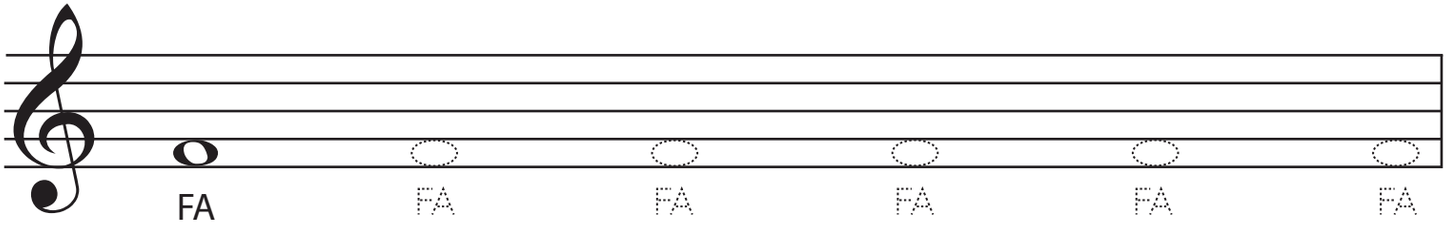

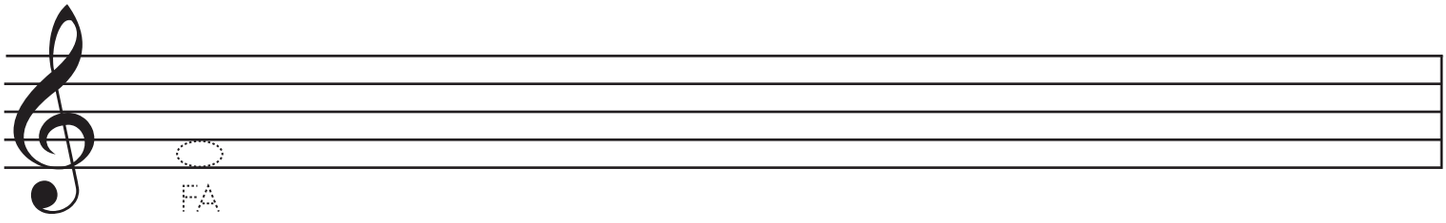

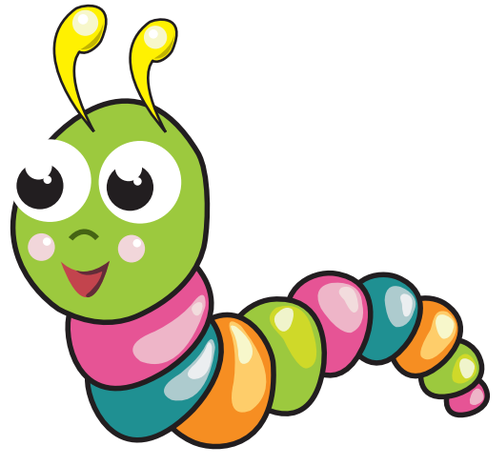

FA notalarını yazın.

Sol için **Solucan**

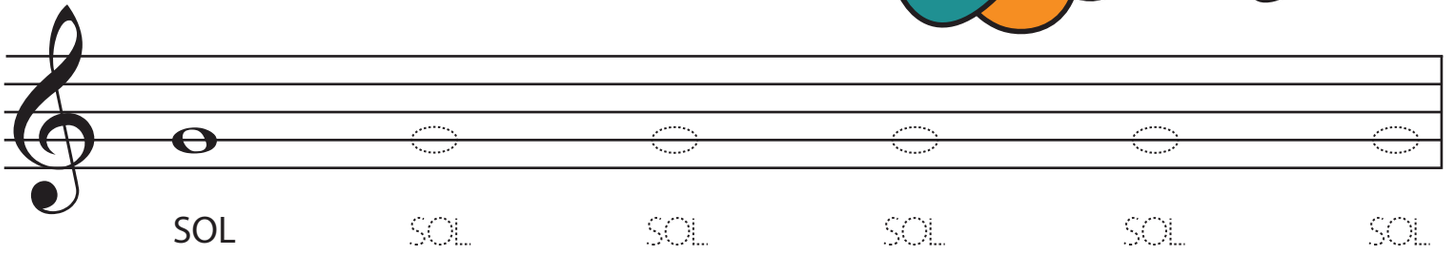

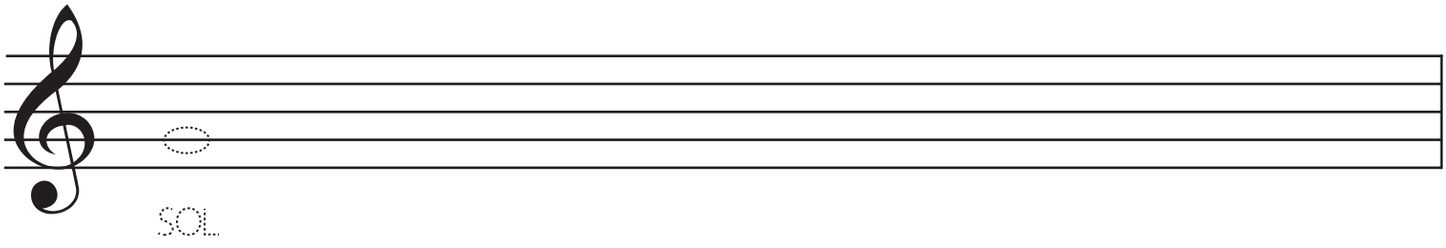

SOL notalarını yazın.

Aşağıdaki notaların isimlerini yazın.

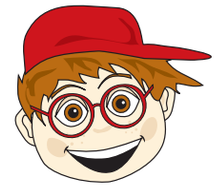

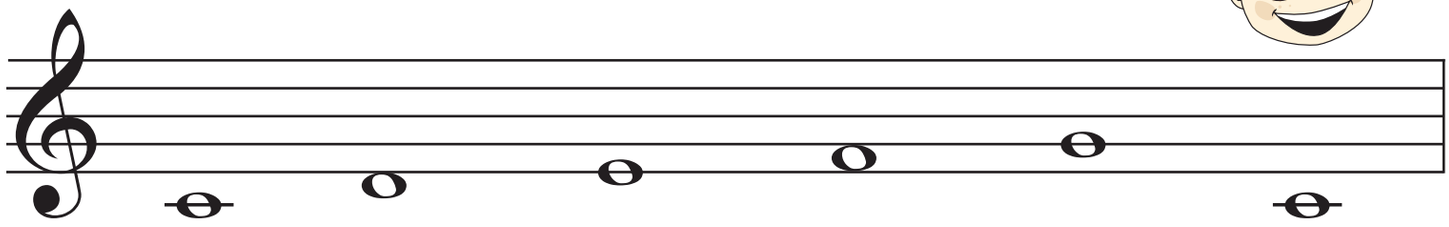

DO _ _ _ _ _

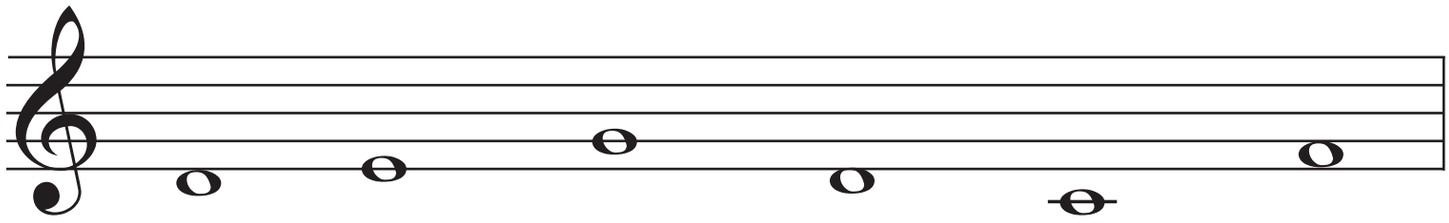

_ _ _ _ _ _

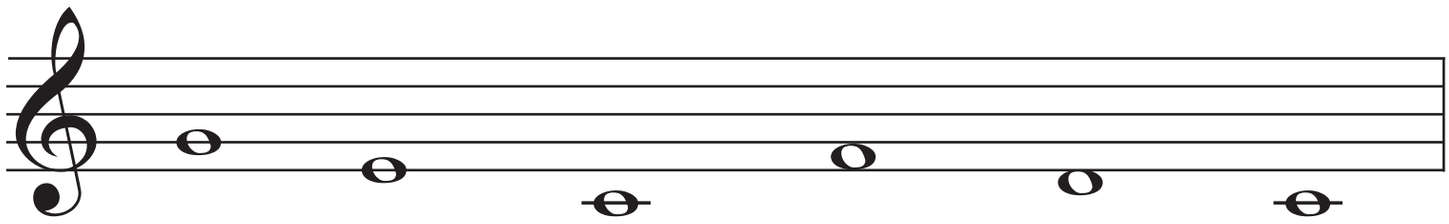

_ _ _ _ _ _

Notaları yazın.

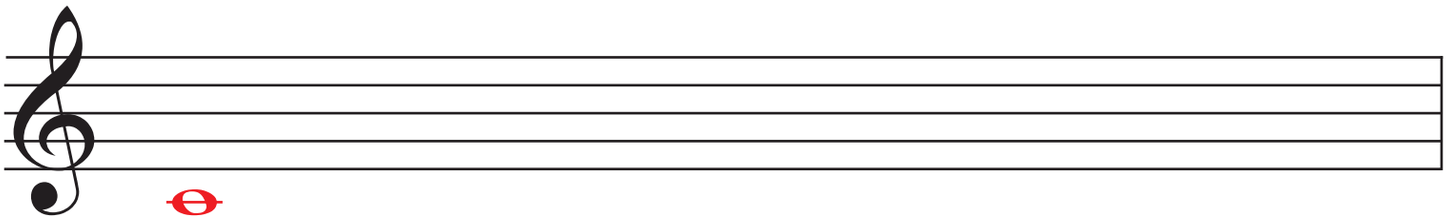

DO RE Mİ FA SOL DO

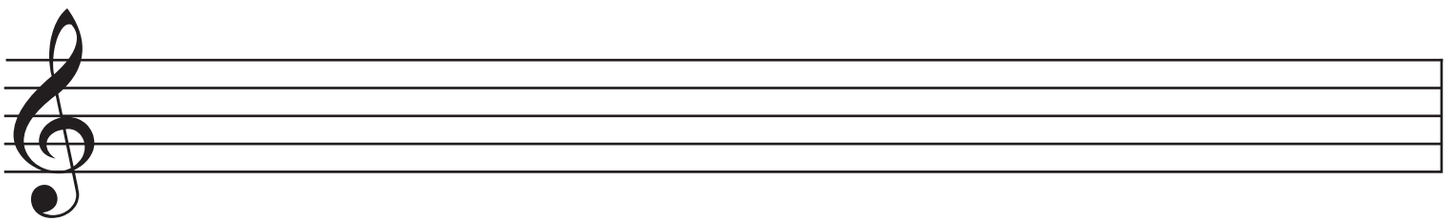

RE Mİ SOL RE DO FA

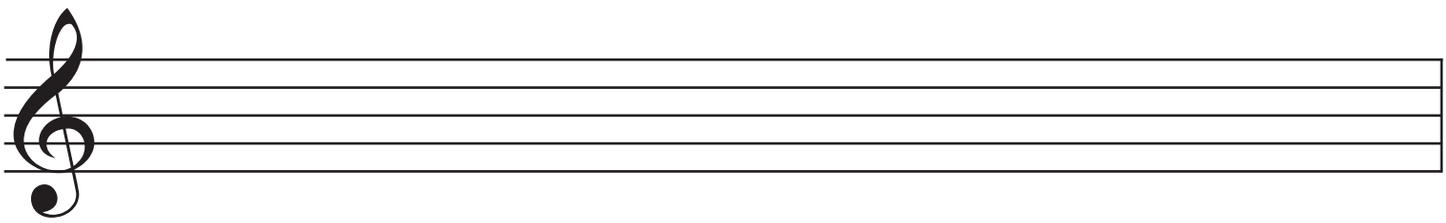

SOL Mİ DO FA RE DO

Çizgileri takip edin ve aynı notanın çıkartmasını balonların içine yapıştırın.

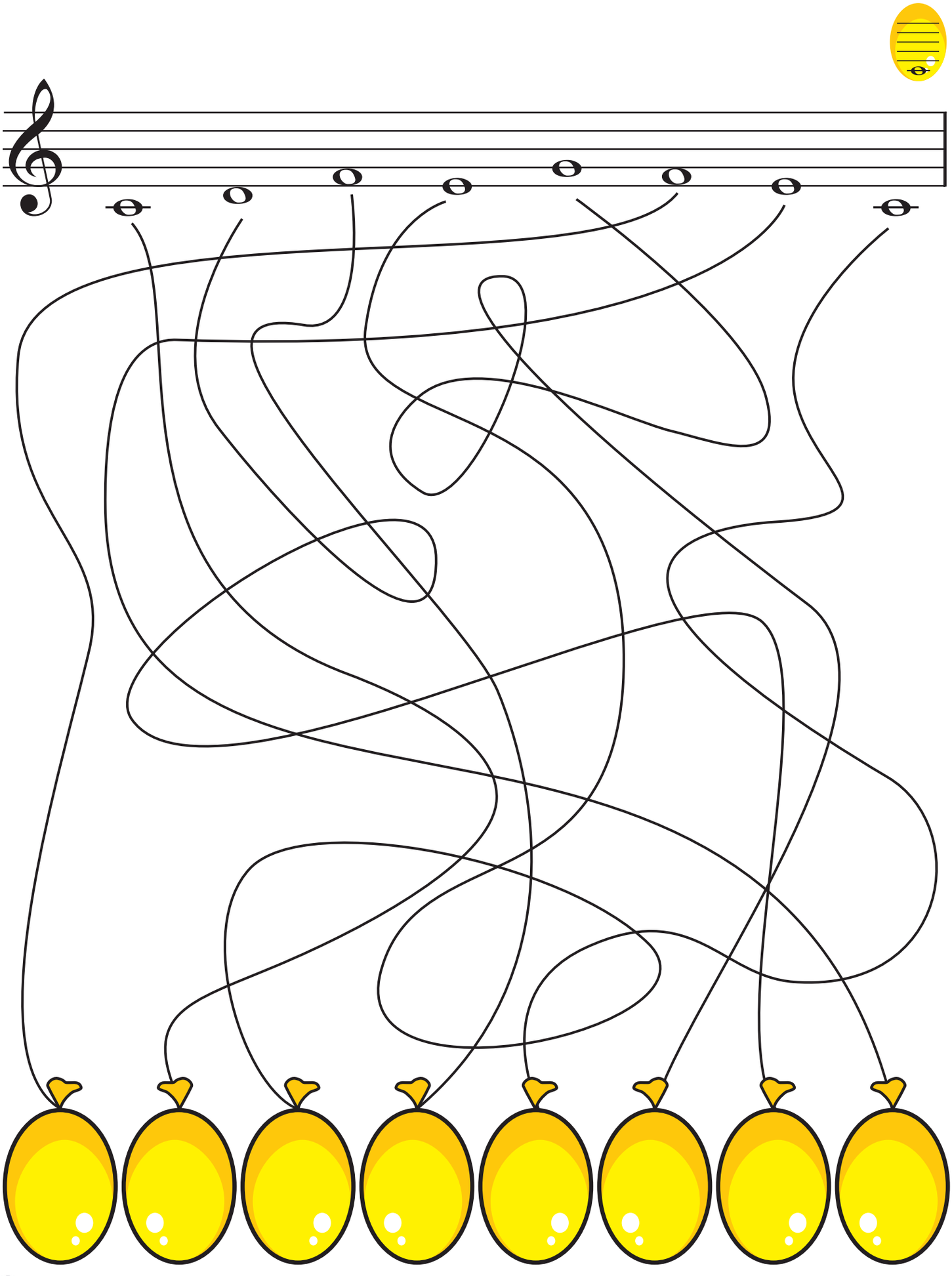

Aşağıdaki nota gruplarını isimleri ile eşleştirin.

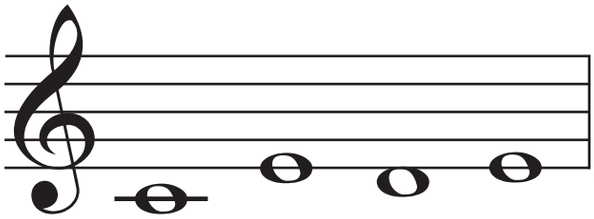

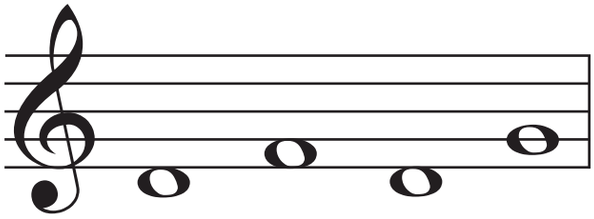

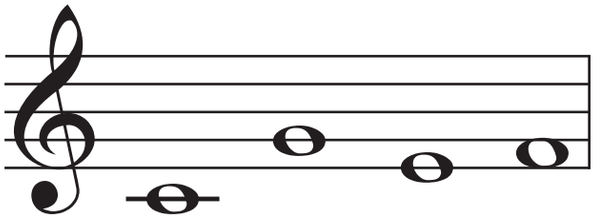

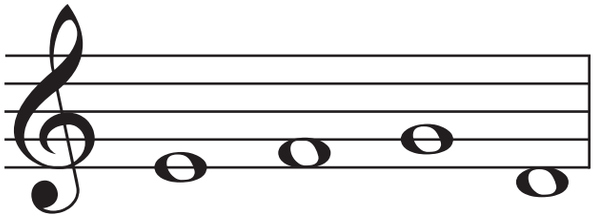

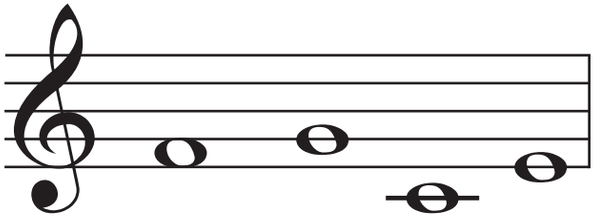

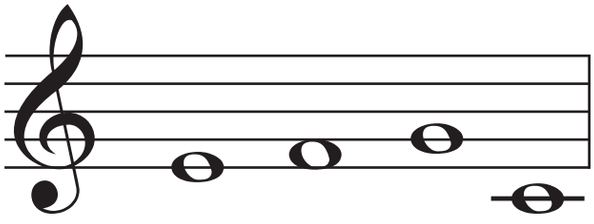

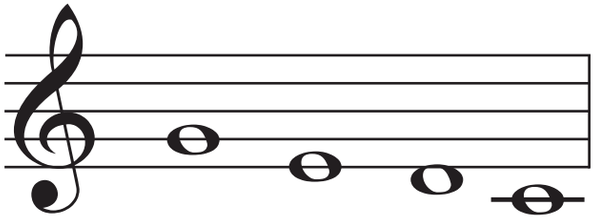

DO SOL Mİ FA
DO Mİ RE Mİ
Mİ FA SOL DO
FA SOL DO Mİ
RE FA RE SOL
Mİ FA SOL RE
SOL Mİ RE DO

Notalar

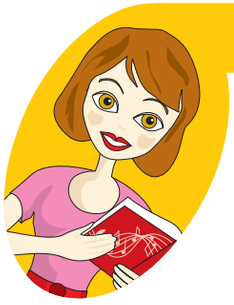

La için **Lamba**

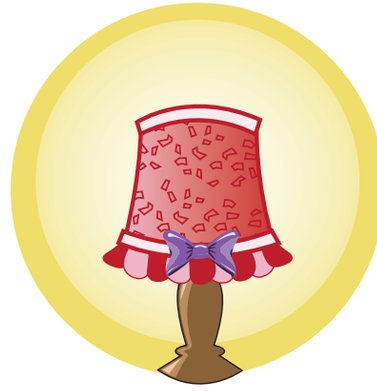

LA notalarını yazın.

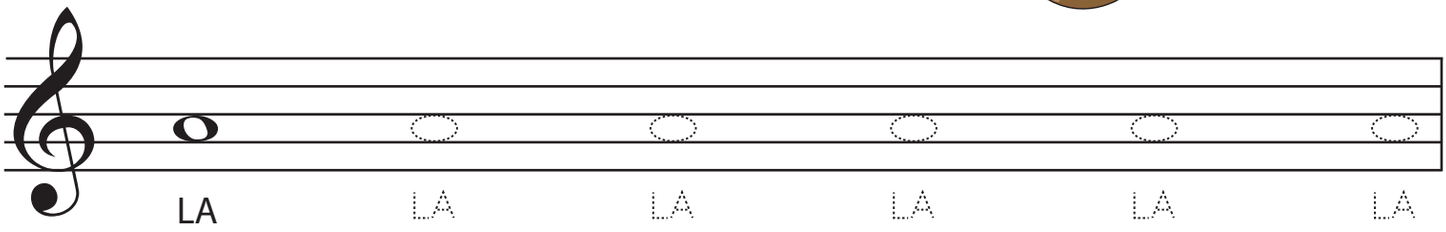

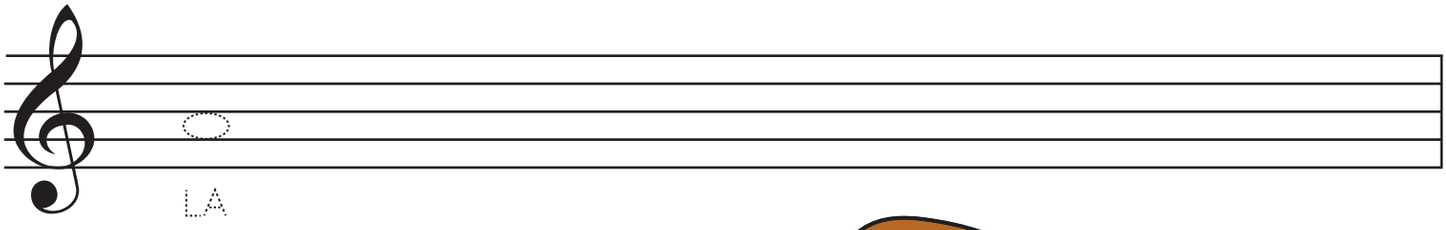

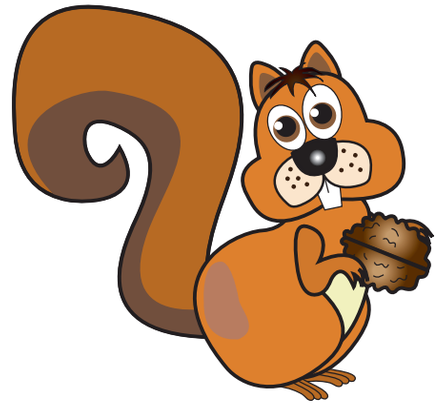

Si için **Sincap**

Sİ notalarını yazın.

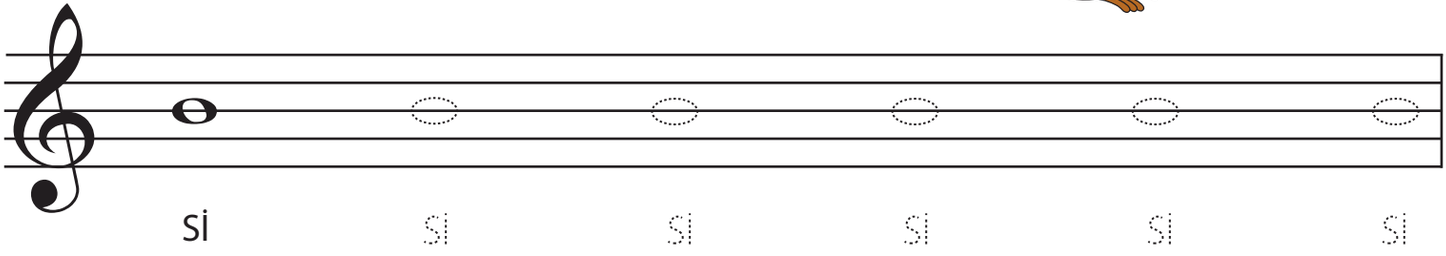

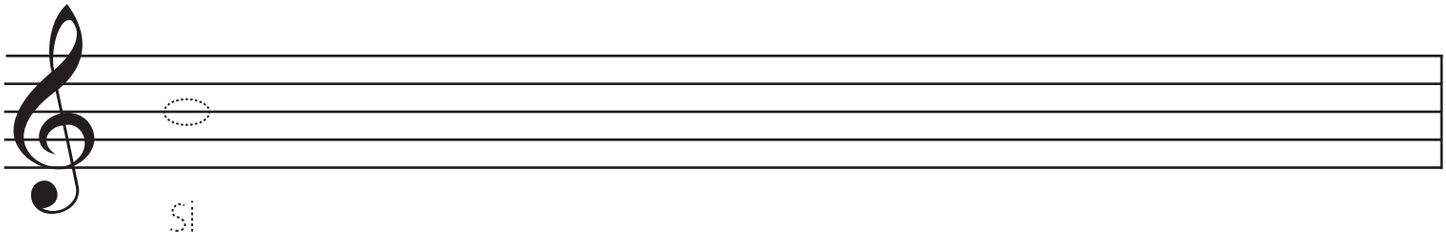

Do için **Domates**

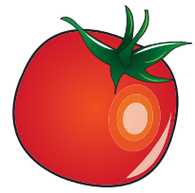

DO notalarını yazın.

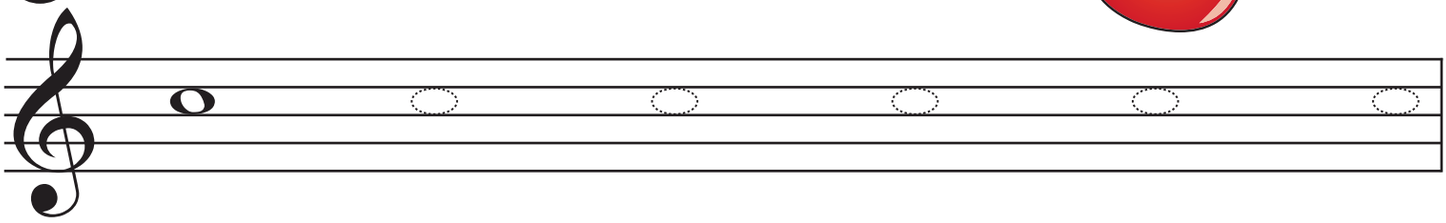

DO DO DO DO DO DO

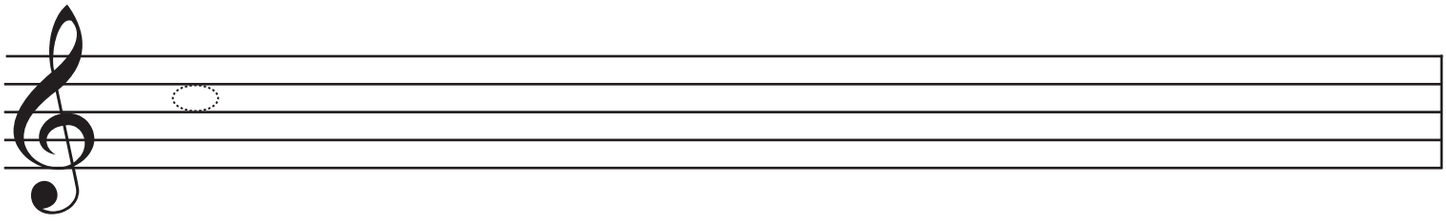

DO

Aşağıdaki notaların altına isimlerini yazın.

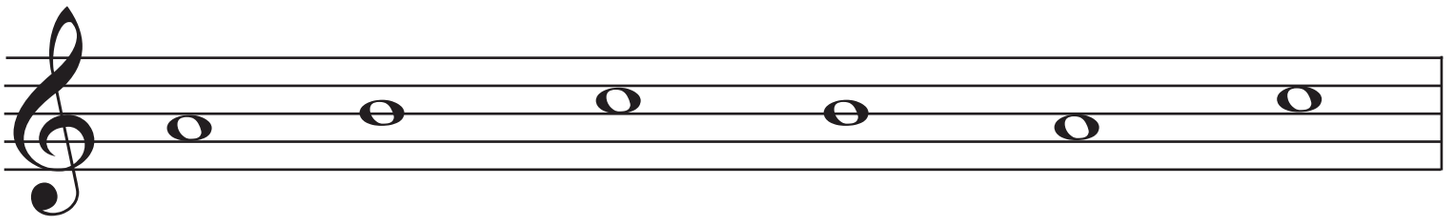

LA _ _ _ _ _

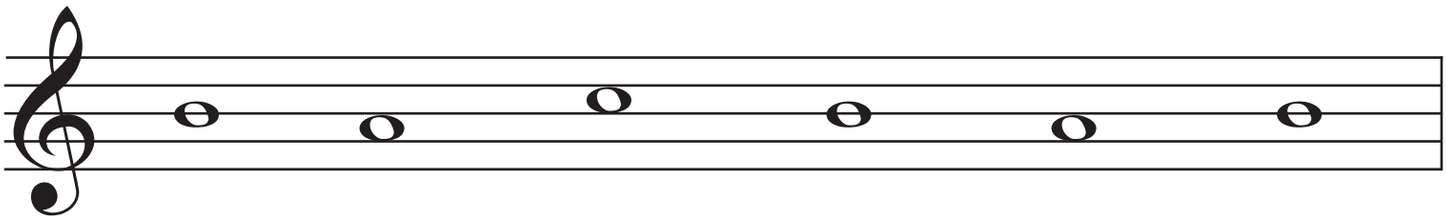

_ _ _ _ _ _

Notaları yazın.

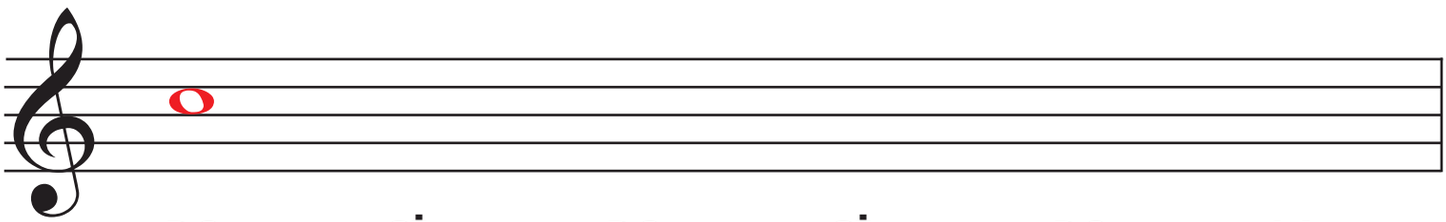

DO **Sİ** **DO** **Sİ** **DO** **LA**

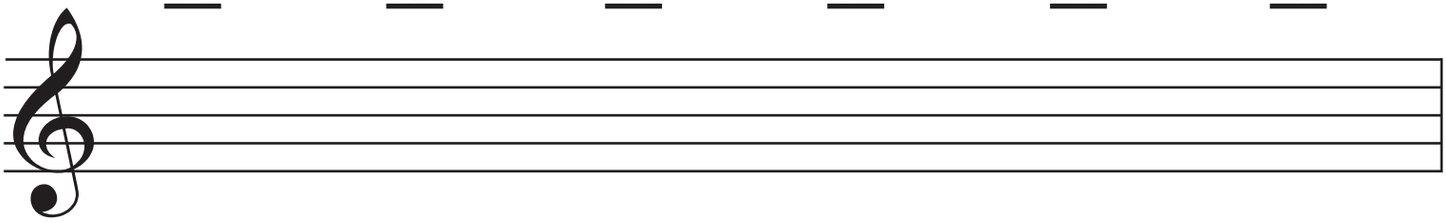

Sİ **DO** **LA** **Sİ** **LA** **DO**

Do Majör Gam

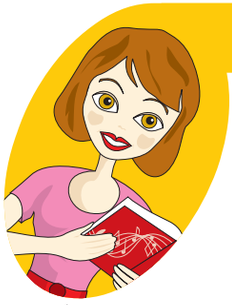

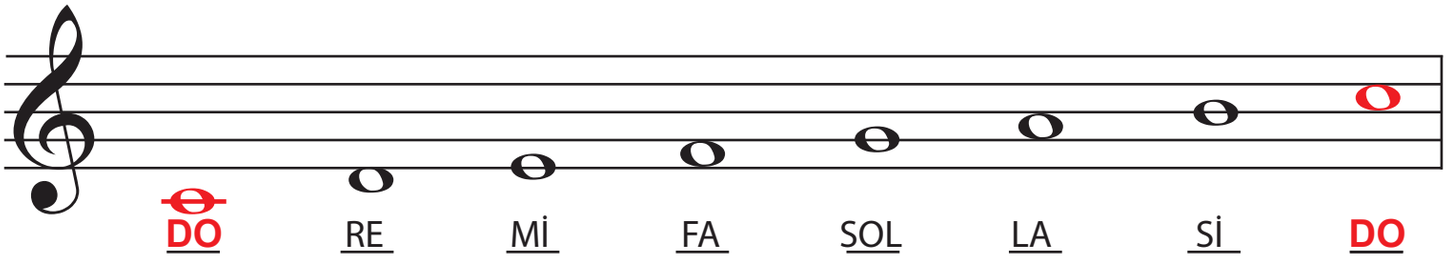

Aynı isimle başlayıp aynı isimle biten nota dizisine gam denir.

Kalın DO notasından ince DO notasına giden nota dizisine çıkıcı gam denir.
İnce DO notasından kalın DO notasına giden nota dizisine inici gam denir.

DO Majör çıkıcı gamını yazın.

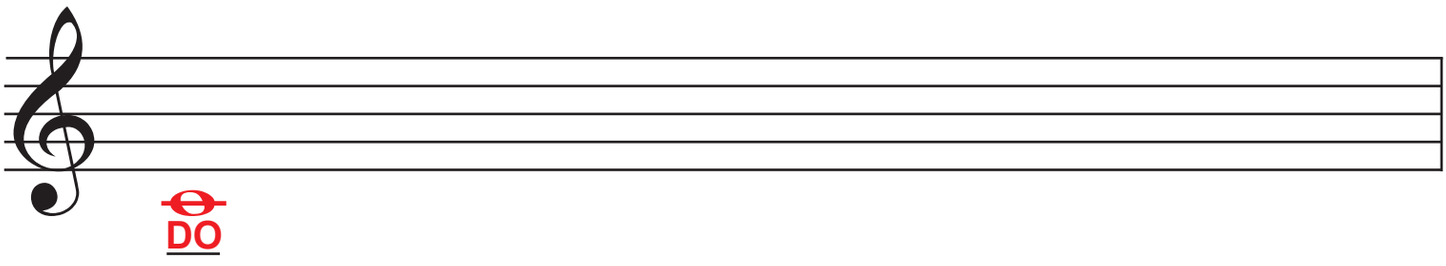

DO Majör inici gamını yazın.

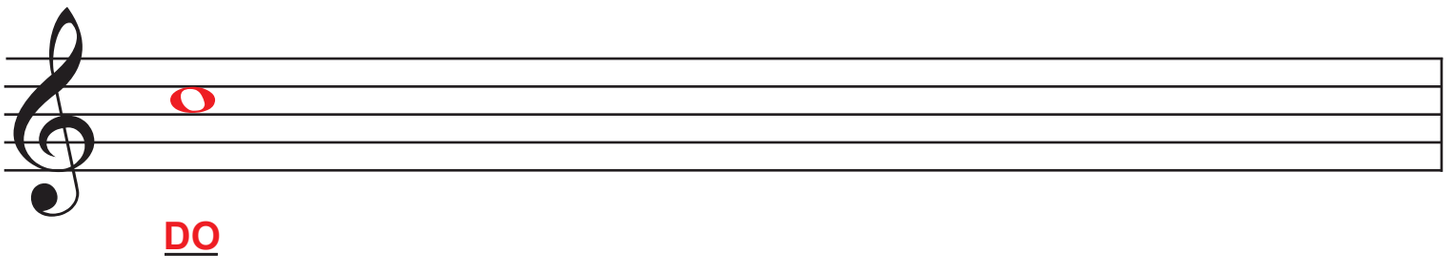

DO Majör gamında eksik olan notaları ve notaların isimlerini yazın.

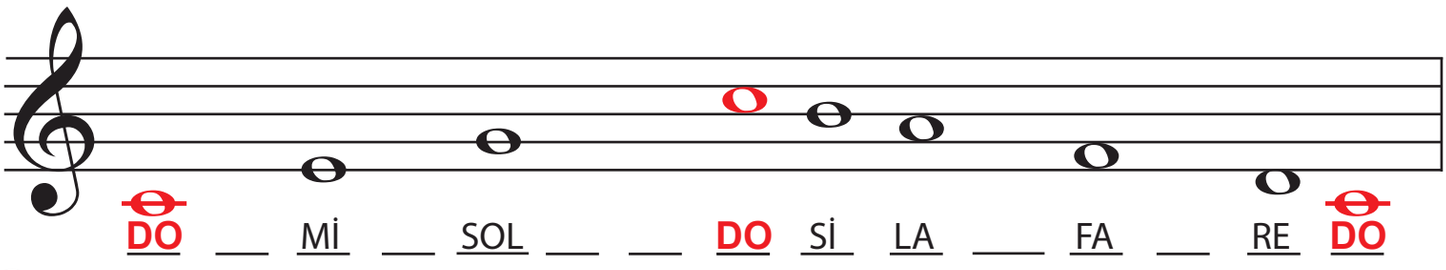

Aşağıdaki nota gruplarını isimleriyle eşleştirin.

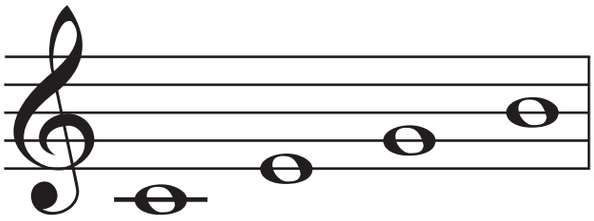

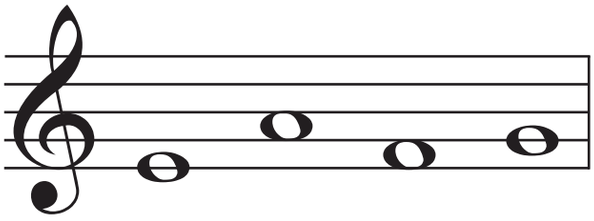

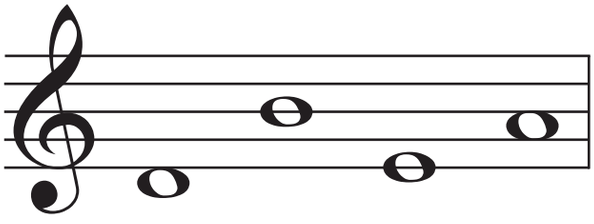

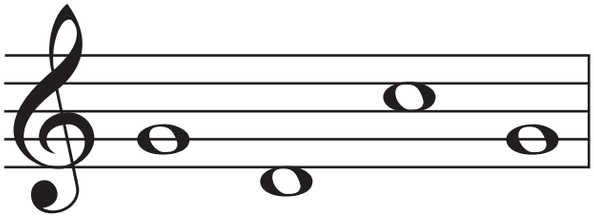

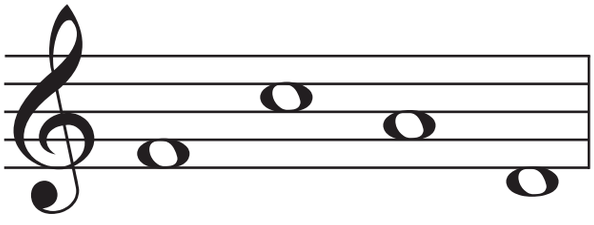

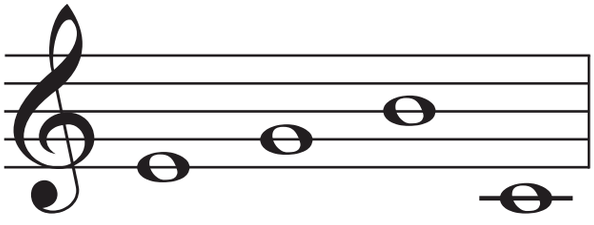

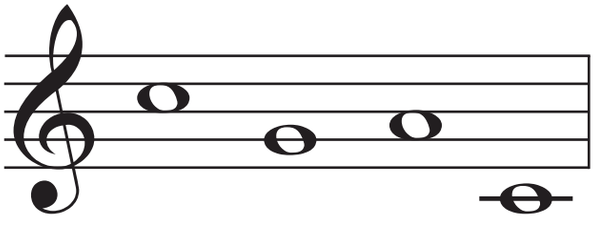

RE Sİ Mİ LA

Mİ SOL Sİ DO

DO Mİ SOL Sİ

Mİ LA FA SOL

SOL RE DO SOL

FA DO LA RE

DO SOL LA DO

Nota Saplarının Yerleri

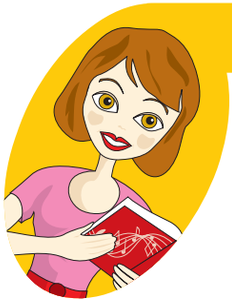

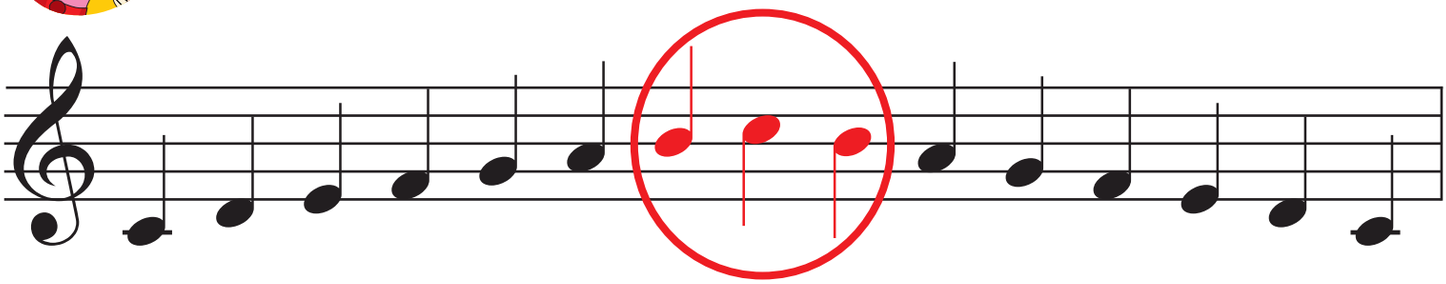

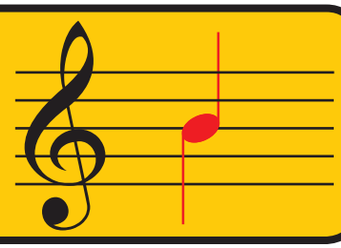

Portede üçüncü çizgi tam ortada olduğu için bu çizginin altındaki notaların sapları yukarı bu çizginin üstündeki notaların sapları ise aşağı doğru çizilir. Sadece Si notasının sapı her iki yöne de çizilebilir.

Aşağıdaki porteye DO Majör çıkıcı gamının notalarını sapların yönüne dikkat ederek yazın.

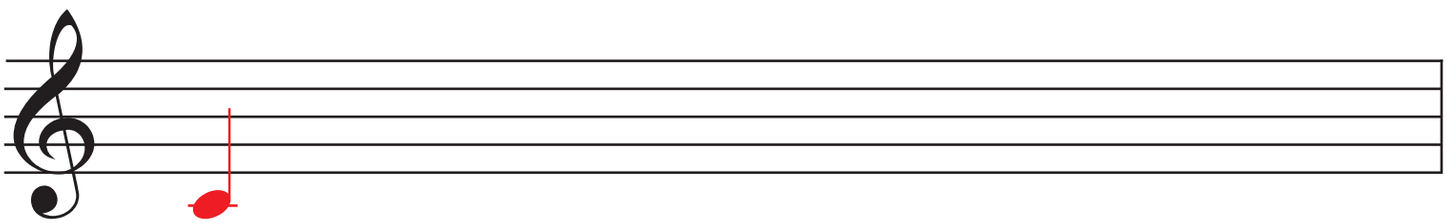

Aşağıdaki portelerde notaların saplarını kırmızı kalemle çizin.

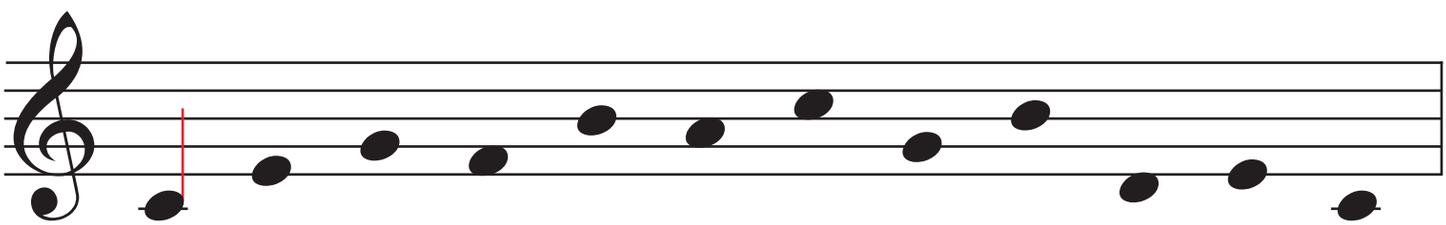

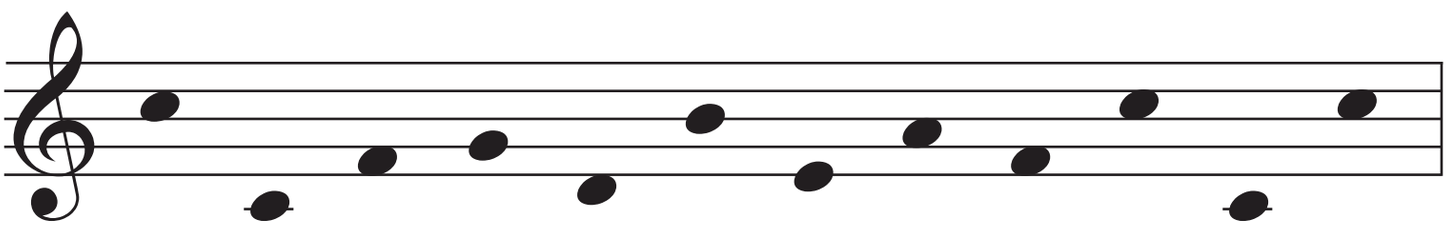

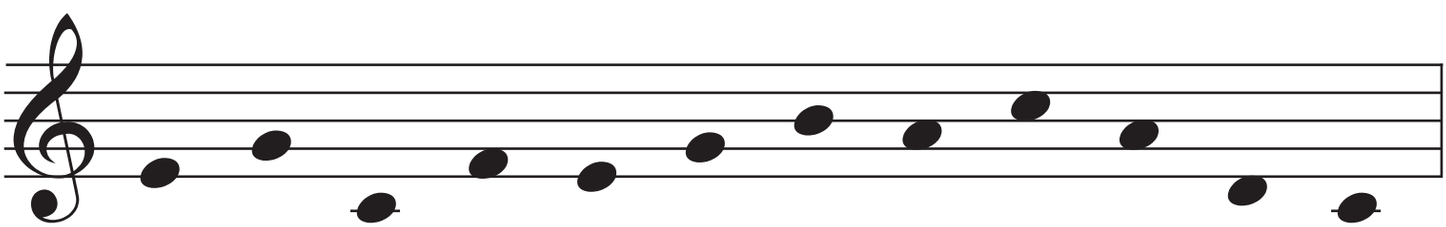

Aşağıdaki yelkenli teknelerin içine doğru olan nota çıkartmasını yapıştırın.

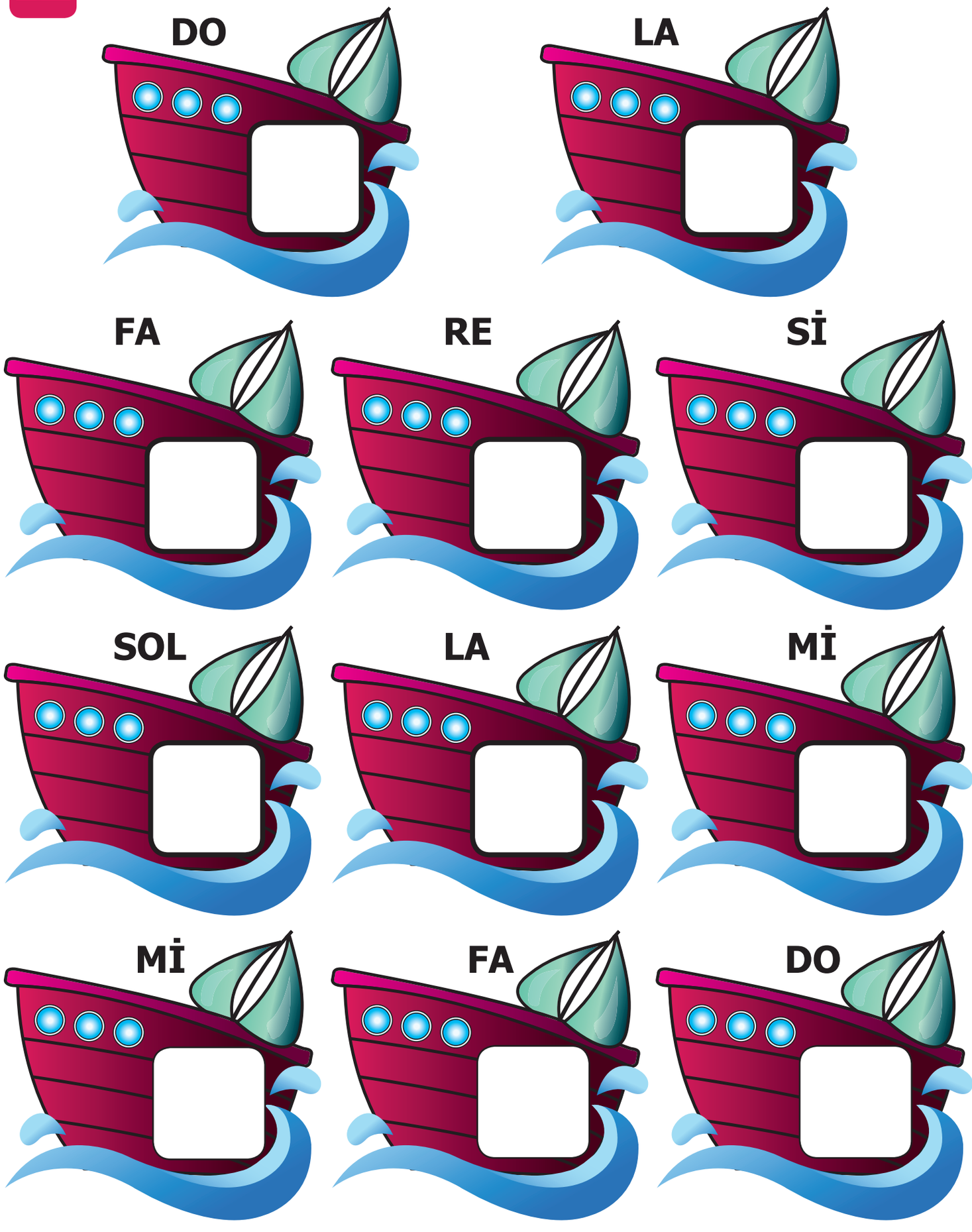

Aşağıdaki notaların altına notanın ismini ve değerini yazın.

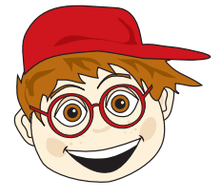

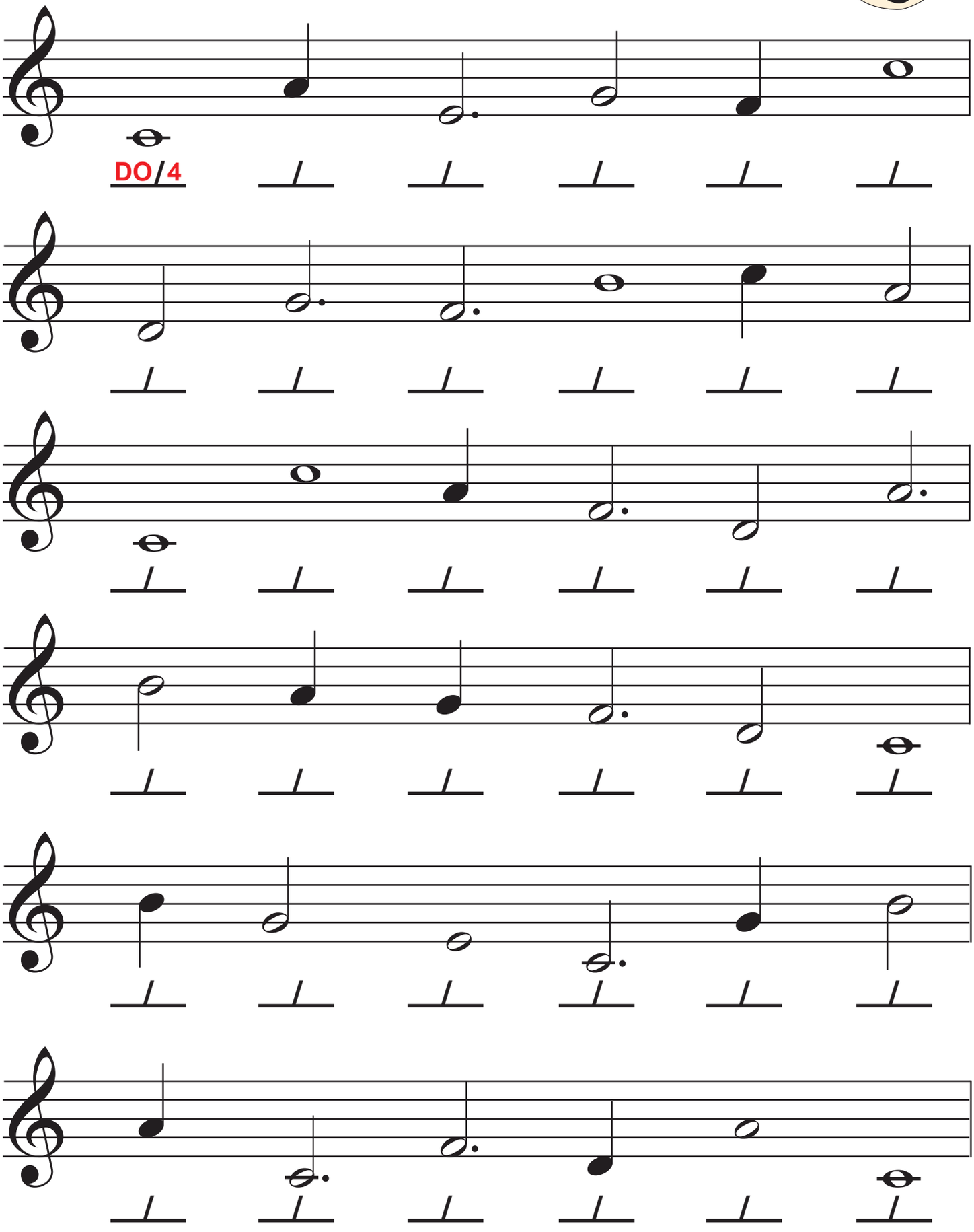

Notaları nota değerlerine göre yazın.

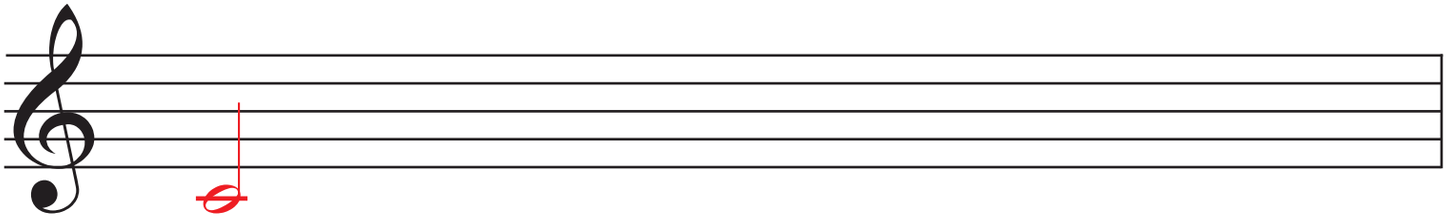

DO/2 RE/1 Mİ/3 FA/4 SOL/2 LA/1

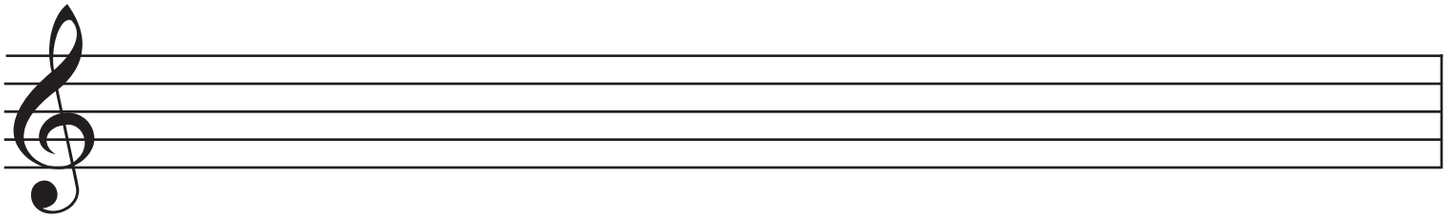

Sİ/2 DO/3 Sİ/1 LA/2 SOL/2 FA/3

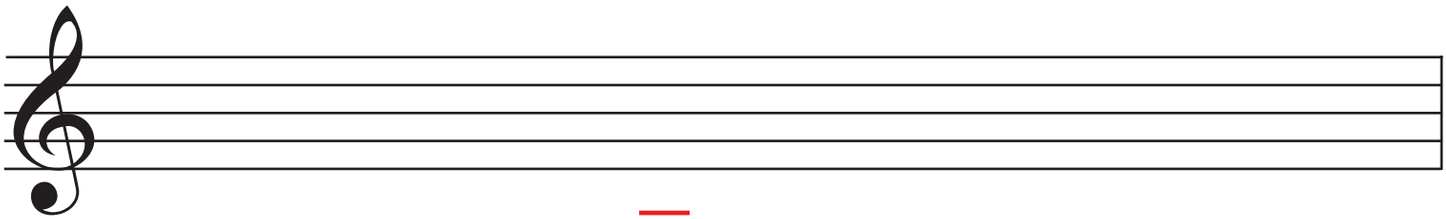

Mİ/4 RE/1 DO/3 FA/2 LA/1 DO/3

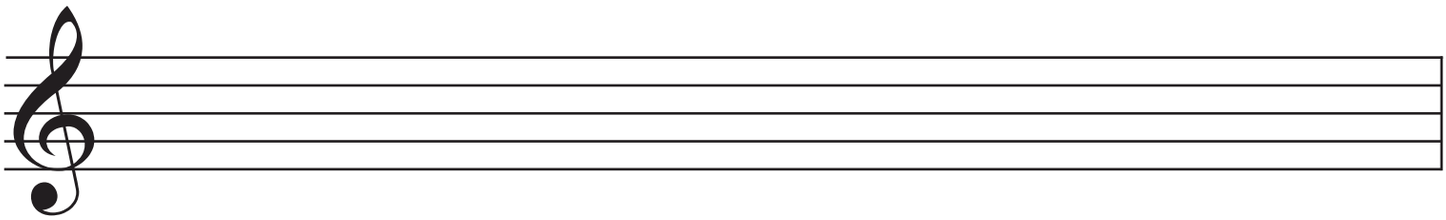

Sİ/2 Mİ/3 FA/4 RE/1 Mİ/2 SOL/3

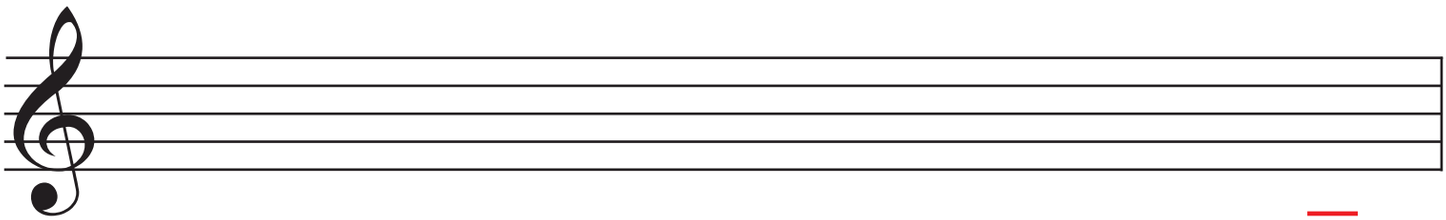

LA/3 Sİ/1 FA/2 RE/3 DO/2 DO/1

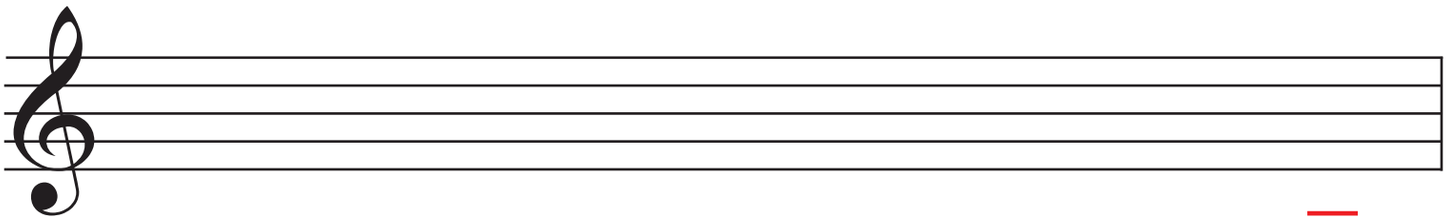

Mİ/1 LA/3 FA/4 Sİ/3 RE/1 DO/4

Ölçü / Ölçü Çizgisi / Ölçü Sayısı

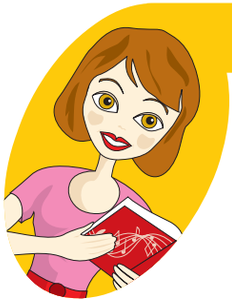

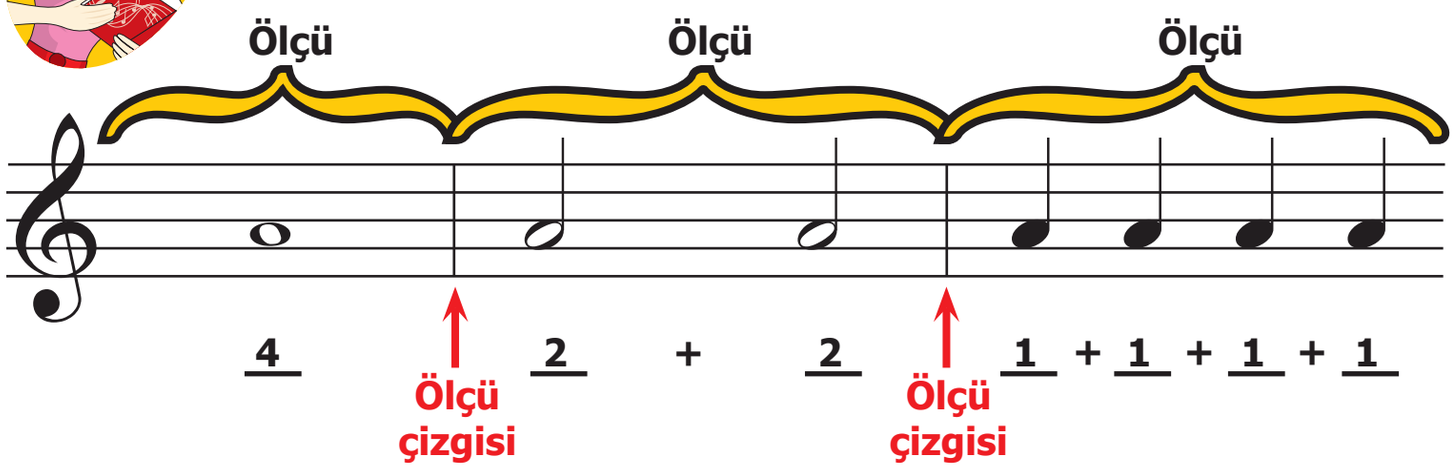

Nota değerlerinin toplamı eşit olan küçük müzik bölümlerine ölçü denir.

Ölçüleri ayıran ve porteyi dik kesen çizgilere ölçü çizgisi denir.

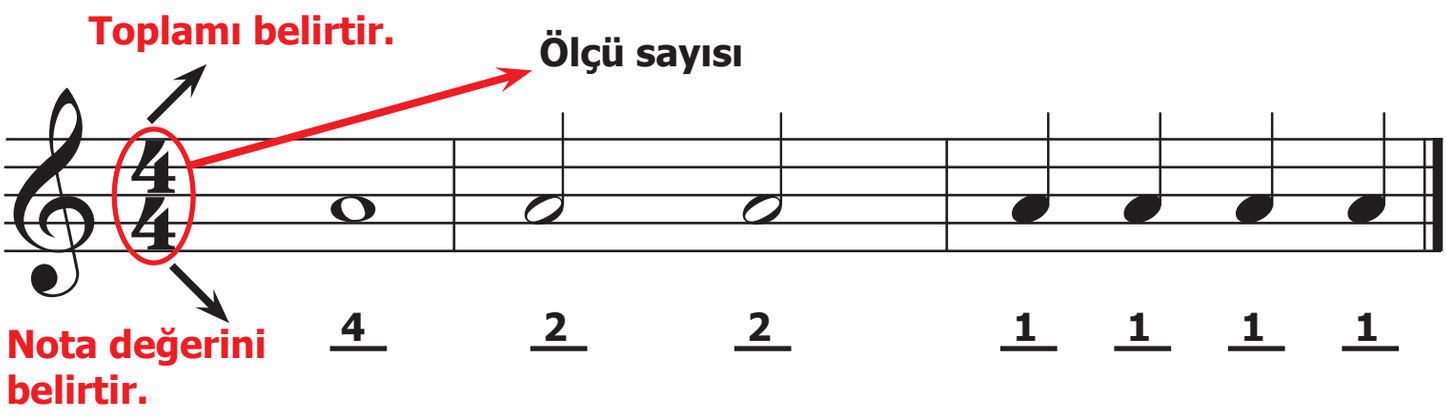

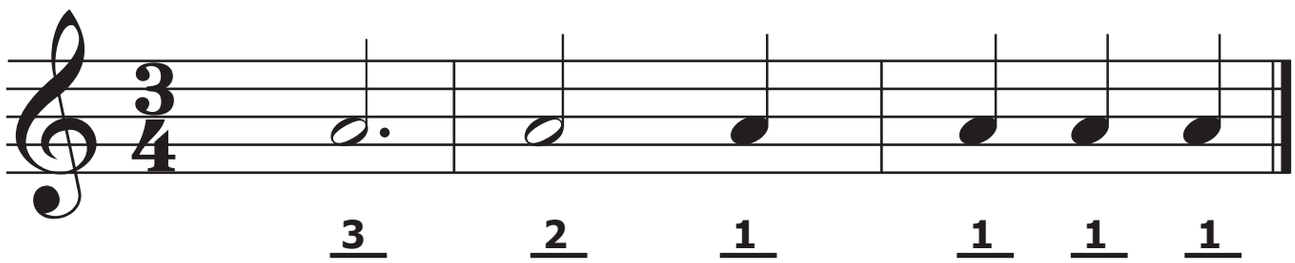

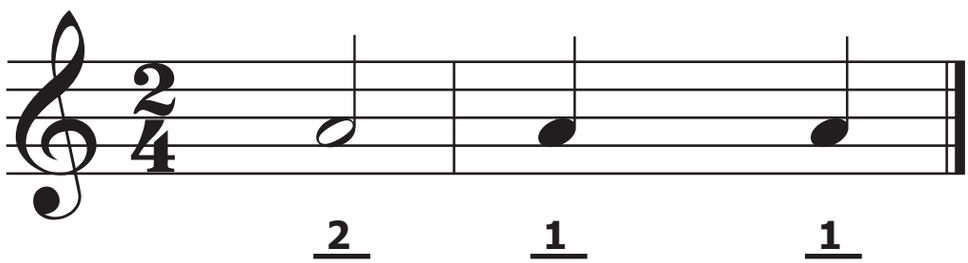

Ölçü sayısını yapıştırın. $\frac{4}{4}$ $\frac{3}{4}$ $\frac{2}{4}$

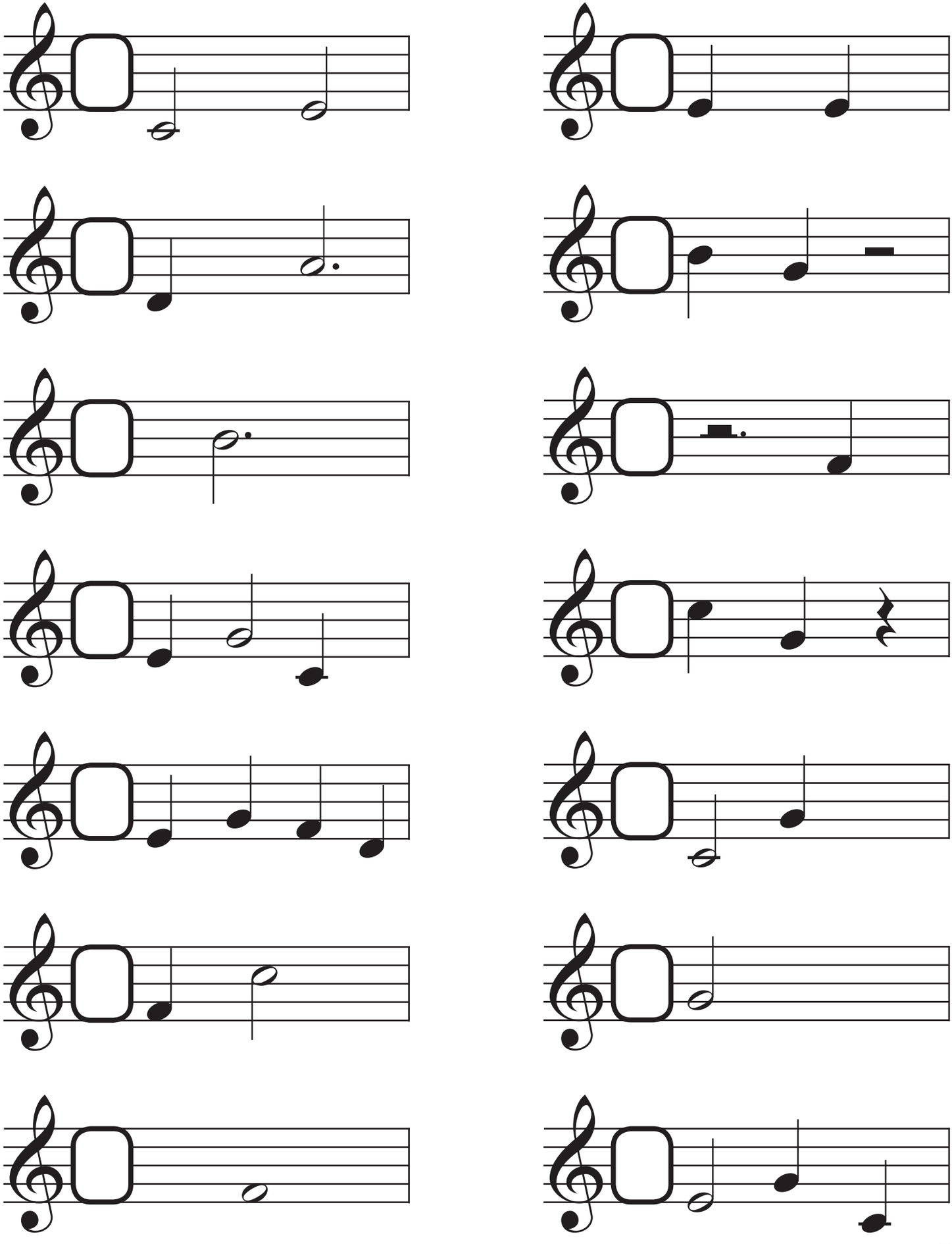

Ölçü sayısına göre ölçü çizgilerini kırmızı kalemle çizin.

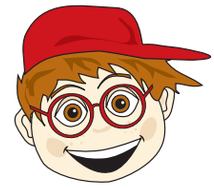

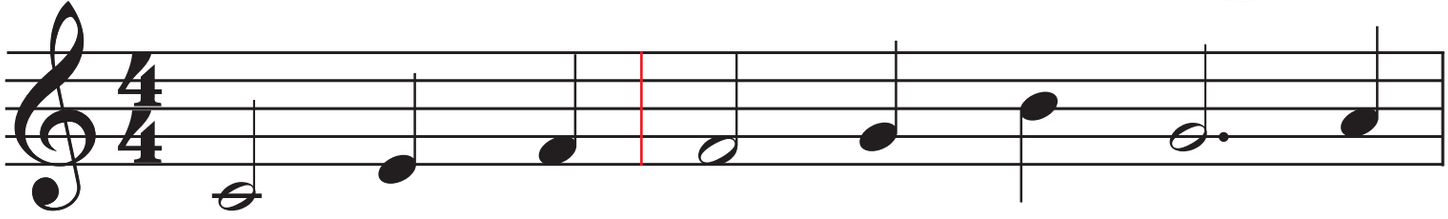

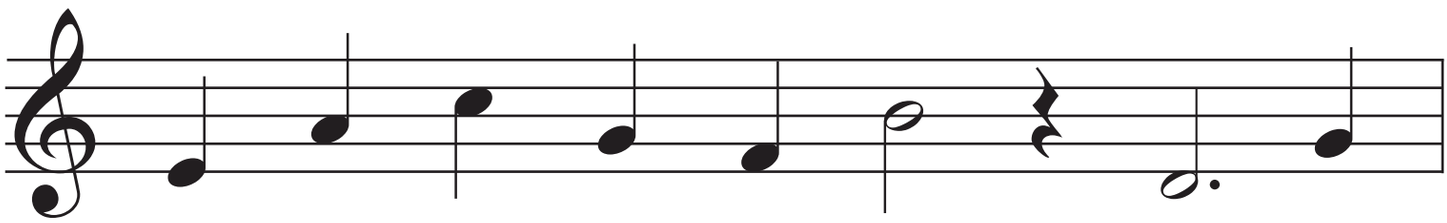

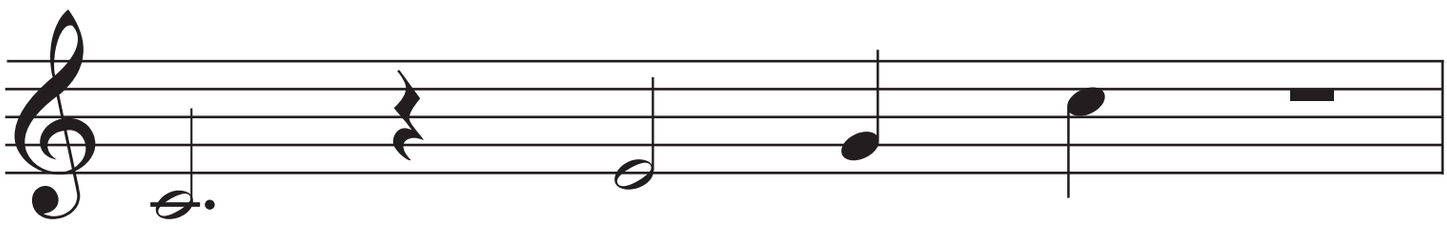

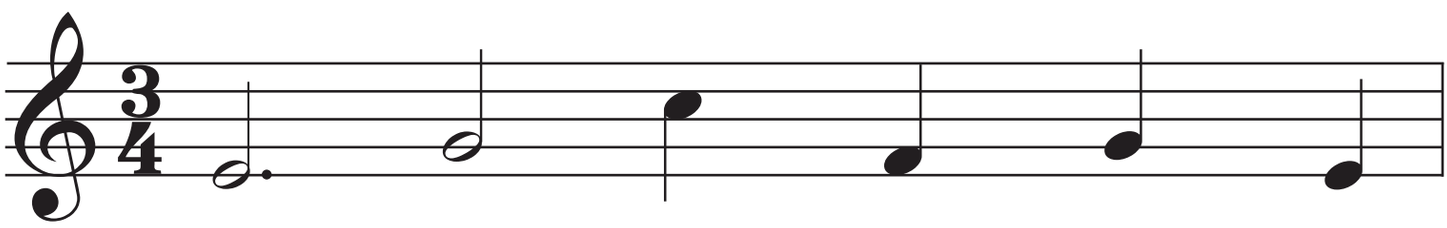

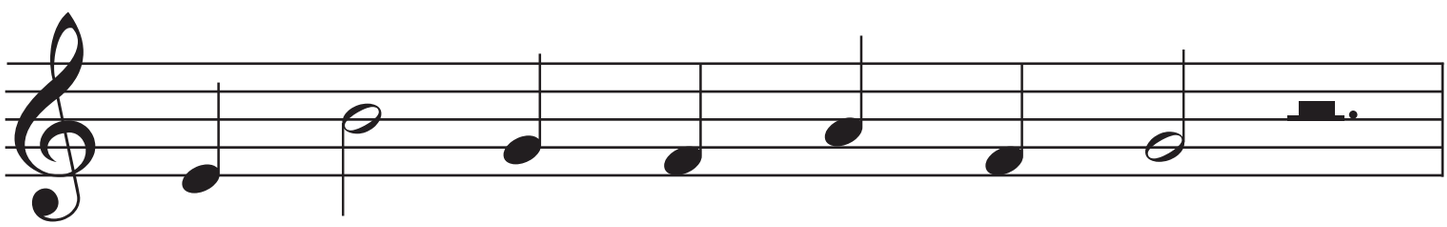

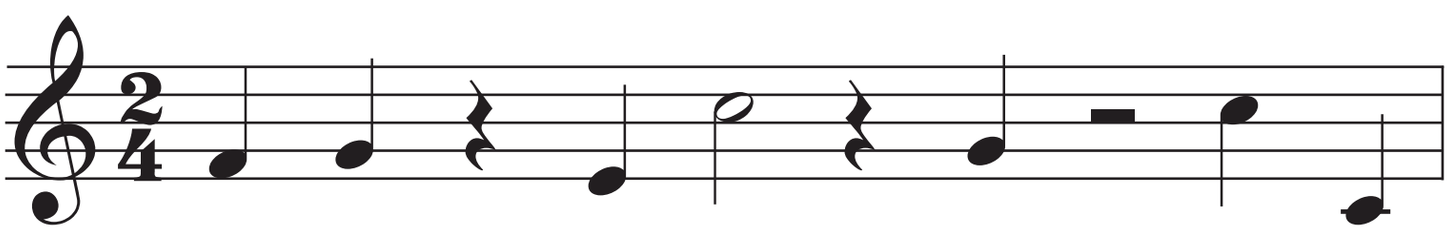

Aşağıdaki ölçüleri istediğiniz nota veya sus işaretleri ile tamamlayın.

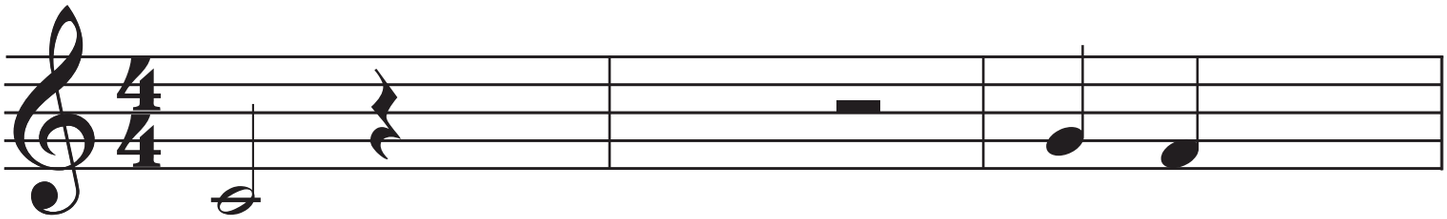

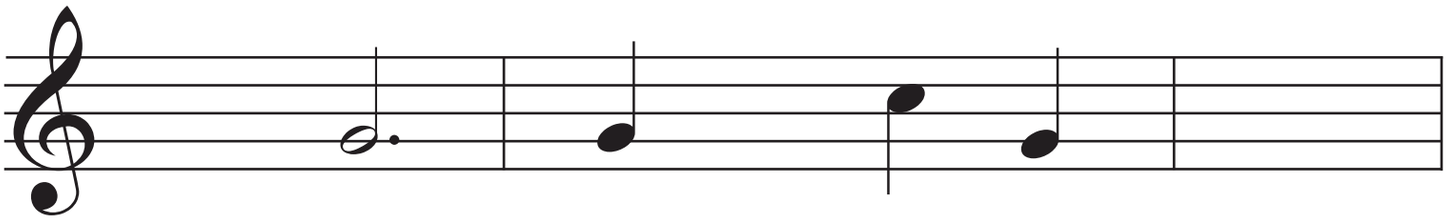

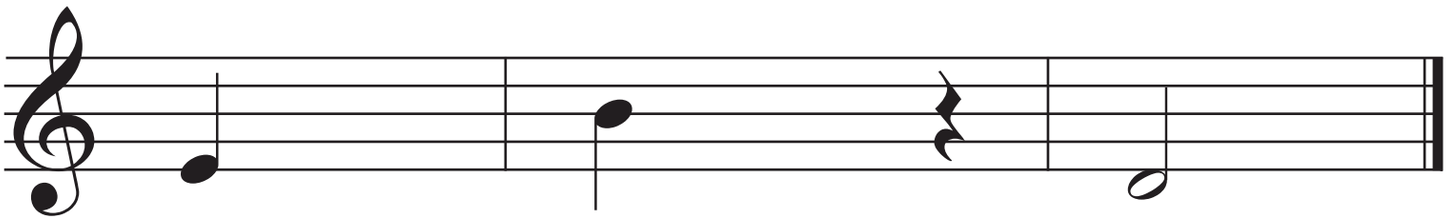

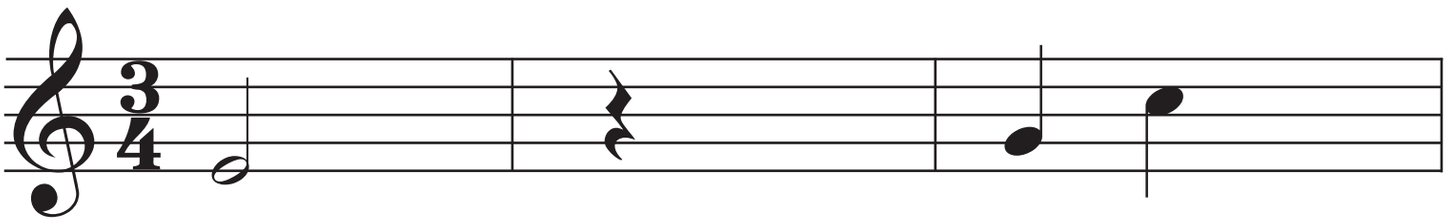

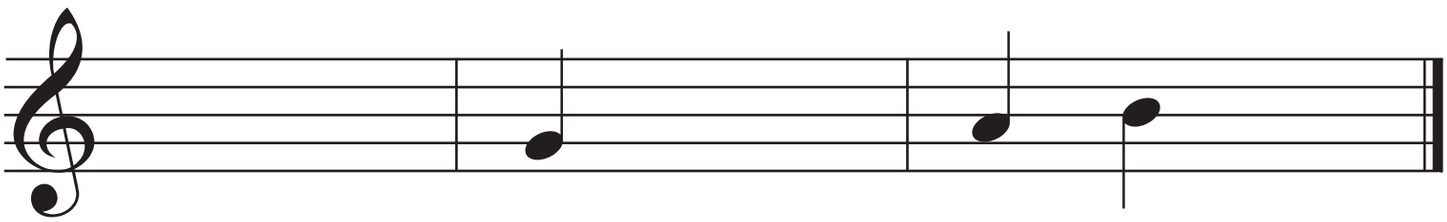

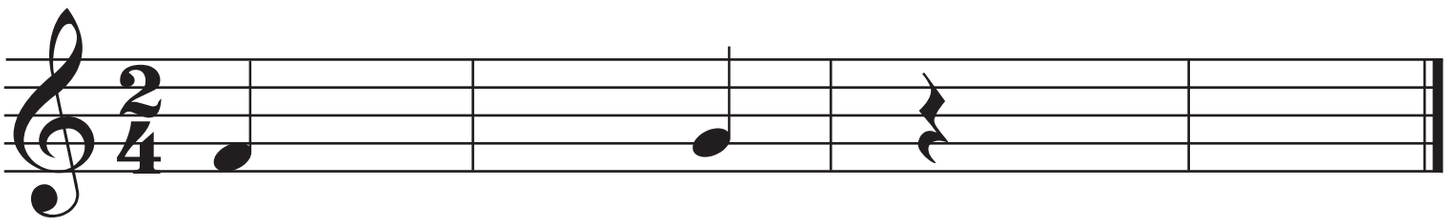

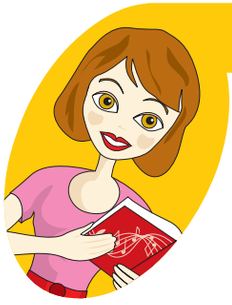

Röpriz (Tekrar İşareti)

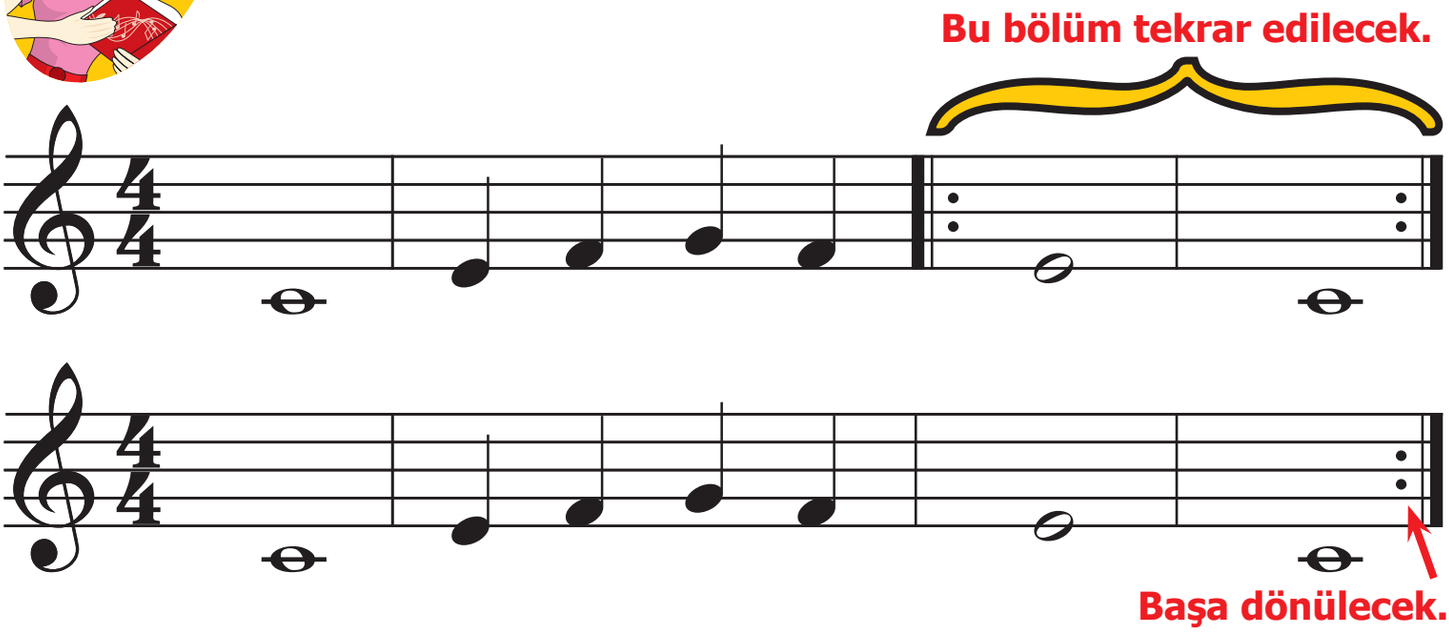

Röpriz (Tekrar İşareti): **İşaretler arasındaki bölüm tekrar edilir. Dönüş, parçanın başına ise başa işaret konulmaz.**

Şimdiye kadar öğrendiklerinizi kullanarak kendi bestenizi yapın.

Parçada röpriz işareti kullanmayı unutmayın!

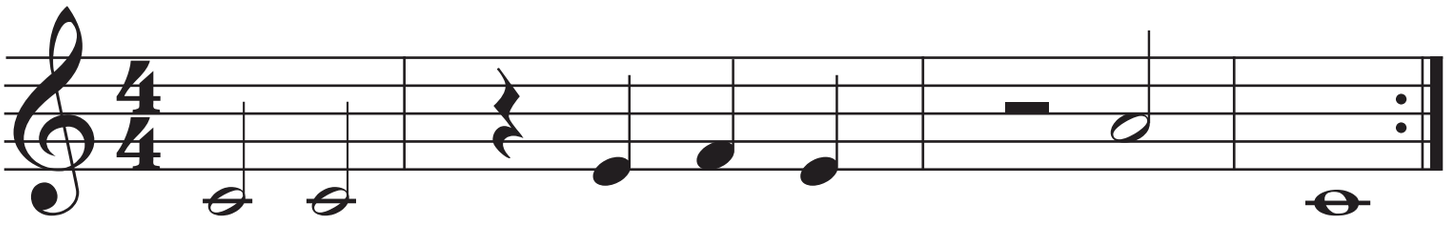

ÖRNEK:

Vuruş Sayıları

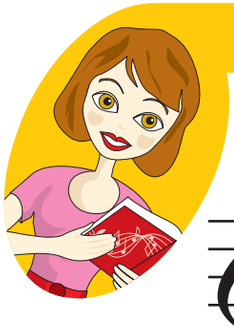

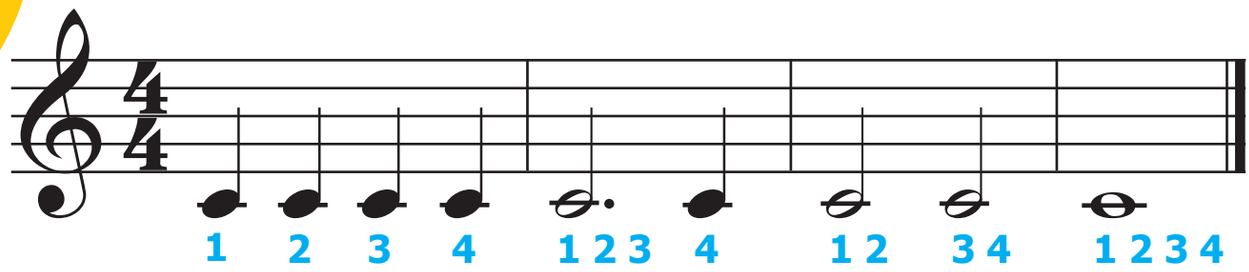

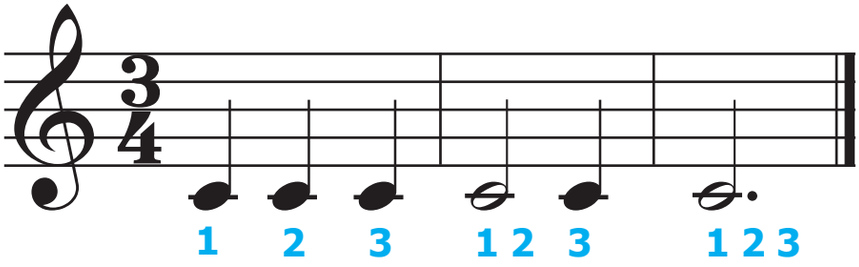

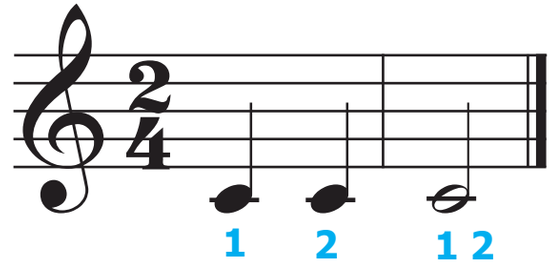

Aşağıdaki portelerdeki notaların altına vuruş sayılarını yazın.

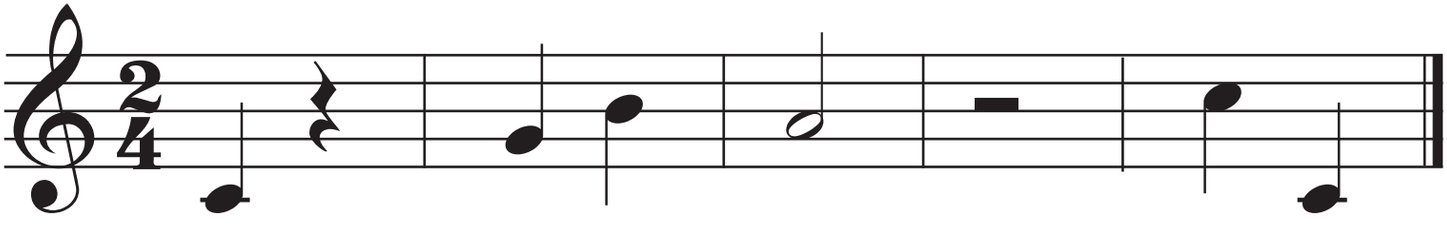

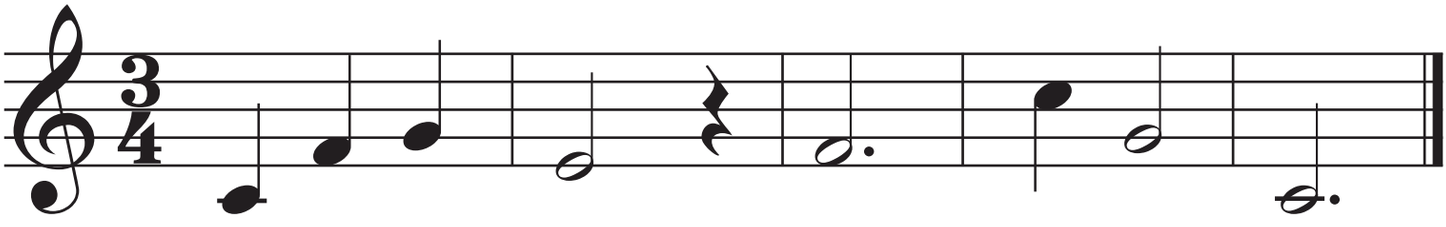

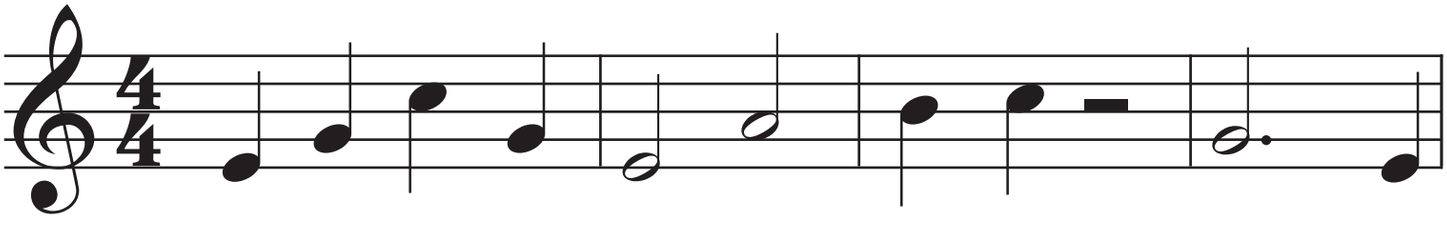

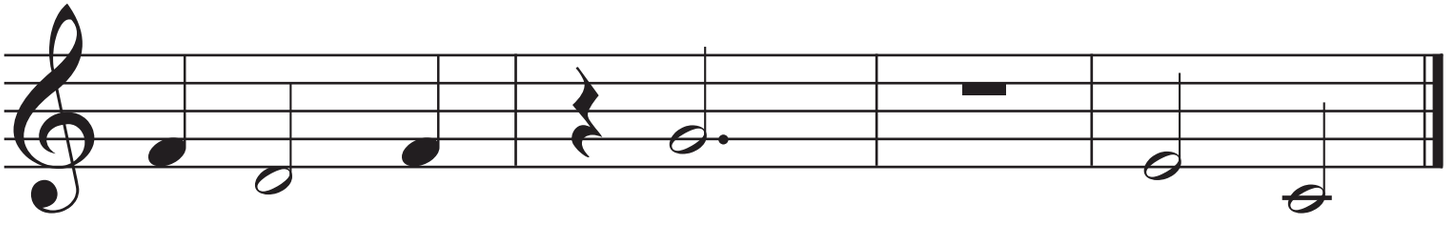

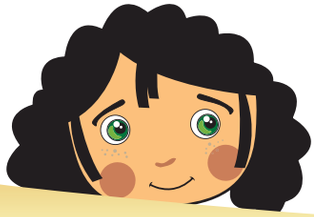

Deren'in yaptığı beste sırasıyla hangi sepetlerdeki ölçülerden oluşmuştur? Sepetlerin altındaki bölüme sırsasıyla sepet numaralarını yazın.

CANIM ARKADAŞIM

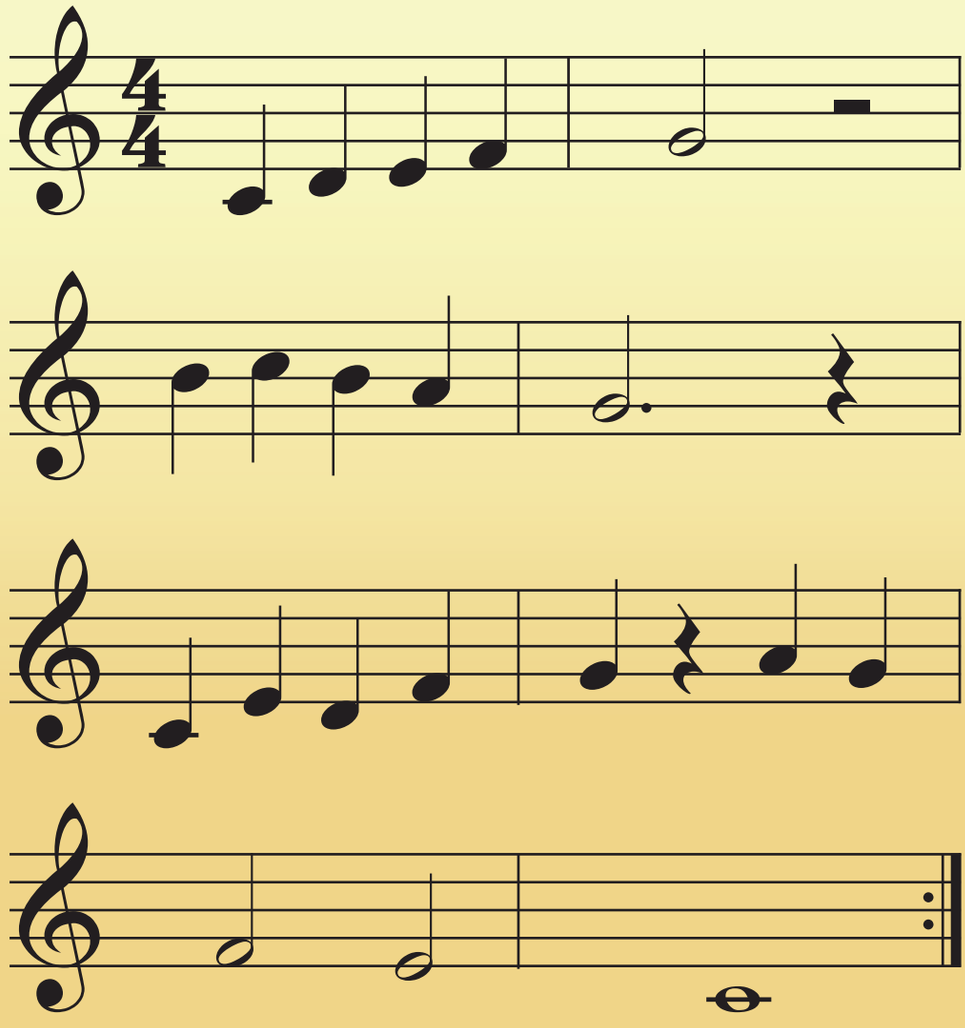

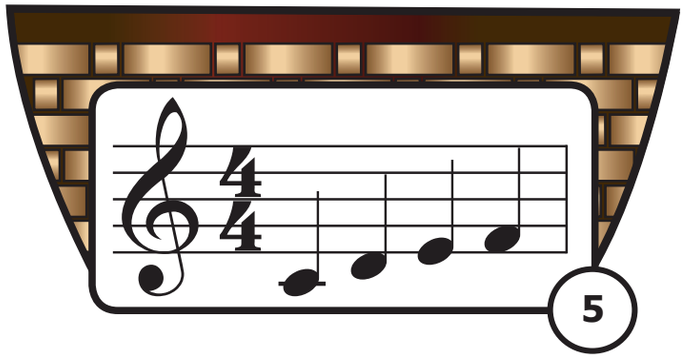

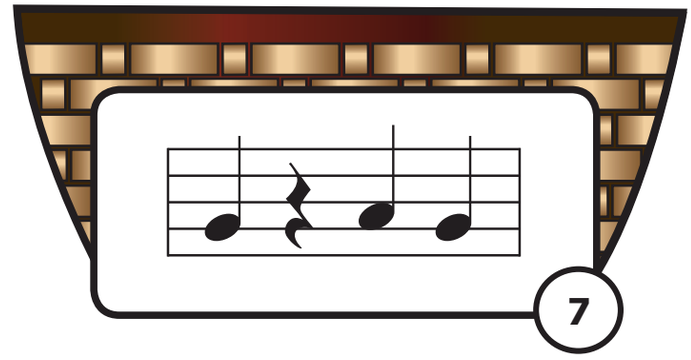

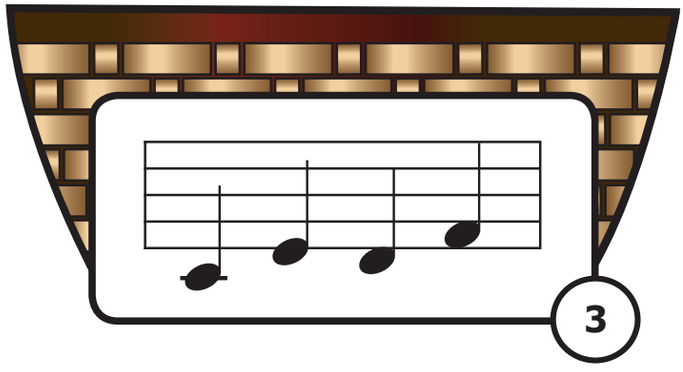

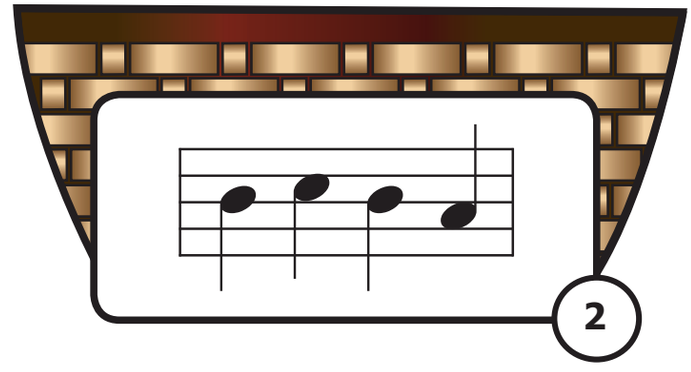

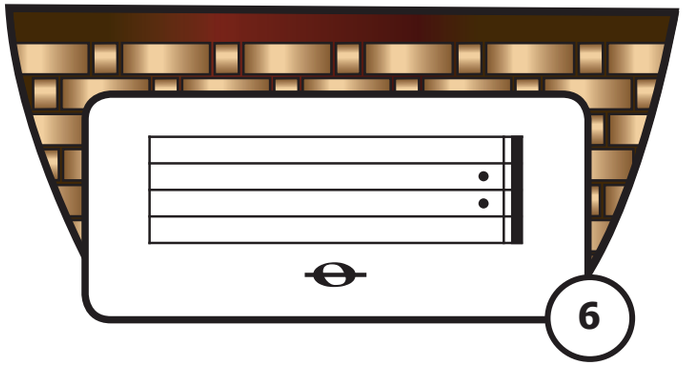

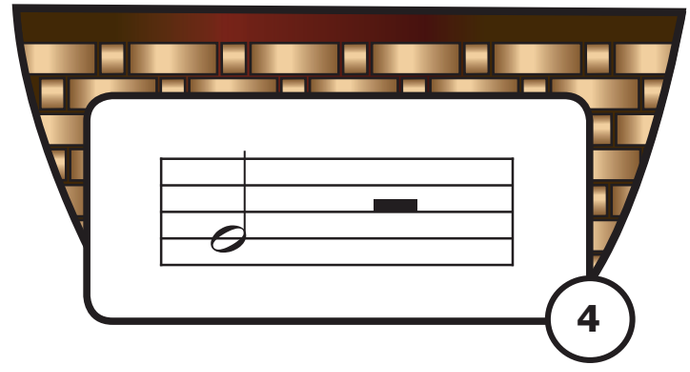

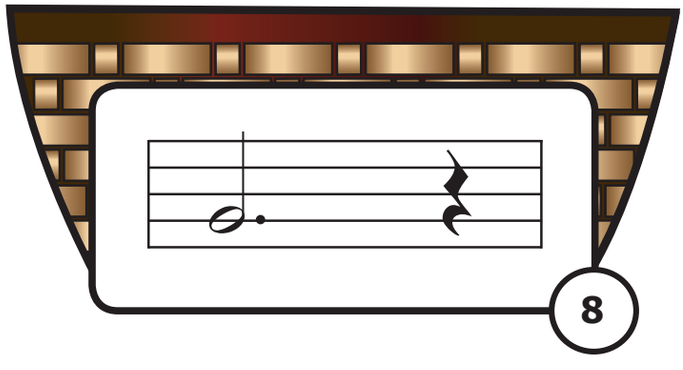

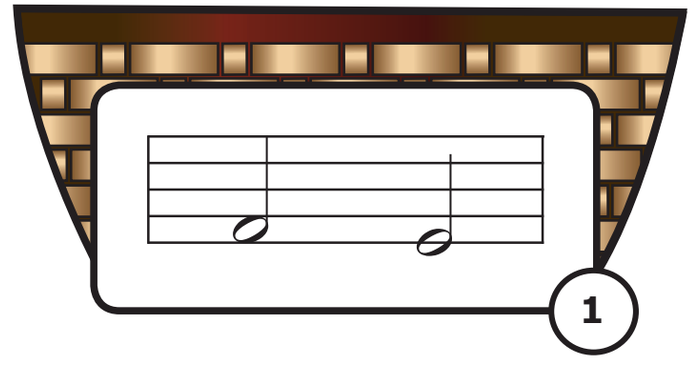

Sepetler sırasıyla:

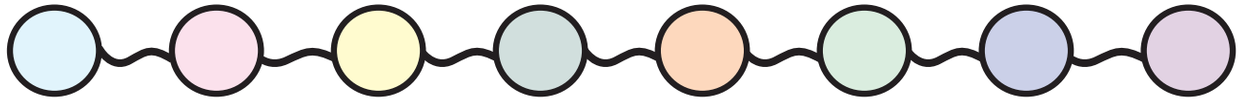

Aşağıdaki ölçülerin yanındaki kutulara doğru cevaplar için (✓), yanlış cevaplar için (✗) işaretini koyun.

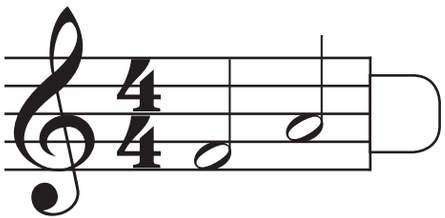

FA LA

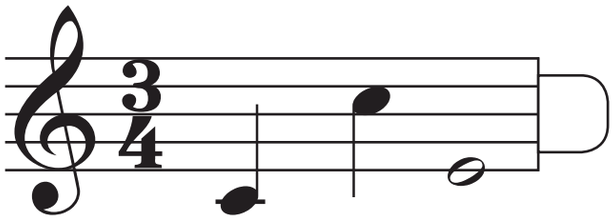

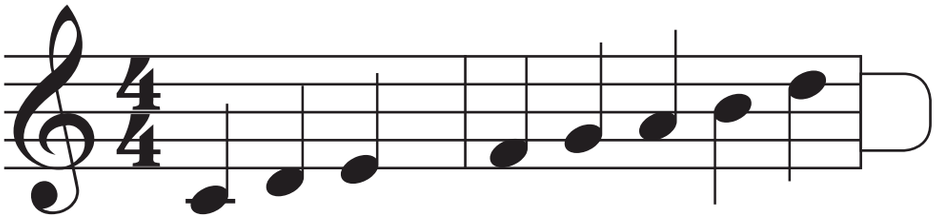

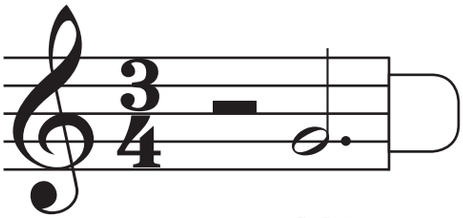

SOL

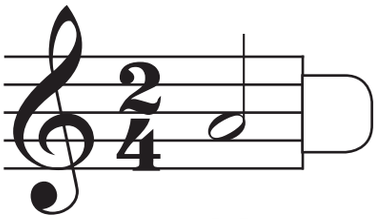

LA

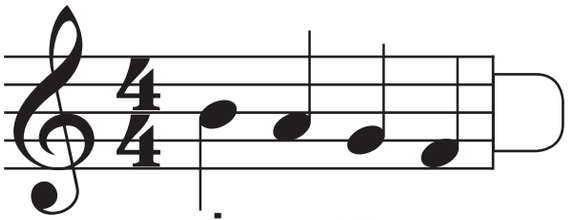

Sİ LA SOL FA

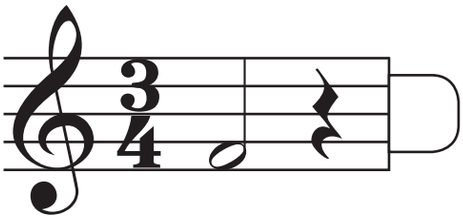

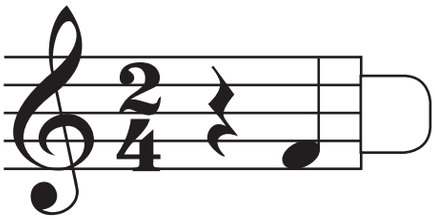

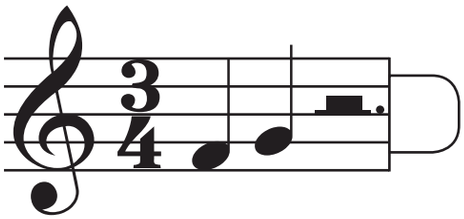

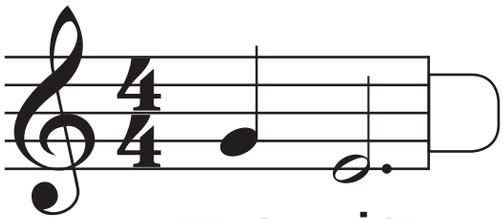

SOL/1 Mİ/3

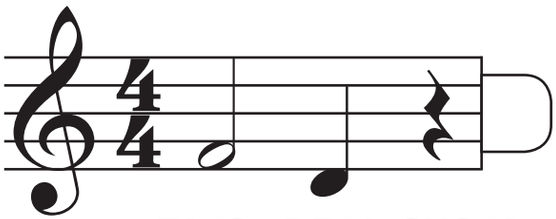

FA/3 RE/1 SUS/1

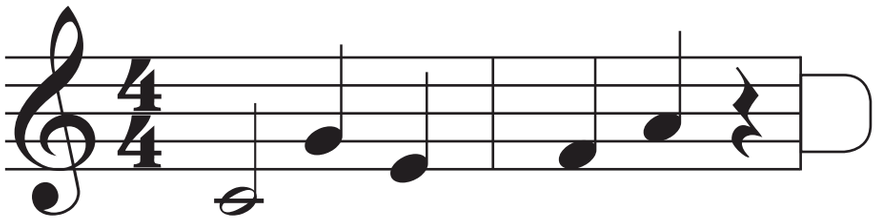

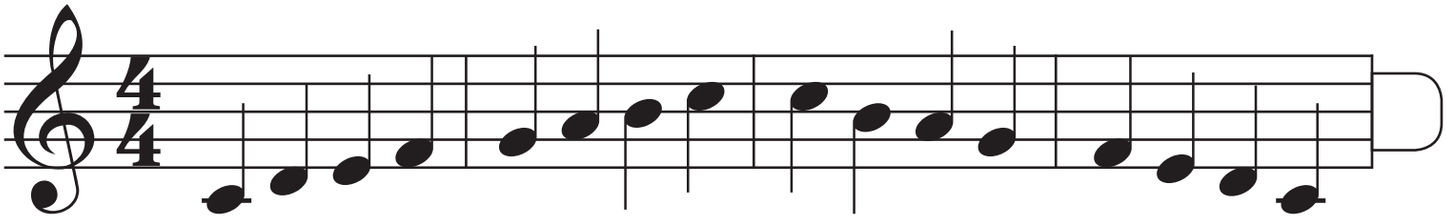

4 vuruşluk ölçüleri takip ederek Deren'in konsere sırasıyla kimlerle gideceğini bulun.

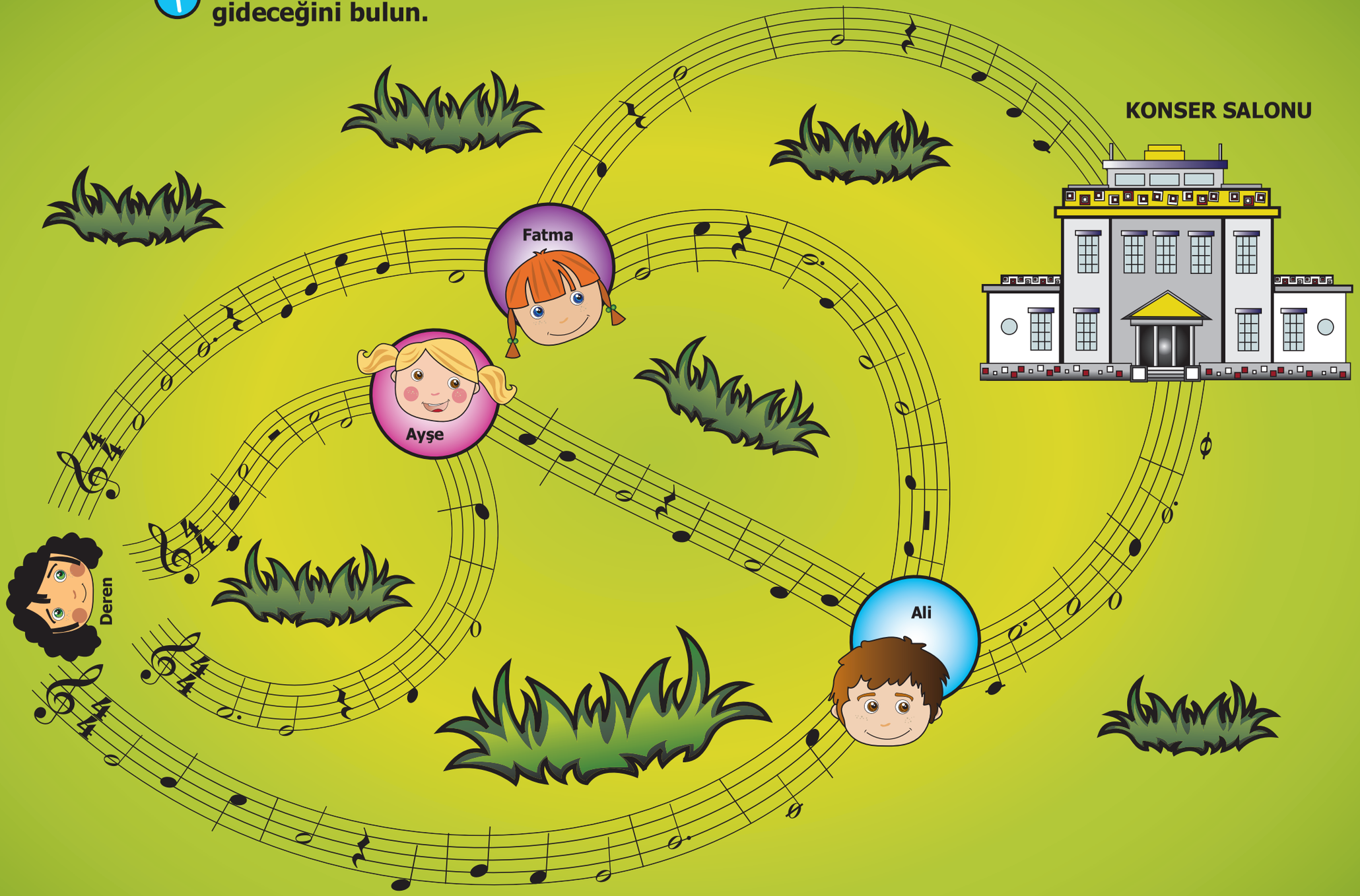

Cevap: Deren konsere _____ ve _____ ile gidiyor.

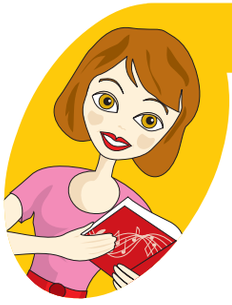

Test

100

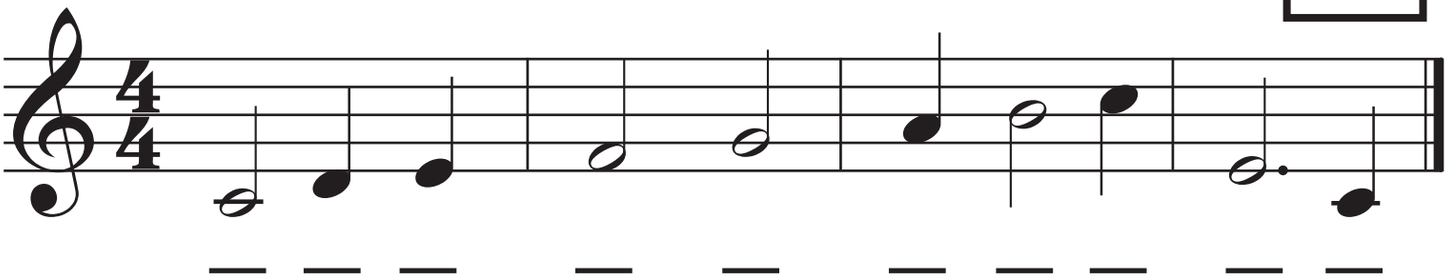

Aşağıdaki notaların isimlerini yazın. (Her doğru cevap 2 puandır.)

Aşağıdaki notaların altına nota değerlerini yazın.
(Her doğru cevap 1 puandır.)

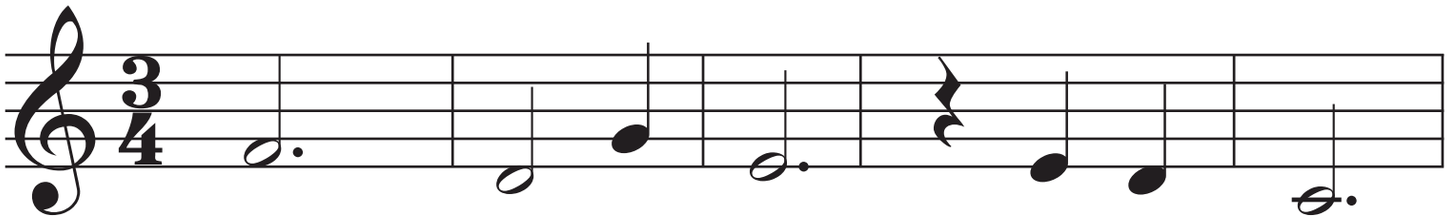

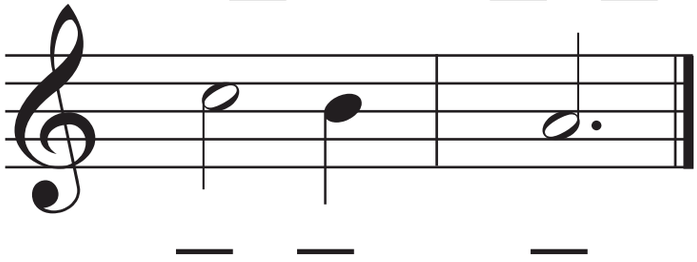

Aşağıdaki notaları yazın. (Her doğru cevap 1 puandır.)

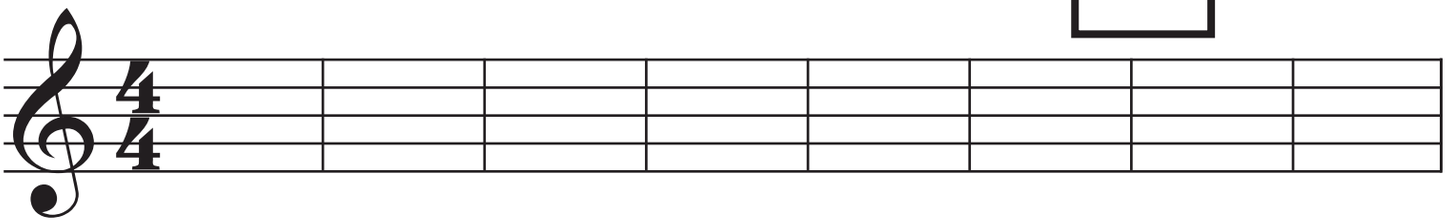

DO LA Sİ RE FA Mİ DO SOL

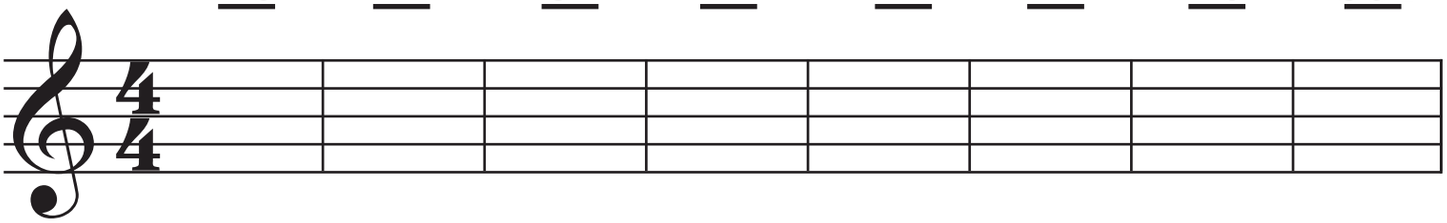

DO DO RE Sİ FA LA Sİ DO

Aşağıdaki nota değerleri ile sus değerleri eşitse kutuya (✓), eşit değilse (✗) işareti koyun. (Her doğru cevap 2 puandır.)

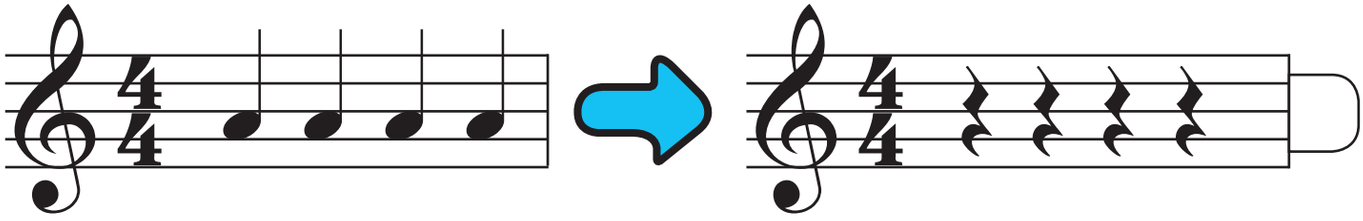

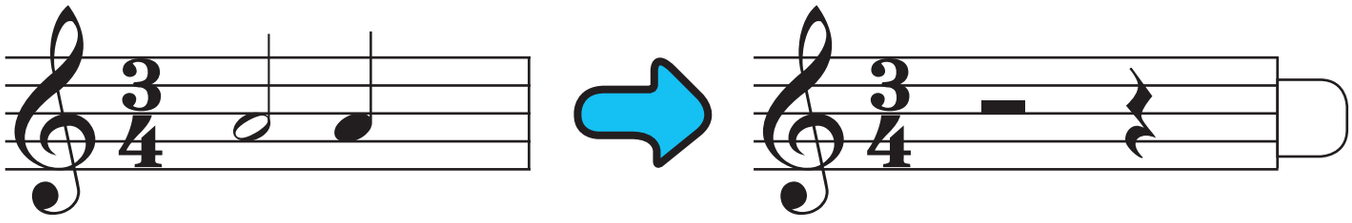

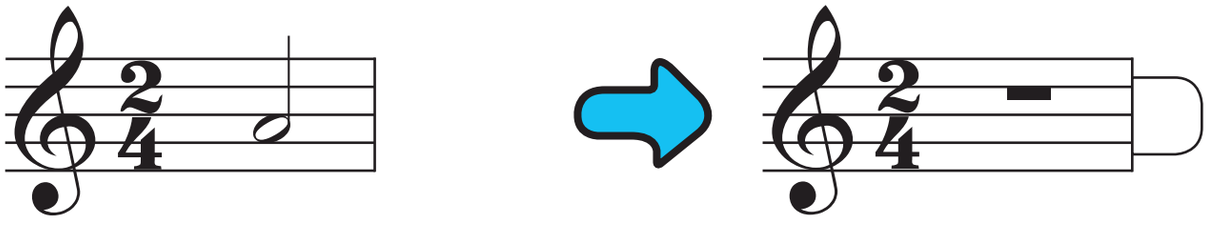

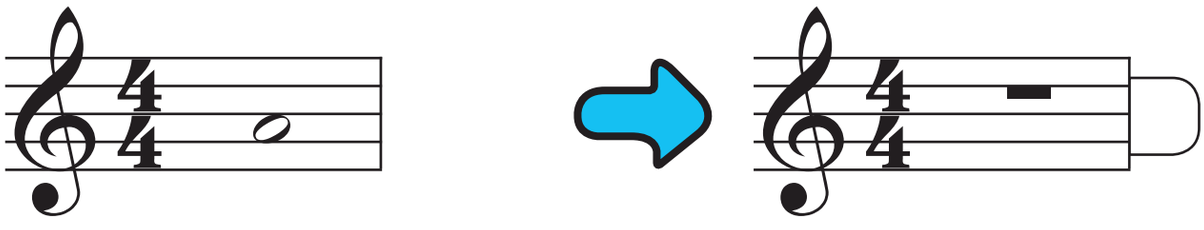

Ölçü çizgilerini çizin. (Her doğru cevap 1 puandır.)

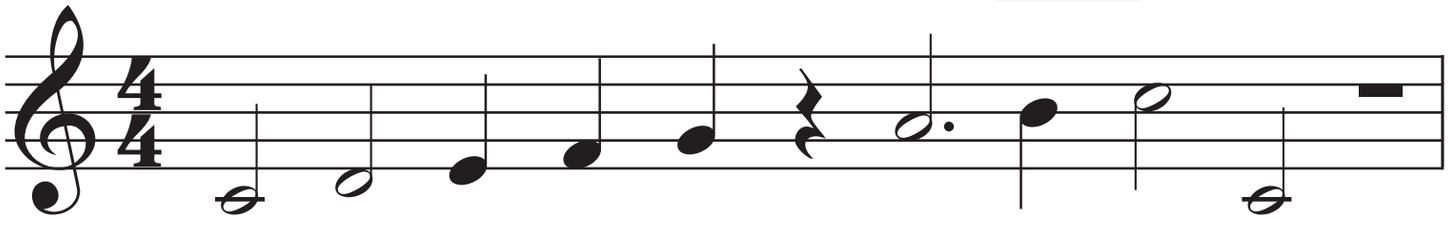

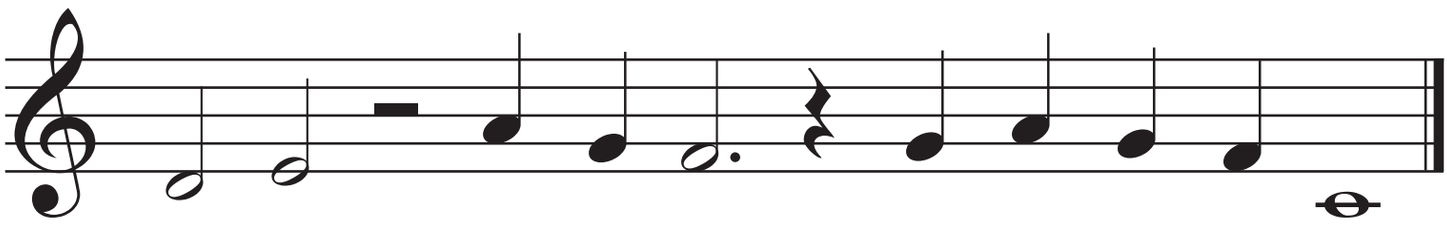

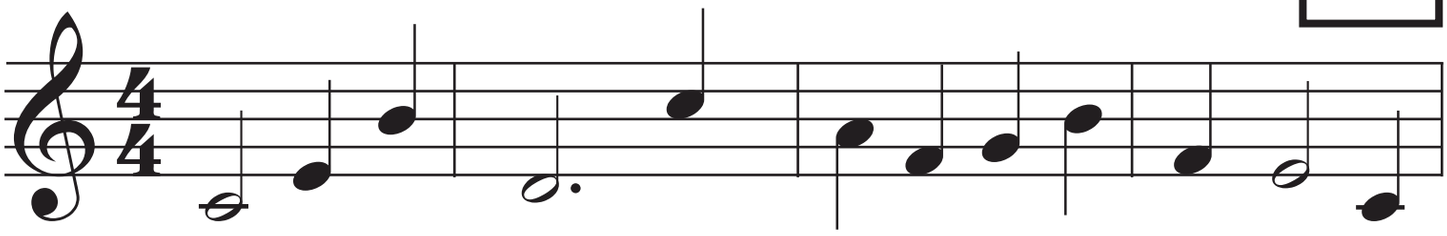

Aşağıdaki portede sapları yanlış yönde olan notaların üzerini çizin. (Her doğru cevap 3 puandır.)

Aşağıdaki ölçülerde boş yerleri nota veya sus işaretleriyle tamamlayın. (Her doğru cevap 2 puandır.)

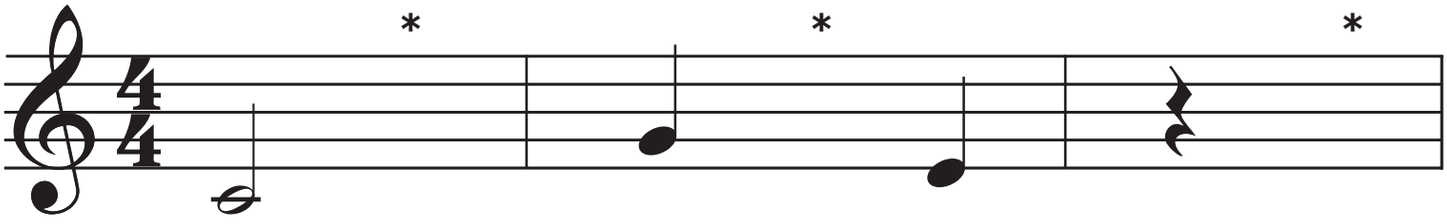

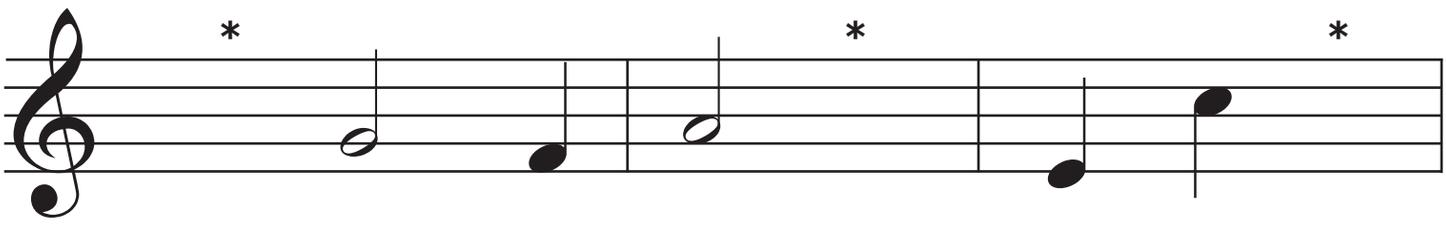

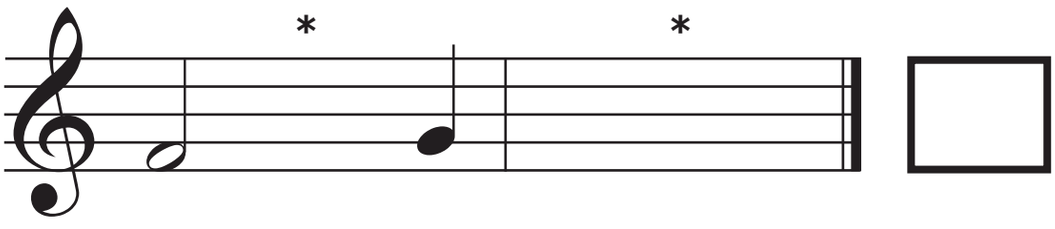

Ölçü sayılarını yazın. (Her doğru cevap 2 puandır.)

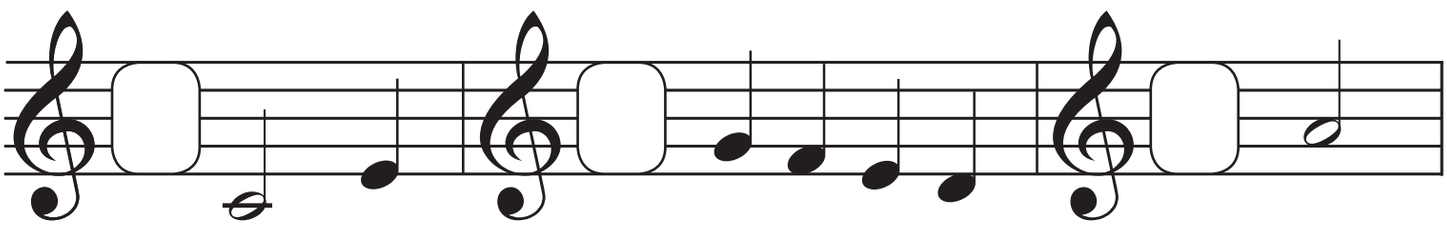

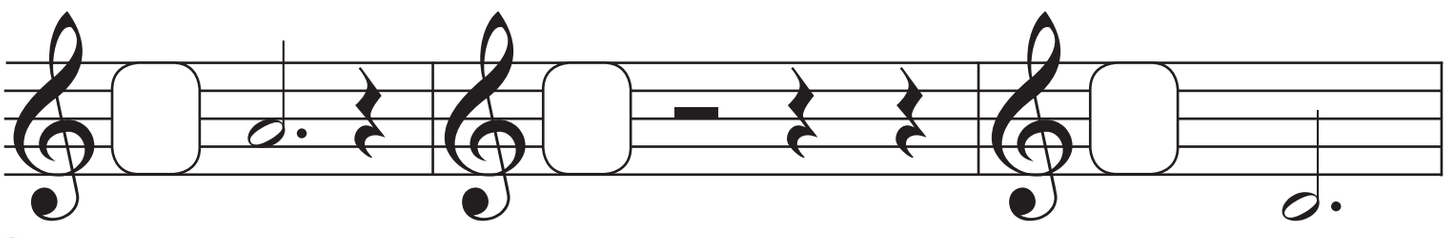

SERTİFİKA

.....

Müzik Serüveni Müziğin ABC'si kitabının
1. Bölümü'nü başarıyla tamamlamış ve
Müzik Serüveni Müziğin ABC'si kitabının
2. Bölümü'ne geçmeye hak kazanmıştır.

ÖĞRETMEN **TARİH**

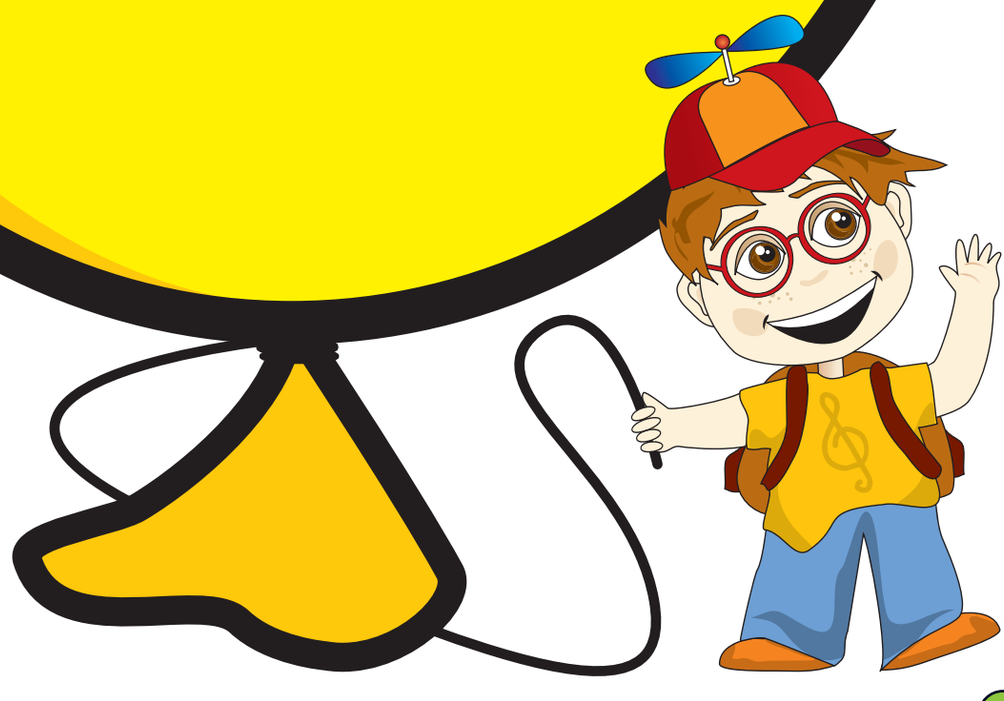